OCR
Oxford Cambridge and RSA

H

Thursday 6 June 2019 – Morning

GCSE (9–1) Mathematics

J560/05 Paper 5 (Higher Tier)

Time allowed: 1 hour 30 minutes

You may use:
- geometrical instruments
- tracing paper

Do not use:
- a calculator

Please write clearly in black ink. **Do not write in the barcodes.**

Centre number | | | | | | Candidate number | | | | |

First name(s) _____

Last name _____

INSTRUCTIONS
- Use black ink. You may use an HB pencil for graphs and diagrams.
- Answer **all** the questions.
- Read each question carefully before you start to write your answer.
- Where appropriate, your answers should be supported with working. Marks may be given for a correct method even if the answer is incorrect.
- Write your answer to each question in the space provided.
- If additional space is required, you should use the lined page(s) at the end of this booklet. The question number(s) must be clearly shown.

INFORMATION
- The total mark for this paper is **100**.
- The marks for each question are shown in brackets **[ ]**.
- This document consists of **20** pages.

No calculator can be used for this paper

© OCR 2019 [601/4606/0]
DC (NF/TP) 173952/3

OCR is an exempt Charity

Answer **all** the questions.

1 Work out $(2 \times 10^3) \times (4 \times 10^4)$, giving your answer in standard form.

..... **[2]**

2 **(a)** Simplify fully.

$$\frac{3a^8 \times 2a^5}{a^2}$$

(a) ..... **[3]**

(b) Solve.

$$\frac{6x - 10}{5} = 1$$

(b) $x =$ ..... **[3]**

© OCR 2019

3 Ed has a card shop.

(a) He buys a particular card for £1.20 and sells it for £1.68.

Calculate his percentage profit on this card.

(a) ..... % **[3]**

(b) Ed's profit on "Good Luck" cards in 2018 was £360.
This was a decrease of 20% on his profit in 2017.

Work out Ed's profit on "Good Luck" cards in 2017.

(b) £ ..... **[3]**

4 **(a)** A sunflower grows at a rate of 4 cm each day.

How many days does it take to grow from a height of 80 cm to more than 1.06 m?

(a) ..... **[3]**

(b) If the sunflower grows at a faster rate, how would this affect your answer to part **(a)**?

..... **[1]**

© OCR 2019

5

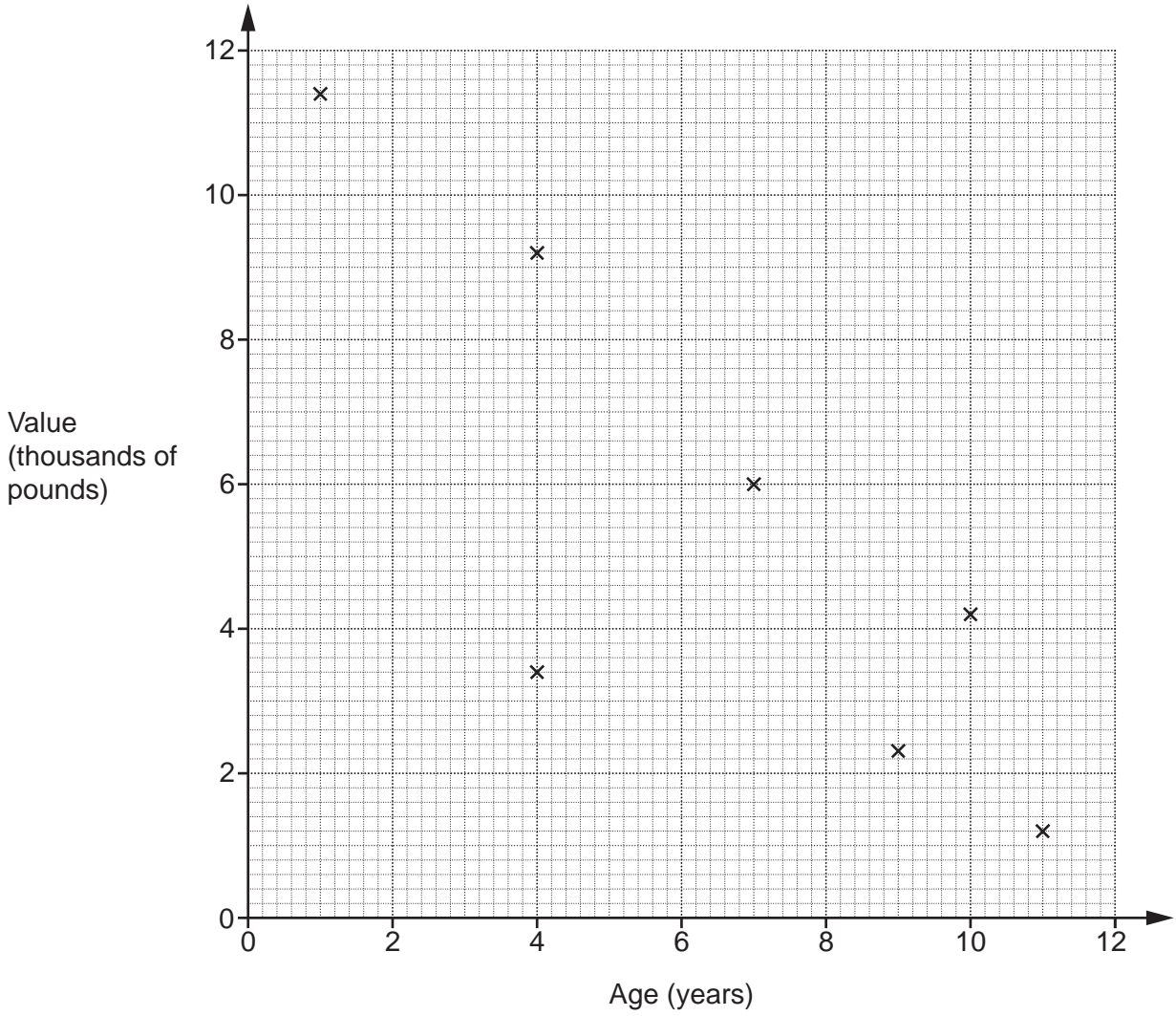

The table shows the ages and values of 11 cars of the same model.

Age (years)	4	7	11	1	9	10	4	3	7	8	12
Value (thousands of pounds)	9.2	6.0	1.2	11.4	2.3	4.2	3.4	8.0	5.6	5.0	0.4

The points for the first 7 cars are plotted on the scatter diagram.

(a) Plot the points for the remaining 4 cars. **[2]**

(b) Describe the type and strength of the correlation shown in the completed scatter diagram.

..... **[2]**

© OCR 2019

(c) One car lost its value more quickly than the other cars.

On the scatter diagram, draw a circle around the point representing this car. **[1]**

(d) By drawing a line of best fit, estimate the value of a car that is 6 years old.

(d) £ ..... **[2]**

(e) Explain the limitations of using the equation of the line of best fit to estimate the value of a car that is 16 years old.

.....

..... **[1]**

© OCR 2019

6

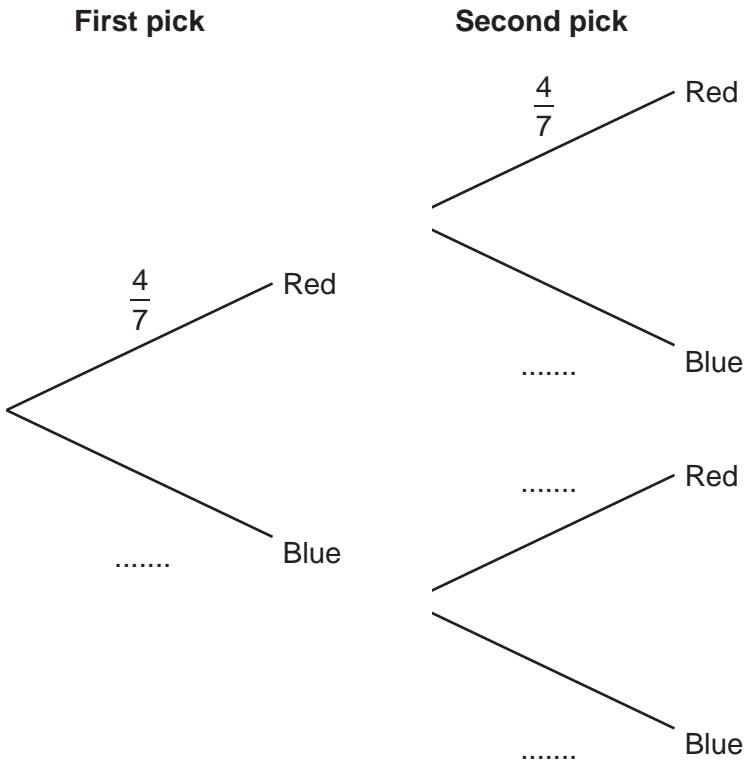

A bag contains 4 red counters and 3 blue counters only.
Jack picks a counter at random and then replaces it.
Jack then picks a second counter at random.

(a) Complete the tree diagram.

[2]

(b) Work out the probability that Jack picks two red counters.

(b) ..... **[2]**

© OCR 2019

7

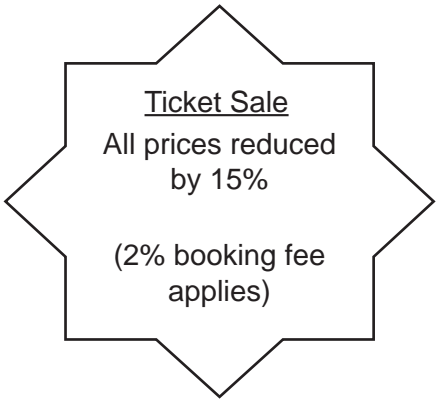

Adam buys some theatre tickets in a sale.

The normal prices are:

£80 for each adult
£40 for each child.

In the sale, the prices are reduced by 15%.
Adam buys 2 adult tickets and 1 child ticket at the sale price.
A 2% booking fee is then added to the total cost of the tickets.

Calculate the total amount that Adam must pay.

£ ..... **[6]**

© OCR 2019

8 Mrs Mills buys 4 packs of treats for her cats, Fluff and Tigger.

She gives Fluff $\frac{1}{6}$ of a pack each day.

She gives Tigger $\frac{1}{5}$ of a pack each day.

For how many complete days will the 4 packs of treats last?

..... **[5]**

© OCR 2019

9

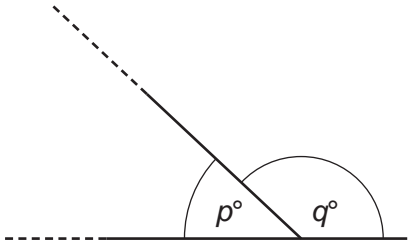

An interior angle of an isosceles triangle is $p°$ and an exterior angle is $q°$.

Not to scale

It is given that $q = 5p$.

(a) Write the ratio $p : q$ in its simplest form.

(a) ..... : ..... **[2]**

(b) Work out the two different possible sets of angles for the isosceles triangle.

(b) Triangle 1: .....°, ...°, ...°

Triangle 2: .....°, ...°, ...°

[4]

© OCR 2019

10 **(a)** Write $\frac{1}{6}$ as a recurring decimal.

(a) ..... **[2]**

(b) Elsa divides a two-digit number by another two-digit number.
She gets the answer $0.1\dot{5}$.

She says that there is only one possible pair of numbers that will give this answer.
Is she correct? Show how you decide.

..... **[4]**

11 **(a)** Simplify fully.

$$\sqrt{200}$$

(a) ..... **[2]**

(b) Evaluate.

$$8^{\frac{1}{3}}$$

(b) ..... **[1]**

© OCR 2019

12

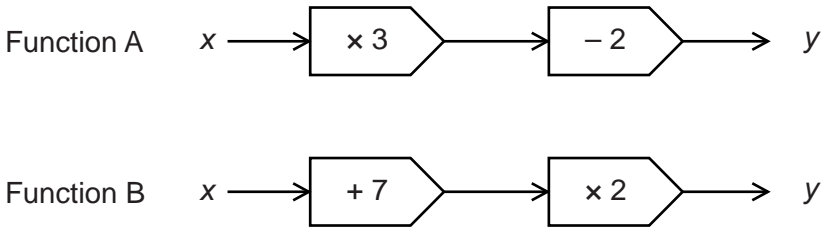

Here are two functions.

(a) Find an algebraic expression for the output of the **inverse** of function A when the input is x.

(a) ..... **[2]**

(b)

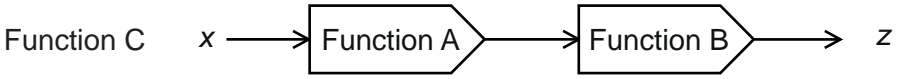

Here is a composite function C.

Find the value x when $z = 4x$.

(b) $x =$ ..... **[5]**

© OCR 2019

13

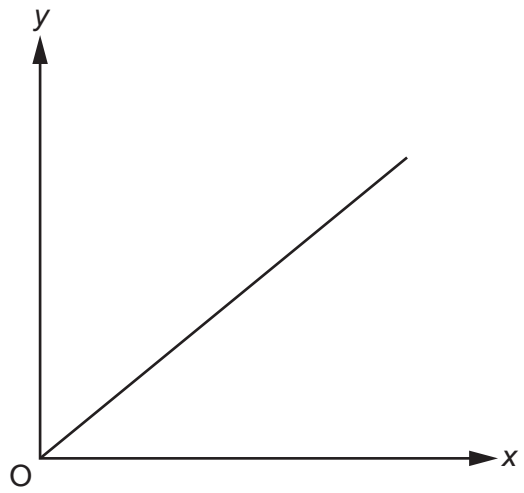

Shirley is asked to sketch a graph of $y = 5^x$ for $x \geqslant 0$.
She produces the following.

The graph has two errors.

How should they be corrected?

1 .....

.....

2 .....

..... **[2]**

© OCR 2019

14

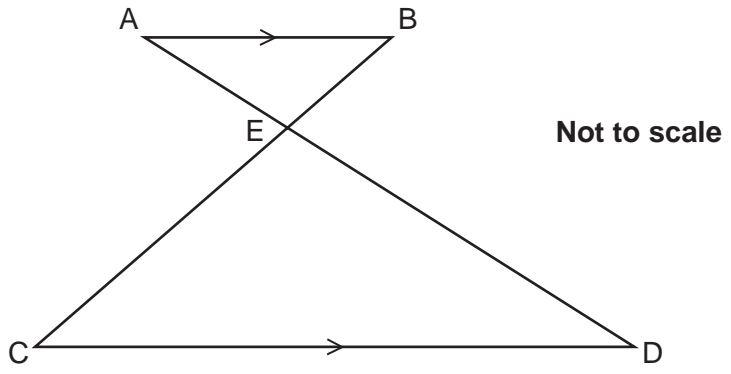

In the diagram AB is parallel to CD.
AED and BEC are straight lines.

Prove that triangle ABE is similar to triangle CDE.

.....

.....

.....

..... **[3]**

© OCR 2019

15

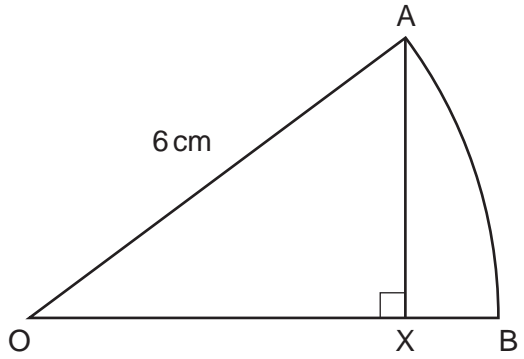

OAB is a sector of a circle, centre O.
OA = 6 cm and AX is perpendicular to OB.

Not to scale

The area of sector OAB is 6π cm^2.

Show that $AX = 3\sqrt{3}$ cm. **[6]**

© OCR 2019

16

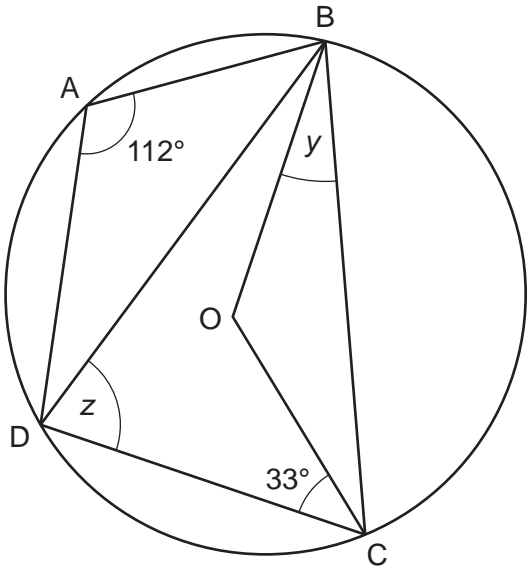

A, B, C and D are points on the circumference of a circle, centre O.

Angle BAD = 112° and angle DCO = 33°.

Not to scale

(a) Show that angle $y = 35°$.
Give reasons for each stage of your working. **[4]**

(b) Work out angle z.
Give reasons for your answer.

Angle z = ... ° because .....

.....

..... **[3]**

© OCR 2019

17 **(a)** Write $x^2 + 8x + 3$ in the form $(x + a)^2 - b$.

(a) ..... **[3]**

(b)

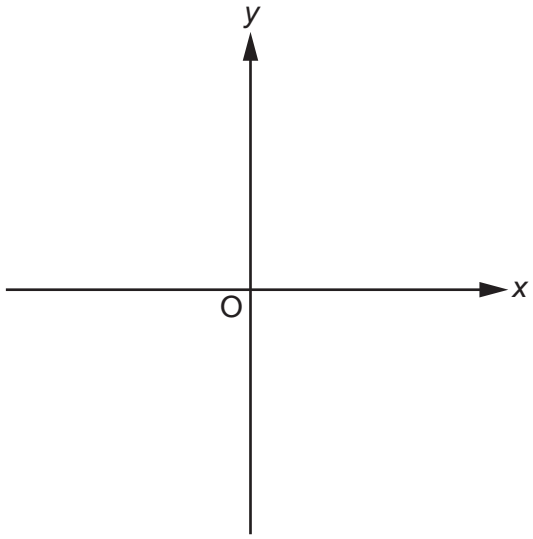

Sketch the graph of $y = x^2 + 8x + 3$.
Show clearly the coordinates of any turning points and the y-intercept.

[4]

© OCR 2019

18 21 people travelled to a meeting.

- 12 used a train.
- 6 used a car.
- 7 did not use a train or a car.
- Some used a train and a car.

Two people are chosen at random from those who used a train.

Find the probability that both these people also used a car.

..... **[6]**

© OCR 2019

19

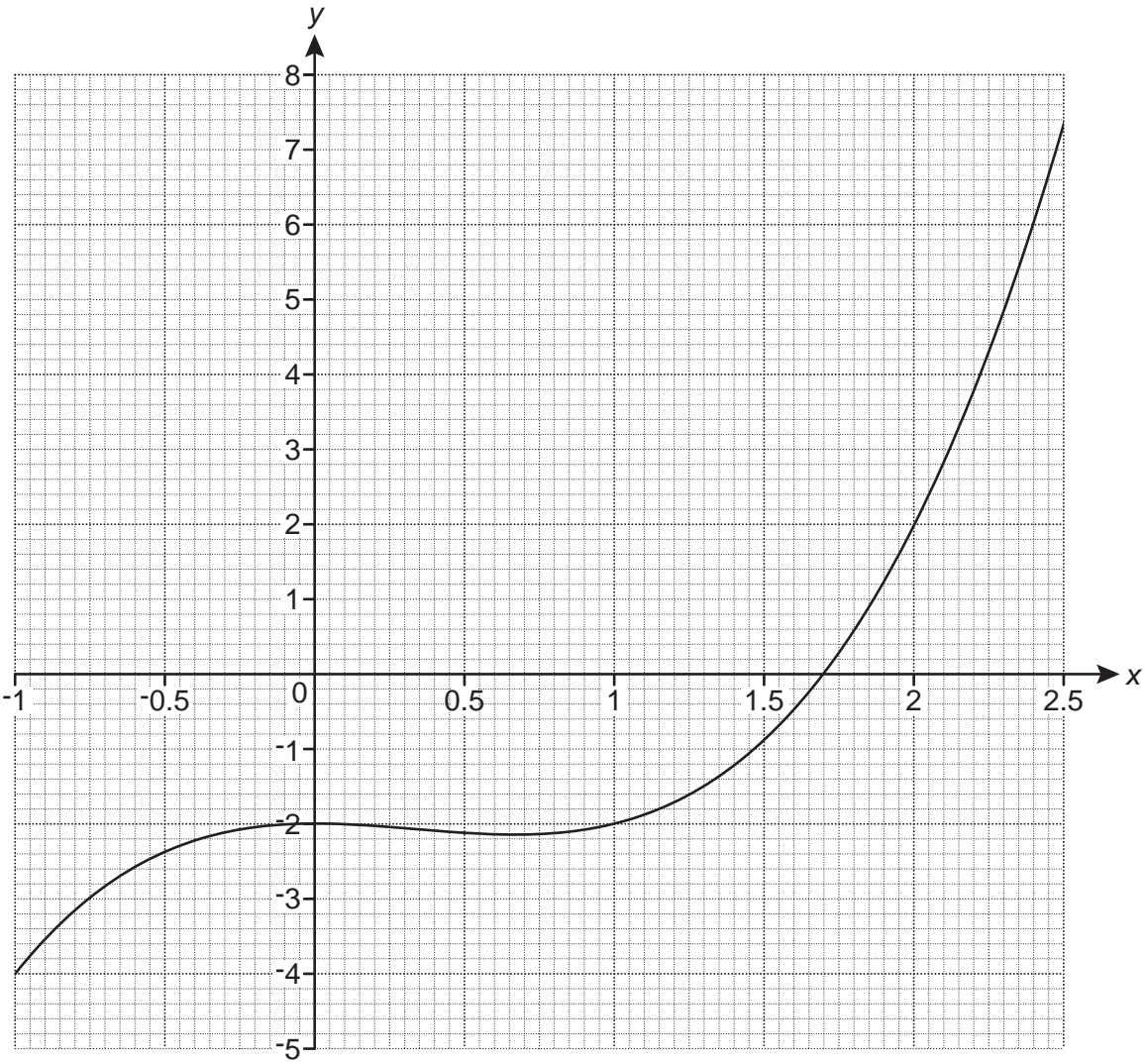

The graph of $y = x^3 - x^2 - 2$ is drawn on the grid.

(a) Use the graph to solve $x^3 - x^2 - 2 = 0$.
Give your answer correct to 1 decimal place.

$x =$ ..... **[1]**

© OCR 2019

(b) The equation $x^3 - x^2 + 5x - 6 = 0$ can be solved by finding the intersection of the graph of $y = x^3 - x^2 - 2$ and the line $y = ax + b$.

(i) Find the value of a and the value of b.

(b)(i) $a =$ .....

$b =$ ..... **[2]**

(ii) Hence, **use the graph** to solve the equation $x^3 - x^2 + 5x - 6 = 0$.
Give your answer correct to 1 decimal place.

(ii) $x =$ ..... **[3]**

END OF QUESTION PAPER

© OCR 2019

ADDITIONAL ANSWER SPACE

If additional space is required, you should use the following lined page(s). The question number(s) must be clearly shown in the margin(s).

OCR
Oxford Cambridge and RSA

Copyright Information

OCR is committed to seeking permission to reproduce all third-party content that it uses in its assessment materials. OCR has attempted to identify and contact all copyright holders whose work is used in this paper. To avoid the issue of disclosure of answer-related information to candidates, all copyright acknowledgements are reproduced in the OCR Copyright Acknowledgements Booklet. This is produced for each series of examinations and is freely available to download from our public website (www.ocr.org.uk) after the live examination series.

If OCR has unwittingly failed to correctly acknowledge or clear any third-party content in this assessment material, OCR will be happy to correct its mistake at the earliest possible opportunity.

For queries or further information please contact The OCR Copyright Team, The Triangle Building, Shaftesbury Road, Cambridge CB2 8EA.

OCR is part of the Cambridge Assessment Group; Cambridge Assessment is the brand name of University of Cambridge Local Examinations Syndicate (UCLES), which is itself a department of the University of Cambridge.

© OCR 2019