Model Solutions

PhysicsAndMathsTutor.com

Please check the examination details below before entering your candidate information

Candidate surname	Other names

Centre Number | Candidate Number

Pearson Edexcel
Level 1/Level 2 GCSE (9–1)

Thursday 8 November 2018

Morning (Time: 1 hour 30 minutes) | Paper Reference **1MA1/2H**

Mathematics

Paper 2 (Calculator)
Higher Tier

You must have: Ruler graduated in centimetres and millimetres, protractor, pair of compasses, pen, HB pencil, eraser, calculator. Tracing paper may be used.

Total Marks

Instructions

- Use **black** ink or ball-point pen.
- **Fill in the boxes** at the top of this page with your name, centre number and candidate number.
- Answer **all** questions.
- Answer the questions in the spaces provided – *there may be more space than you need.*
- You must **show all your working**.
- Diagrams are **NOT** accurately drawn, unless otherwise indicated.
- **Calculators may be used.**
- If your calculator does not have a π button, take the value of π to be 3.142 unless the question instructs otherwise.

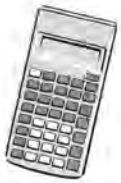

Information

- The total mark for this paper is 80
- The marks for **each** question are shown in brackets – *use this as a guide as to how much time to spend on each question.*

Advice

- Read each question carefully before you start to answer it.
- Keep an eye on the time.
- Try to answer every question.
- Check your answers if you have time at the end.

Turn over

P55588A

©2018 Pearson Education Ltd.

6/7/7/7/7/1/

P 5 5 5 8 8 A 0 1 2 0

Pearson

Answer ALL questions.

Write your answers in the spaces provided.

You must write down all the stages in your working.

1 $\mathscr{E}$ = {even numbers between 1 and 25} 2, 4, 6, 8, 10, 12, 14, 16, 18, 20, 22, 24
A = {2, 8, 10, 14}
B = {6, 8, 20}
C = {8, 18, 20, 22}

(a)

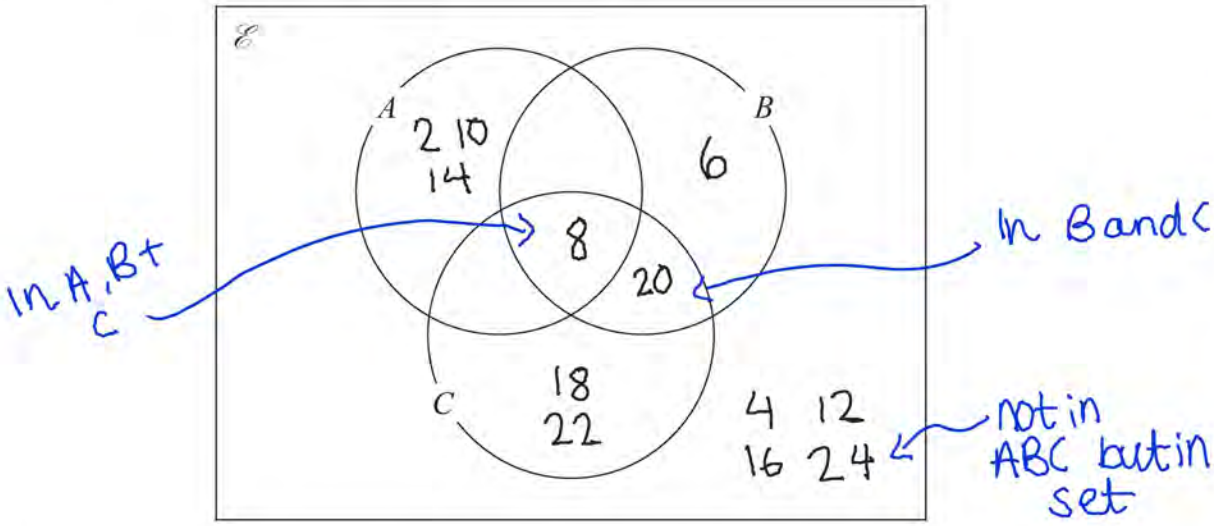

Complete the Venn diagram for this information.

(4)

A number is chosen at random from $\mathscr{E}$.

(b) Find the probability that the number is a member of $A \cap B$.

only 1 in A∩B (8) → $\frac{1}{12}$ ← Total numbers

A and B: 1, 8

$\frac{1}{12}$

(2)

(Total for Question 1 is 6 marks)

P 5 5 5 8 8 A 0 2 2 0

DO NOT WRITE IN THIS AREA
DO NOT WRITE IN THIS AREA
DO NOT WRITE IN THIS AREA

DO NOT WRITE IN THIS AREA

2

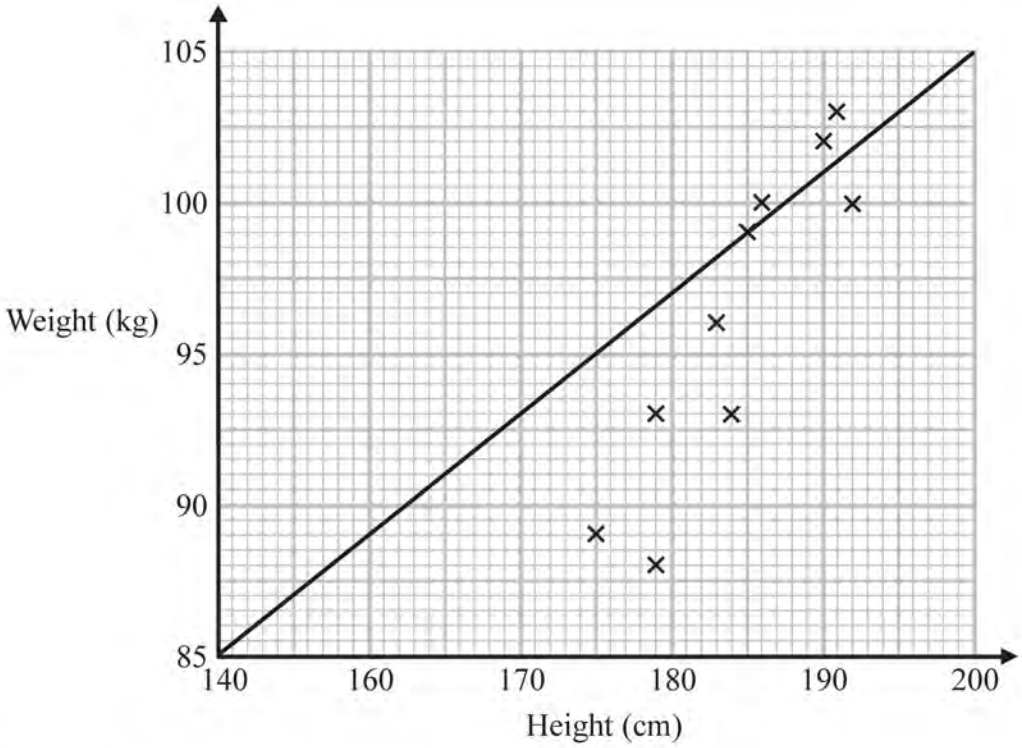

Sean has information about the height, in cm, and the weight, in kg, of each of ten rugby players.

He is asked to draw a scatter graph and a line of best fit for this information.

Here is his answer.

Sean has plotted the points accurately.

Write down two things that are wrong with his answer.

1 The line of best fit doesn't fit in the general trend

2 The x axis for height is missing 150cm

(Total for Question 2 is 2 marks)

3

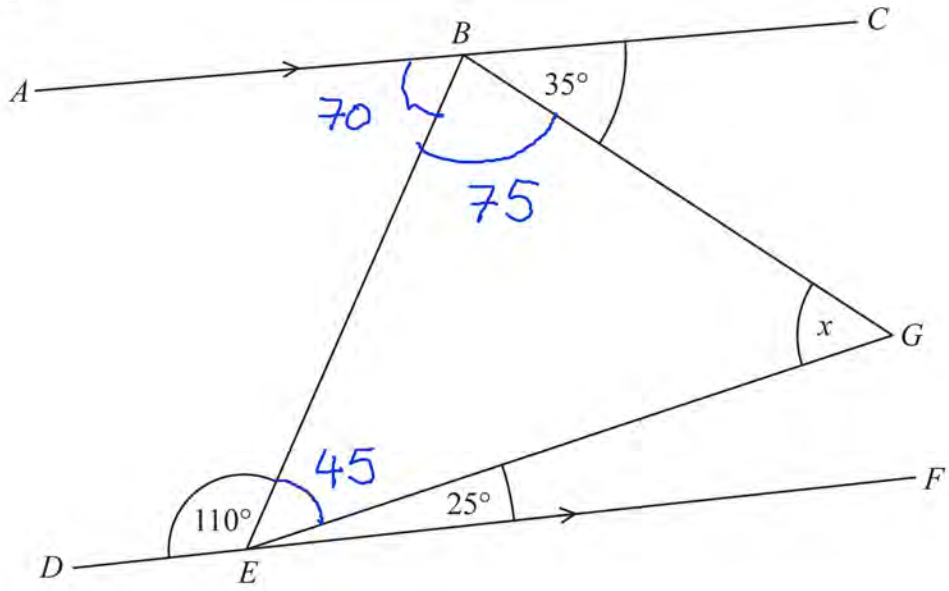

BEG is a triangle.

ABC and *DEF* are parallel lines.

Work out the size of angle *x*.
Give a reason for each stage of your working.

$\angle BEG = 180 - 25 - 110 = 45°$ angles on a straight line add up to 180°

$\angle EBA = 45 + 25 = 70°$ Alternate angles (Z) are equal

$\angle EBG = 180 - 70 - 35 = 75°$ angles on a straight line add to 180°

$\angle x = 180 - 75 - 45 = 60°$ angles in triangle add to 180

60 °

(Total for Question 3 is 4 marks)

DO NOT WRITE IN THIS AREA
DO NOT WRITE IN THIS AREA
DO NOT WRITE IN THIS AREA

DO NOT WRITE IN THIS AREA

4 Northern Bank has two types of account.
Both accounts pay compound interest.

Cash savings account	**Shares account**
Interest	Interest
2.5% per annum	3.5% per annum

Ali invests £2000 in the cash savings account.
Ben invests £1600 in the shares account.

(a) Work out who will get the most interest by the end of 3 years.
You must show all your working.

÷100

2.5% = 0.025

Ali

2.5 interest = ×1.025

3 years

$2000 \times 1.025^3 = £2153.78$

2153.78 − 2000 = £153.78 — Ali gains

Final amount − Initial amount = Gain

Ben 3.5 interest = ×1.035

$1600 \times 1.035^3 = £1773.95$

1773.95 − 1600 = £173.95 — Ben gains

173.95 > 153.78, Ben gains more interest

(4)

In the 3rd year the rate of interest for the shares account is changed to 4% per annum.

(b) Does this affect who will get the most interest by the end of 3 years?
Give a reason for your answer.

No, Ben already gets the most interest so increasing it means Ben gets even more

(1)

(Total for Question 4 is 5 marks)

5

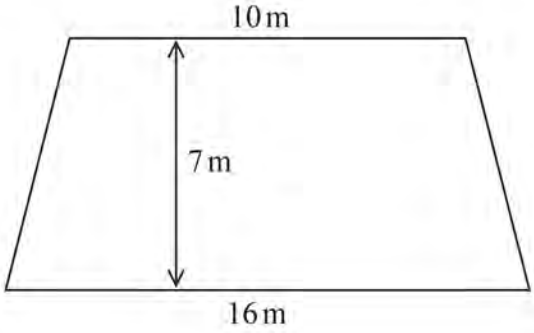

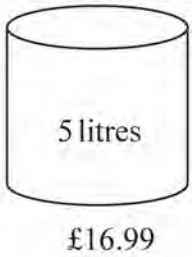

The diagram shows a floor in the shape of a trapezium.

John is going to paint the floor.

Each 5 litre tin of paint costs £16.99
1 litre of paint covers an area of $2\,m^2$

John has £160 to spend on paint.

Has John got enough money to buy all the paint he needs?
You must show how you get your answer.

Area of trapezium : $\frac{1}{2}(a+b)h$
$= \frac{1}{2}(10+16)\times 7 = 91\,cm^2$

Number of ℓ of paint $= 91 \div 2 = 45.5\,\ell$ → 1 ℓ covers $2m^2$

Number of 5ℓ tins $= 45.5 \div 5 = 9.1$
1 tin = 16.99 $= 10$ tins needed — round up

10 tins cost : $10 \times 16.99 = £169.90$

$169.90 > 160$, John doesn't have enough

(Total for Question 5 is 5 marks)

P 5 5 5 8 8 A 0 6 2 0

DO NOT WRITE IN THIS AREA
DO NOT WRITE IN THIS AREA
DO NOT WRITE IN THIS AREA

DO NOT WRITE IN THIS AREA

6 A is the point with coordinates (5, 9)
B is the point with coordinates (d, 15)

The gradient of the line AB is 3

Work out the value of d.

$(m)\text{gradient} = \frac{y_1 - y_2}{x_1 - x_2}$

$m = \frac{15-9}{d-5}$

$3 = \frac{6}{d-5}$

$\times$ $\div$

$d-5 = \frac{6}{3}$

$d-5=2$

$d=7$

$d=7$

(Total for Question 6 is 3 marks)

7 (a) Write the number 0.00008623 in standard form.

5 dp moves 5 times

between 1 and 10

8.623×10^{-5}

(1)

(b) Work out $\dfrac{3.2 \times 10^{3} + 5.1 \times 10^{-2}}{4.3 \times 10^{-4}}$

Give your answer in standard form, correct to 3 significant figures.

$= \dfrac{3200 + 0.051}{0.00043} = 7.44 \times 10^{6}$

3sf

1 < 5 round down

type in calc

7.44×10^{6}

(2)

(Total for Question 7 is 3 marks)

DO NOT WRITE IN THIS AREA
DO NOT WRITE IN THIS AREA
DO NOT WRITE IN THIS AREA

DO NOT WRITE IN THIS AREA

8

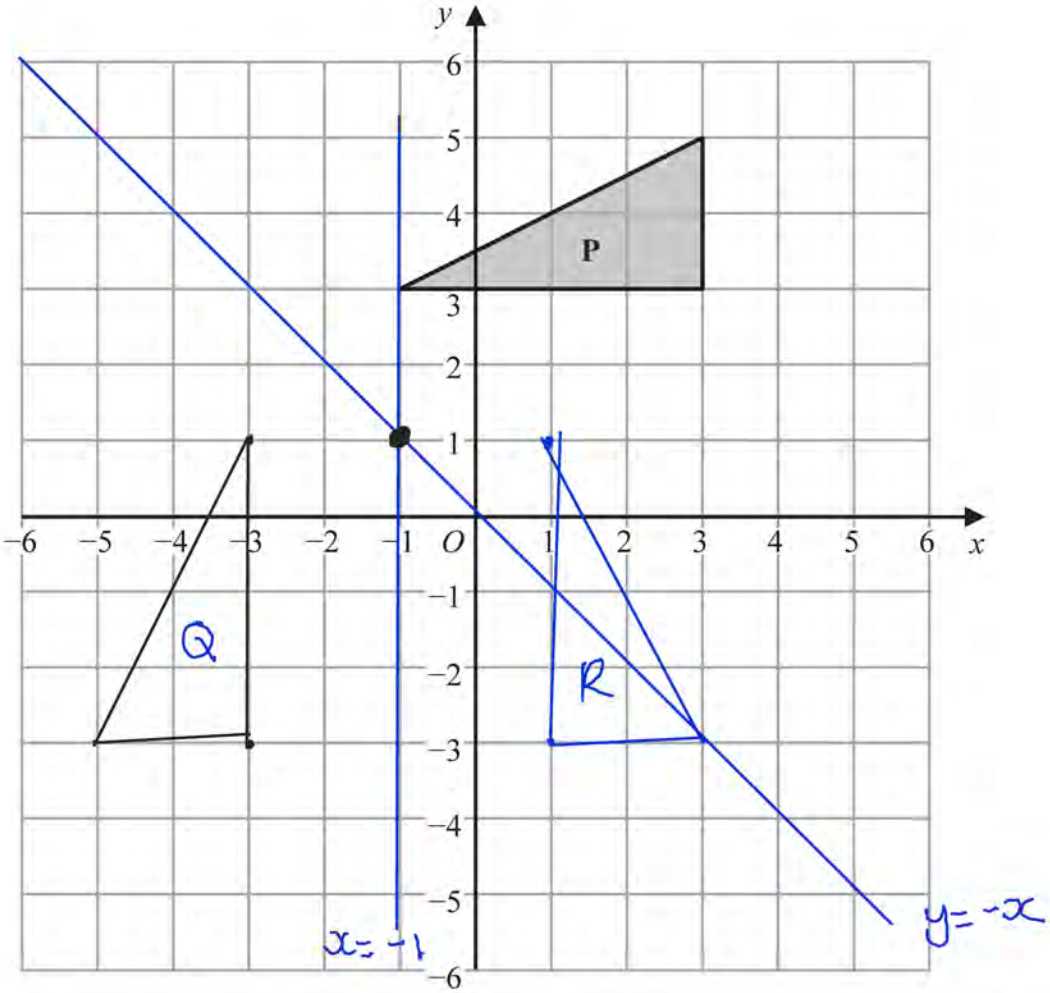

Triangle **P** is reflected in the line $y = -x$ to give triangle **Q**.
Triangle **Q** is reflected in the line $x = -1$ to give triangle **R**.

Describe fully the single transformation that maps triangle **R** to triangle **P**.

Rotation 90° anticlockwise about (−1, 1)

(Total for Question 8 is 3 marks)

9 Martin truncates the number N to 1 digit.
The result is 7 → ignores digit to right, Not rounding

Write down the error interval for N.

All digits in this interval would truncate to 7 → $7 \leq N < 8$

(Total for Question 9 is 2 marks)

10 Robert makes 50 litres of green paint by mixing litres of yellow paint and litres of blue paint in the ratio 2 : 3

2+3 = 5 50÷5=10
20 yellow : 30 blue

Yellow paint is sold in 5 litre tins.
Each tin of yellow paint costs £26

Blue paint is sold in 10 litre tins.
Each tin of blue paint costs £48

Robert sells all the green paint he makes in 10 litre tins.
He sells each tin of green paint for £66.96

Work out Robert's percentage profit on each tin of green paint he sells.

Yellow: 20÷5 = 4 tins bought 20ℓ
4×26 = £104

Blue : 30÷10 = 3 tins bought 30ℓ
3×48 = £144

Total Cost = 144+104 = £248

Sells : 50÷10 = 5 tins sold 50ℓ
5×66.96 = £334.80

Profit = £334.80 − 248 = £86.80

percentage = $\frac{86.80}{248} \times 100 = 35\%$

profit

costs

35 %

(Total for Question 10 is 5 marks)

P 5 5 5 8 8 A 0 1 0 2 0

DO NOT WRITE IN THIS AREA
DO NOT WRITE IN THIS AREA
DO NOT WRITE IN THIS AREA

DO NOT WRITE IN THIS AREA

11 In a restaurant there are

9 starter dishes
15 main dishes
8 dessert dishes

Janet is going to choose one of the following combinations for her meal.

a starter dish and a main dish
or a main dish and a dessert dish
or a starter dish, a main dish and a dessert dish

Show that there are 1335 different ways to choose the meal.

Starter and main = 9 x 15 = 135 ways +
Main and dessert = 15x8 = 120 ways +
S and M and D = 9x15x8 = 1080 ways
Total = 1335 ways

(Total for Question 11 is 3 marks)

12 (a) Write $\frac{4x^2 - 9}{6x + 9} \times \frac{2x}{x^2 - 3x}$ in the form $\frac{ax + b}{cx + d}$ where a, b, c and d are integers.

$$\frac{4x^2-9}{6x+9} = \frac{(2x+3)(2x-3)}{3(2x+3)} = \frac{2x-3}{3}$$

$$\frac{2x}{x^2-3x} = \frac{2}{x-3}$$

$$\frac{2x-3}{3} \times \frac{2}{x-3} = \frac{4x-6}{3x-9}$$

(3)

(b) Express $\frac{3}{x+1} + \frac{1}{x-2} - \frac{4}{x}$ as a single fraction in its simplest form.

$$\frac{3(x-2)(x)+(x+1)(x)-4(x^2-x-2)(x+1)}{(x+1)(x-2)(x)}$$

$$= \frac{3x^2-6x+x^2+x-4x^2+4x+8}{x(x+1)(x-2)}$$

$$= \frac{-x+8}{x(x+1)(x-2)}$$

(3)

(Total for Question 12 is 6 marks)

P 5 5 5 8 8 A 0 1 2 2 0

DO NOT WRITE IN THIS AREA
DO NOT WRITE IN THIS AREA
DO NOT WRITE IN THIS AREA

DO NOT WRITE IN THIS AREA

13

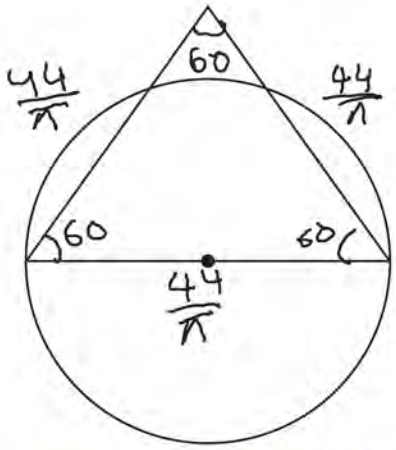

The diagram shows a circle and an equilateral triangle.

One side of the equilateral triangle is a diameter of the circle.
The circle has a circumference of 44 cm.

Work out the area of the triangle.
Give your answer correct to 3 significant figures.

Circumference = $\pi \times d$

$44 = \pi \times d$

$d = \frac{44}{\pi}$

Equalatral tri so all ∠ are 60° and sides are same lenght

Area = $\frac{1}{2} \times a \times b \times \sin C$

$= \frac{1}{2} \times \frac{44}{\pi} \times \frac{44}{\pi} \times \sin 60$

$= 84.9388\ldots \text{cm}^2$

3 < 5 round down

84.9 cm²

(Total for Question 13 is 3 marks)

14

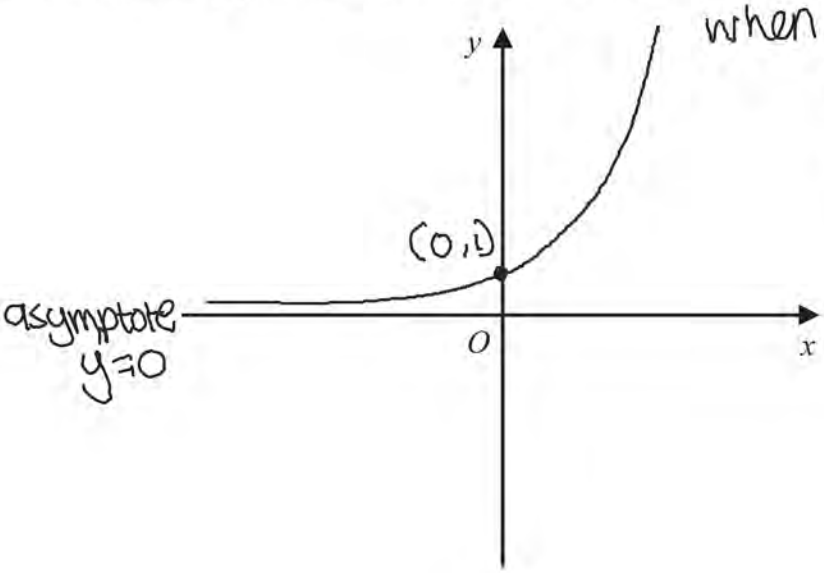

On the grid, sketch the curve with equation $y = 2^x$ ← exponential
Give the coordinates of any points of intersection with the axes.

when $x = 0$
$y = 2^0 = 1$
$y \neq 0$

(Total for Question 14 is 2 marks)

15 The equation of a circle is $x^2 + y^2 = 42.25$

Find the radius of the circle.

$x^2 + y^2 = r^2$

$r^2 = 42.25$

$\sqrt{\ }$

$r = 6.5$

6.5 cm

(Total for Question 15 is 1 mark)

16 There are only red counters and blue counters in a bag.

Joe takes at random a counter from the bag.
The probability that the counter is red is 0.65
Joe puts the counter back into the bag.

Mary takes at random a counter from the bag.
She puts the counter back into the bag.

(a) What is the probability that Joe and Mary take counters of different colours?

P(red) = 0.65
P(blue) = 1 − 0.65 = 0.35

Joe and Mary red and blue OR Joe and Mary + blue and red

0.65 × 0.35 + 0.35 × 0.65

= 0.455

0.455

(2)

There are 78 red counters in the bag.

(b) How many blue counters are there in the bag?

0.65 = 78 counters

÷ 13

0.05 = 6 counters

× 7

0.35 = 42 counters

P(Blue)

42

(2)

(Total for Question 16 is 4 marks)

P 5 5 5 8 8 A 0 1 4 2 0

DO NOT WRITE IN THIS AREA
DO NOT WRITE IN THIS AREA
DO NOT WRITE IN THIS AREA

DO NOT WRITE IN THIS AREA

17 p and q are two numbers such that $p > q$

When you subtract 5 from p and subtract 5 from q the answers are in the ratio 5 : 1
When you add 20 to p and add 20 to q the answers are in the ratio 5 : 2

Find the ratio $p : q$
Give your answer in its simplest form.

$p - 5 : q - 5$
$5 : 1$

$p + 20 : q + 20$
$5 : 2$

$\frac{p-5}{q-5} = \frac{5}{1}$

$p - 5 = 5q - 25$
$p = 5q - 20$

$5q - 20$ $\quad$ $+5q$

$\frac{p+20}{q+20} = \frac{5}{2}$

$10q = 5q + 100$
$5q = 100$
$q = 20$

$p = 5 \times 20 - 20$
$= 80$

$p : q$
$80 : 20$
$4 : 1$

4 : 1

(Total for Question 17 is 5 marks)

18 The straight line $\mathbf{L}_1$ passes through the points with coordinates (4, 6) and (12, 2)
The straight line $\mathbf{L}_2$ passes through the origin and has gradient −3

The lines $\mathbf{L}_1$ and $\mathbf{L}_2$ intersect at point P.

Find the coordinates of P.

L_2: $c = 0$ $m = -3$ $y = -3x + 0$
$y = -3x$

L_1: $m = \frac{y_1 - y_2}{x_1 - x_2} = \frac{2-6}{12-4} = \frac{-1}{2}$

$(4, 6)$ $y = -\frac{1}{2}x + c$
$6 = -\frac{1}{2} \times 4 + c$
$6 = -2 + c$ $+2$
$c = 8$ $y = -\frac{1}{2}x + 8$

Intersect: $-\frac{1}{2}x + 8 = -3x$ ← y values are equal
$+3x$ -8 $+3x$ -8
$\frac{5}{2}x = -8$ $\div 5/2$ $\div 5/2$
$x = \frac{-16}{5}$

$y = -3x$
$y = -3 \times \frac{-16}{5} = \frac{48}{5}$

$\left(\frac{-16}{5}, \frac{48}{5}\right)$

(Total for Question 18 is 4 marks)

P 5 5 5 8 8 A 0 1 6 2 0

DO NOT WRITE IN THIS AREA DO NOT WRITE IN THIS AREA DO NOT WRITE IN THIS AREA

DO NOT WRITE IN THIS AREA

19 Solve $22 < \frac{m^2 + 7}{4} < 32$

Show all your working.

$$22 < \frac{m^2+7}{4} < 32$$

$\times 4$ $\times 4$

$$88 < m^2 + 7 < 128$$

-7 -7

$$81 < m^2 < 121$$

$\sqrt{}$ $\sqrt{}$

square numbers have + and − values

(+) $9 < m < 11$

(−) $-9 > m > -11$

Change direction as you 'divide' by negative

$9 < m < 11$

OR $-9 > m > -11$

(Total for Question 19 is 5 marks)

20

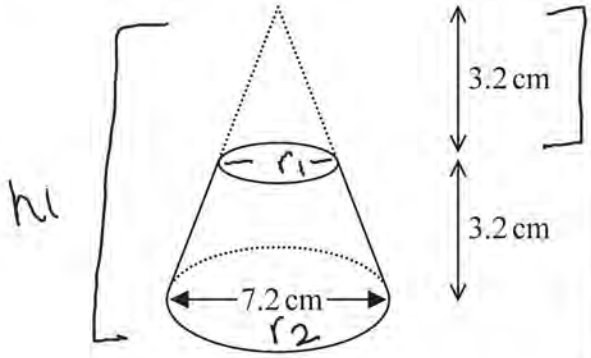

Here is a frustum of a cone.

n2
Volume of sphere = $\frac{4}{3}\pi r^3$

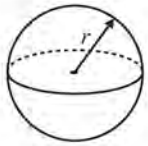

Volume of cone = $\frac{1}{3}\pi r^2 h$

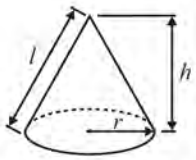

The diagram shows that the frustum is made by removing a cone with height 3.2 cm from a solid cone with height 6.4 cm and base diameter 7.2 cm.

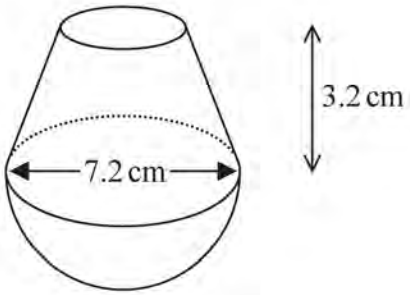

The frustum is joined to a solid hemisphere of diameter 7.2 cm to form the solid **S** shown below.

Solid **S**

The density of the frustum is 2.4 g/cm^3
The density of the hemisphere is 4.8 g/cm^3

Calculate the average density of solid **S**.

Volume of Frustrum = $\frac{1}{3}\pi r_1^2 h_1 - \frac{1}{3}\pi r_2^2 h_2$

Sf: $\frac{3.2+3.2}{3.2} = 2$

$r_1 = 7.2 \div 2 = 3.6$

$r_2 = 3.6 \div 2 = 1.8$

$d_2 = d_1 \div 2 = 7.2 \div 2 = 3.6$ cm

Volume of Frustrum:

$\frac{1}{3} \times \pi \times 3.6^2 \times 6.4 - \frac{1}{3} \times \pi \times 1.8^2 \times 3.2$

$= 24.192\pi$ cm^3

P 5 5 5 8 8 A 0 1 8 2 0

DO NOT WRITE IN THIS AREA
DO NOT WRITE IN THIS AREA
DO NOT WRITE IN THIS AREA

Volume of hemisphere : $\frac{1}{2} \times \frac{4}{3} \times \pi \times 3.6^2$

$= 8.64\pi \text{ cm}^3$

Density = $\frac{\text{Mass}}{\text{Volume}}$

Mass of frustrum $= 2.4 \times 24.192\pi$

$\approx 182.4\text{g}$

Mass of hemisphere $= 4.8 \times 8.64\pi$

$= 468.96$

Density $= \frac{182.4 + 468.96}{76.0 + 97.7}$

$= 3.75 \text{ g/cm}^3$

3.75 g/cm³

(Total for Question 20 is 5 marks)

DO NOT WRITE IN THIS AREA
DO NOT WRITE IN THIS AREA
DO NOT WRITE IN THIS AREA

21

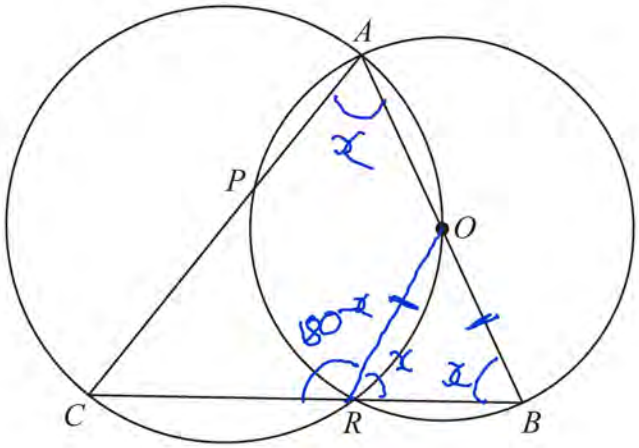

A, *B*, *R* and *P* are four points on a circle with centre *O*.
A, *O*, *R* and *C* are four points on a different circle.
The two circles intersect at the points *A* and *R*.

CPA, *CRB* and *AOB* are straight lines.

Prove that angle *CAB* = angle *ABC*.

ACRO is a cyclic quad

$\angle CRO = 180 - x$ opp angles in cyclic quad add to 180

$\angle ORB = 180 - (180 - x) = x$ angles on a straight line add to 180

$\angle ABC = x$ OR = OB (radius)
Base angles are equal of isosceles tri

Therefore $\angle CAB = \angle ABC$

(Total for Question 21 is 4 marks)

TOTAL FOR PAPER IS 80 MARKS

DO NOT WRITE IN THIS AREA
DO NOT WRITE IN THIS AREA
DO NOT WRITE IN THIS AREA