AQA

Model Solutions

Please write clearly in block capitals.

Centre number | | | | | | Candidate number | | | | |

Surname _____

Forename(s) _____

Candidate signature _____

GCSE
MATHEMATICS

F

Foundation Tier Paper 3 Calculator

Tuesday 13 June 2017 Morning Time allowed: 1 hour 30 minutes

Materials

For this paper you must have:
- a calculator
- mathematical instruments.

Instructions
- Use black ink or black ball-point pen. Draw diagrams in pencil.
- Answer **all** questions.
- You must answer the questions in the spaces provided. Do not write outside the box around each page or on blank pages.
- Do all rough work in this book. Cross through any work you do not want to be marked.

Information
- The marks for questions are shown in brackets.
- The maximum mark for this paper is 80.
- You may ask for more answer paper, graph paper and tracing paper. These must be tagged securely to this answer book.

Advice
- In all calculations, show clearly how you work out your answer.

For Examiner's Use	
Pages	Mark
2–3	
4–5	
6–7	
8–9	
10–11	
12–13	
14–15	
16–17	
18–19	
20–21	
22–23	
24–25	
TOTAL	

Do not write outside the box

Answer **all** questions in the spaces provided

1 Circle the lowest of these temperatures.

[1 mark]

–4.9°C 0°C –7°C 0.1°C

2 Circle the expression that is four times bigger than n. — $4 \times n$

[1 mark]

$n + 4$ $4n$ $\frac{n}{4}$ n^4

3 Circle the fraction **greater** than $\frac{3}{10}$ $= 0.3$

[1 mark]

$\frac{1}{3}$ $\frac{3}{11}$ $\frac{4}{15}$ $\frac{29}{100}$

$= 0.33..$ $0.2727..$ $0.266..$ 0.29

Do not write outside the box

4 Circle the value of 2^5 $2 \times 2 \times 2 \times 2 \times 2 = 32$

[1 mark]

10 25 32 64

5 (a) Simplify $a \times a \times a + b + b$ $a^3 + 2b$

[2 marks]

Answer $a^3 + 2b$

5 (b) Simplify $5(x + 3) - x + 2$

[3 marks]

$= 5x + 15 - x + 2$

$= 4x + 17$

Answer

Turn over for the next question

9

Do not write outside the box

6 Twelve cards numbered 1 to 12 are put into six pairs.

Each pair has a total.

Complete the table to show the pairs and their totals.

[4 marks]

Each number can only be used once

Cards	Total
1 and 2	3
6 and 3	9
4 and 7	11
5 and 9	14
8 and 11	19
10 and 12	22

now only way is 8 and 11 (2)

only way is 10 and 12 (1)

Do not write outside the box

7

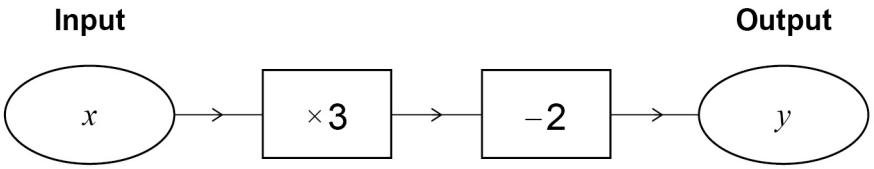

Here is a number machine.

7 (a) Work out the output when the input is 4

[1 mark]

4 × 3 = 12

12 − 2 = 10

Answer 10

7 (b) Work out the output when the input is –4

[1 mark]

−4 × 3 = −12

−12 − 2 = −14

Answer −14

Turn over for the next question

6

Do not write outside the box

8

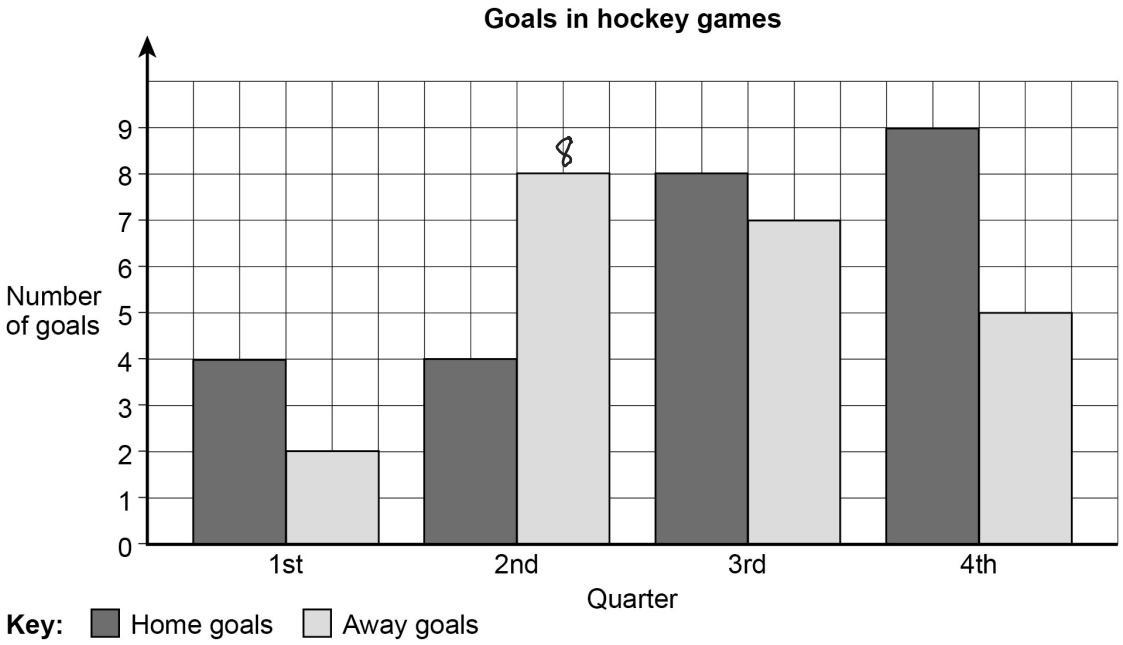

Here is information about the goals scored in some hockey games.

Each game has four quarters.

8 (a) Which quarter was the ~~mode~~ most for **away** goals? lighter

Circle your answer.

[1 mark]

1st 2nd 3rd 4th

8 (b) There were 10 games.

Work out the mean number of goals per game.

[2 marks]

$\frac{\text{Total goals}}{\text{games}} = \frac{4+2+4+8+8+7+9+5}{10} = \frac{47}{10}$

Answer 4.7

Do not write outside the box

8 (c) In total, how many **more** home goals were scored than away goals?

[2 marks]

Number of home goals: 4+4+8+9= 25

No of away goals: 2+8+7+5=22

25 - 22 = 3

Answer 3

8 (d) Rob says,

"More home teams **must** have won because there were more home goals."

Is he correct?

Give a reason for your answer.

[1 mark]

No, because the home team could score alot more goals in one game but draw/lose other games

6

Turn over ►

Do not write outside the box

9 (a) List **all** the factors of 30 Numbers that are divisible by 30

[2 marks]

1x30, 2x15, 3x10, ~~4x~~, 5x6

Not a factor

Answer 1, 2, 3, 5, 6, 10, 15, 30

9 (b) A factor of 30 is chosen at random.

What is the probability that it is a 2-digit number?

[1 mark]

Total 2digit factors = 3

Total factors = 8 P(2digit) =

Answer 3/8

Do not write outside the box

10 Each shape below has an area of 24 cm^2

Complete the missing lengths.

[3 marks]

$l \times w = 24$

$6 \times w = 24$

$w = 4$

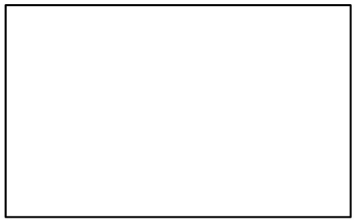

Rectangle

4 cm

6 cm

Not drawn accurately

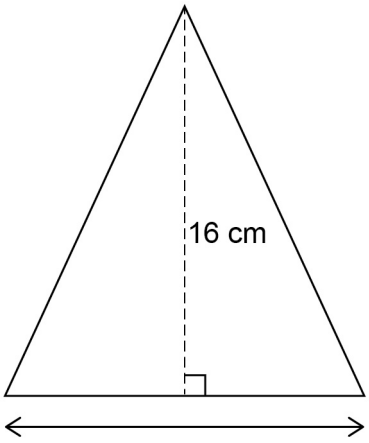

Triangle

$\frac{1}{2} \times b \times h = 24$

$\frac{16 \times b}{2} = 24$

$16 \times b = 48$

$b = 3$

3 cm

Turn over for the next question

6

Do not write outside the box

11 A television channel shows 12 minutes of adverts in each half hour.

How many **minutes** of adverts does it show from 5 am to 11 pm?

[3 marks]

5:00 23:00

5 am - 11pm = 18hours

23 - 5 = 18

= 36 half an hours x2

Advert = 36 × 12 = 432

Answer 432 minutes

12 Put these probabilities in order, starting with the least likely. smallest - biggest

0.44 44% (4)

$\frac{1}{4}$ 0.25 (1)

0.404 (3)

$\frac{4}{10}$ 0.4 (2)

[2 marks]

Answer $\frac{1}{4}$, $\frac{4}{10}$, 0.404, 44%

Do not write outside the box

13

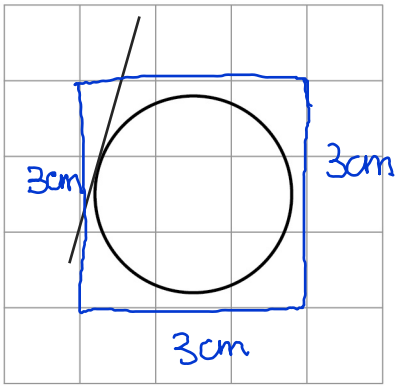

A circle is drawn on a centimetre grid.

touches circle at one point

13 (a) Draw a tangent to the circle.

[1 mark]

13 (b) Grace works out that the area of the circle is more than 9 cm^2

Why must this be wrong?

[1 mark]

Looking at the area of the square it is $3 \times 3 = 9cm^2$. The area of the square is more than the circle's area. So this statement must be wrong

Turn over for the next question

7

Do not write outside the box

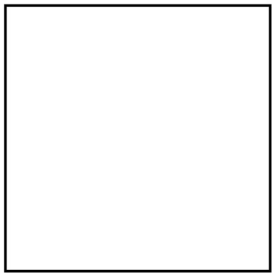

14 (a) The front elevation, side elevation and plan of a solid are all the same, as shown.

Write down the name of the solid.

[1 mark]

Answer Cube

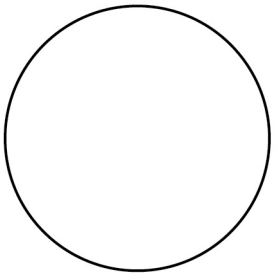

14 (b) The front elevation, side elevation and plan of a solid are all the same, as shown.

Write down the name of the solid.

[1 mark]

Answer Sphere

Do not write outside the box

15 Show that there are **exactly** five 3-digit cube numbers.

[3 marks]

$4^3 = 64$ ✗

$5^3 = 125$ ✓ 1

$6^3 = 216$ ✓ 2

$7^3 = 343$ ✓ 3

$8^3 = 512$ ✓ 4

$9^3 = 729$ ✓ 5

$10^3 = 1000$ ✗

There are 5 3digit cube numbers

Turn over for the next question

5

Do not write outside the box

16

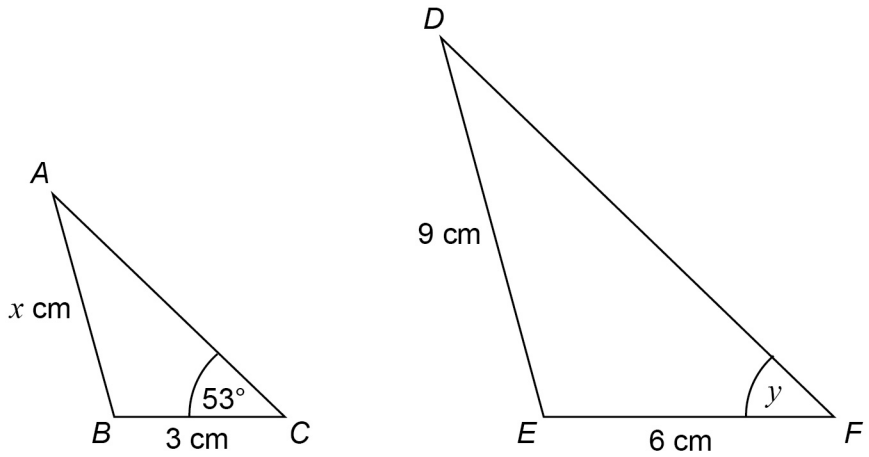

Triangles *ABC* and *DEF* are similar.

Not drawn accurately

16 (a) Work out the value of x.

[2 marks]

scale factor = $\frac{BC}{EF} = \frac{3}{6} = \frac{1}{2}$

$9 \times \frac{1}{2} = 4.5$

Answer $x = 4.5$ cm

16 (b) Write down the size of angle y. – Angles are same because triangles are similar

[1 mark]

Answer 53 degrees

Do not write outside the box

17 *CD* and *PQ* are lines of length 12 cm

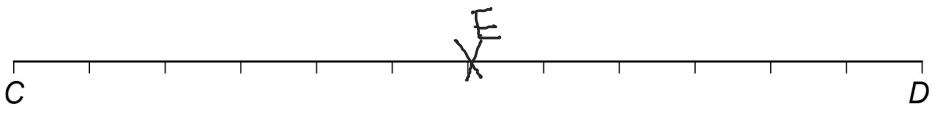

17 (a) *CE* : *CD* = 1 : 2 CE is halfway as CD is double

Mark point *E* on the line with a cross.

[1 mark]

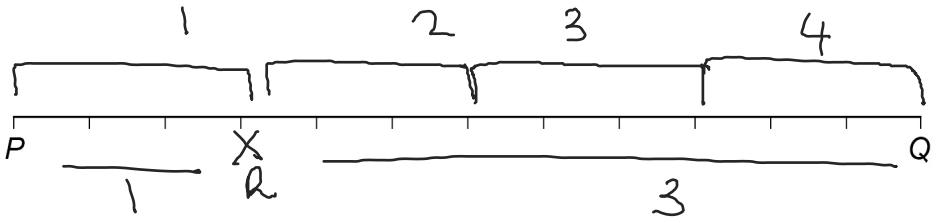

17 (b) *PR* : *RQ* = 1 : 3 = 4 parts

Mark point *R* on the line with a cross.

[1 mark]

Turn over for the next question

5

Do not write outside the box

18

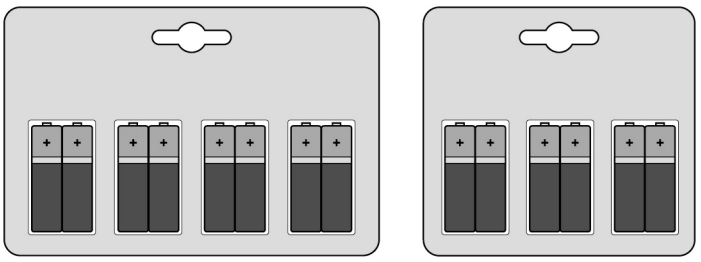

A shop sells two brands of battery.

Brand A
Pack of 8
Price £3.60

Brand B
Pack of 6
Price £2.94

One brand A battery powers a toy for 5 hours.

One brand B battery powers the same toy for $5\frac{1}{2}$ hours.

Which brand is better value?

You **must** show your working.

[5 marks]

Brand A: Total hours = 5 x 8 = 40 hours for £3.60

÷40 40h : £3.60 ÷40

1 hour is £0.09

Brand B: Total hours = 5½ x 6 = 33 hours for £2.94

÷33 33h : £2.94 ÷33

1 hour : £0.08909...

0.089 < 0.9 so B has better value.

Answer Brand B

Do not write outside the box

19 The value of x can be 2 or 5

The value of y can be 3 or 12

19 (a) List the possible values of xy

[2 marks]

	1	2	3	4
	$x=2$ $y=3$	$x=2$ $y=12$	$x=5$ $y=3$	$x=5$ $y=12$
xy:	6	24	15	60

Answer 6, 15, 24, 60

19 (b) Work out the **least** possible value of $\frac{x-y}{x}$

You **must** show your working.

[2 marks]

$$\text{Least} = \frac{\text{lowest value}}{\text{highest}} \quad \text{highest} - \text{lowest}$$

$$= \frac{2-12}{2} = -5$$

Answer -5

Turn over for the next question

9

Do not write outside the box

20 An exam has two papers.

Anil scores

33 out of 60 on paper 1

and

75 out of 100 on paper 2

Work out his percentage score for the exam.

[3 marks]

Total marks available = 60 + 100 = 160

Total marks scored = 75 + 33 = 108

Percentage = $\frac{108}{160} \times 100$

$\frac{27}{40} \times 100$

= 67.5%

Answer _____ %

Do not write outside the box

21 Purple paint is made by mixing red paint and blue paint in the ratio 5 : 2

Yan has 30 litres of red paint and 9 litres of blue paint.

What is the **maximum** amount of purple paint he can make?

[3 marks]

using all red

5 : 2

x6 x6

30 : 12

Not enough blue

using all blue

5 : 2

x4.5 x4.5

22.5 : 9

22.5 + 9 = 31.5

Answer 31.5 litres

Turn over for the next question

6

Do not write outside the box

22

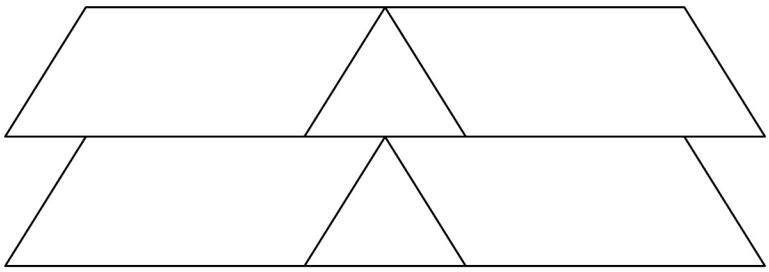

This shape is made from two triangles and four congruent parallelograms.

Not drawn accurately

For each statement, tick the correct box.

22 (a) The triangles are equilateral.

[1 mark]

- [ ] Must be true
- [x] Could be true — could be isosceles
- [ ] Must be false

22 (b) The triangles are congruent.

[1 mark]

- [x] Must be true — parallelograms are congruent
- [ ] Could be true
- [ ] Must be false

Do not write outside the box

23 (a) The length of a pipe is 6 metres to the nearest metre.

Complete the error interval for the length of the pipe.

[2 marks]

all values
that round to
6

Answer 5.5 m ⩽ length < 6.5 m

23 (b) The length of a different pipe is 4 metres to the nearest metre.

Olly says,

3.5 ≤ m < 4.5

"The total length of the two pipes is 11 metres to the nearest metre."

Give an example to show that he could be correct.

[2 marks]

Could be : 6.4+4.4 = 10.8 10.8 rounds to 11

BUT 3.5 + 5.5 = 9 , which rounds to 9

Turn over for the next question

6

Do not write outside the box

24

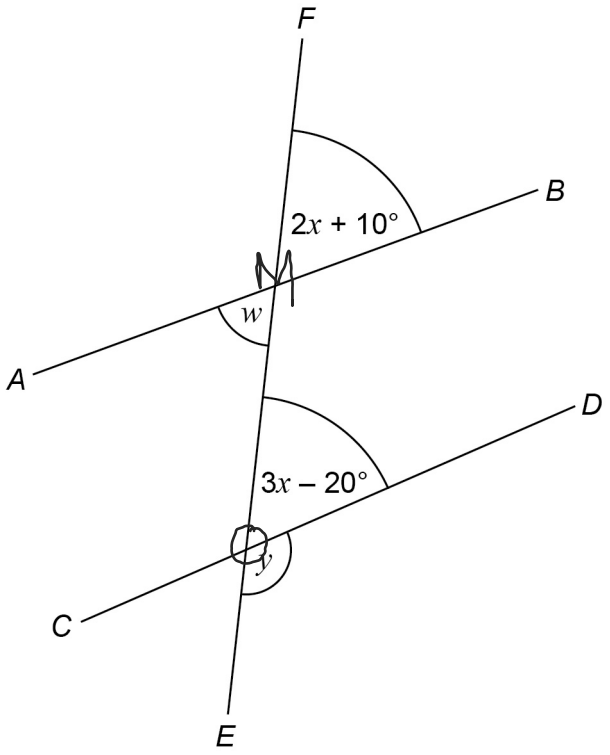

AB, *CD* and *EF* are straight lines.

Not drawn accurately

24 (a) Ava assumes that *AB* and *CD* are parallel.

What answer should she get for the size of angle y?

[4 marks]

$\angle BMF = \angle DOE$ - congruent angle

$3x - 20 = 2x + 10$

$x - 20 = 10$

$x = 30°$

angles on straight line add to 180

$y = 180 - (3 \times 30 - 20)$

$= 180 - 70$

Answer 110 degrees

Do not write outside the box

24 (b) In fact,

AB and *CD* are **not** parallel

angle w is 60°

What effect does this have on the size of angle y?

Tick a box.

$w = 60$

$2x + 10 = 60$ — opposite angles are equal

$2x = 50$

$x = 25°$

$y = 180 - (3 \times 25 - 20)$

$= 180 - 55$

$= 125°$

so y is bigger

- [x] y is bigger
- [ ] y is the same
- [ ] y is smaller

Show working to support your answer.

[3 marks]

Turn over for the next question

7

Do not write outside the box

25 There are 720 boys and 700 girls in a school.

The probability that a boy chosen at random studies French is $\frac{2}{3}$

The probability that a girl chosen at random studies French is $\frac{3}{5}$

25 (a) Work out the number of students in the school who study French.

[3 marks]

$\frac{2}{3}$ of 720 = 480

$\frac{3}{5}$ of 700 = 420

480 + 420 = 900

Answer 900 students

25 (b) Work out the probability that a student chosen at random from the whole school does **not** study French.

[2 marks]

Total number of students = 700 + 720 = 1420

Not studying French = 1420 − 900 = 520

Probability = $\frac{520}{1420}$

Answer = $26/71$

Do not write outside the box

add to

multiply to

26 Circle the expression equivalent to $x^2 - 4x - 12$

[1 mark]

$(x - 4)(x - 8)$ $(x + 3)(x - 4)$ $(x - 12)(x + 1)$ $(x + 2)(x - 6)$

$-4 \times -8 = 32$
$-4 - 8 = -12$

$3 - 4 = -1$
$3 \times -4 = -12$

$-12 + 1 = -11$
$-12 \times 1 = -12$

$2 - 6 = -4$
$2 \times -6 = -12$

27 How are the whole number solutions to A and B different?

A Solve $3 \leqslant 3x < 18$

B Solve $3 < 3x \leqslant 18$

[2 marks]

A: $3 \leq 3x < 18$ $\div 3$

$1 \leq x < 6$

solutions : 1, 2, 3, 4, 5

B: $3 < 3x \leq 18$

$1 < x \leq 6$ 2, 3, 4, 5, 6

A includes the lower bound as x is more or equal to 1.

B includes the upper bound as x is less or equal to 6

END OF QUESTIONS

8

Do not write outside the box

There are no questions printed on this page

DO NOT WRITE ON THIS PAGE
ANSWER IN THE SPACES PROVIDED

Do not write outside the box

There are no questions printed on this page

DO NOT WRITE ON THIS PAGE
ANSWER IN THE SPACES PROVIDED

Do not write outside the box

There are no questions printed on this page

DO NOT WRITE ON THIS PAGE
ANSWER IN THE SPACES PROVIDED

Copyright Information

For confidentiality purposes, from the November 2015 examination series, acknowledgements of third party copyright material will be published in a separate booklet rather than including them on the examination paper or support materials. This booklet is published after each examination series and is available for free download from www.aqa.org.uk after the live examination series.

Permission to reproduce all copyright material has been applied for. In some cases, efforts to contact copyright-holders may have been unsuccessful and AQA will be happy to rectify any omissions of acknowledgements. If you have any queries please contact the Copyright Team, AQA, Stag Hill House, Guildford, GU2 7XJ.

Copyright © 2017 AQA and its licensors. All rights reserved.