Write your name here

Surname	Other names

Pearson Edexcel
International Advanced Level

Centre Number | Candidate Number

Decision Mathematics D1

Advanced/Advanced Subsidiary

Wednesday 22 January 2014 – Morning
Time: 1 hour 30 minutes

Paper Reference
WDM01/01

Answer Book
Do not return the question paper with the answer book.

Total Marks

Turn over

P43013A

©2014 Pearson Education Ltd.

5/5/5/5/5/5/

P 4 3 0 1 3 A 0 1 1 6

PEARSON

Leave blank

1.

Leave blank

Question 1 continued

Q1

(Total 8 marks)

Leave blank

2.

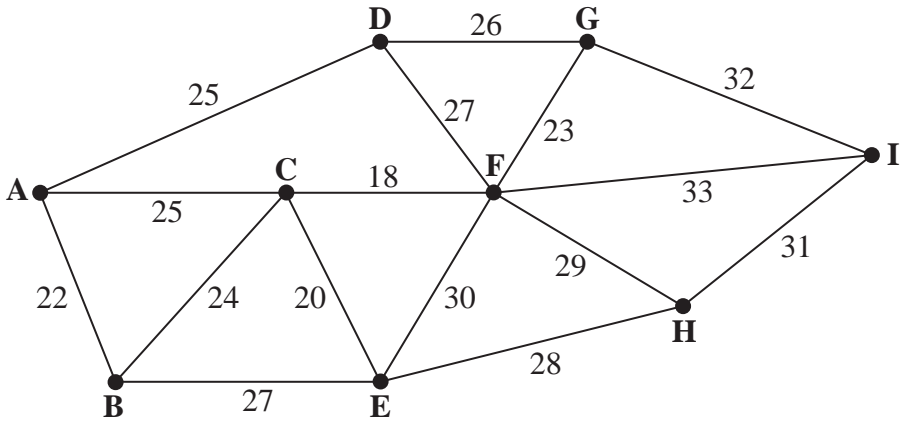

Figure 1

(a)

(b) Minimum cost: £_____

P 4 3 0 1 3 A 0 4 1 6

Leave blank

Question 2 continued

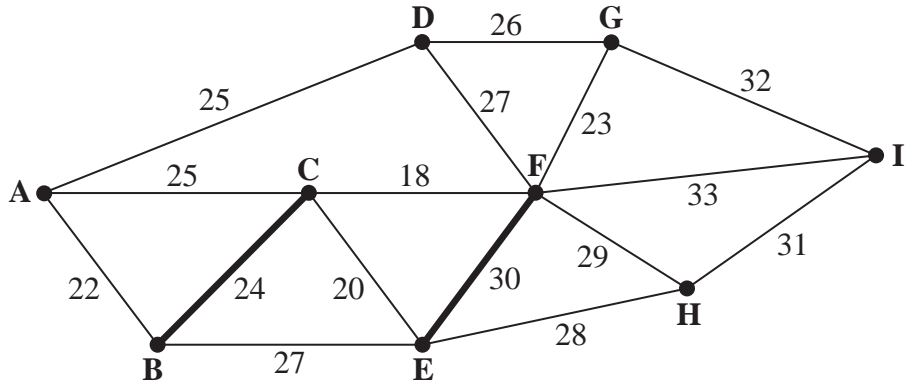

Diagram 1

(c) (i)

(c) (ii)

(d) New minimum cost: £_____

(Total 10 marks)

Q2

Leave blank

3.

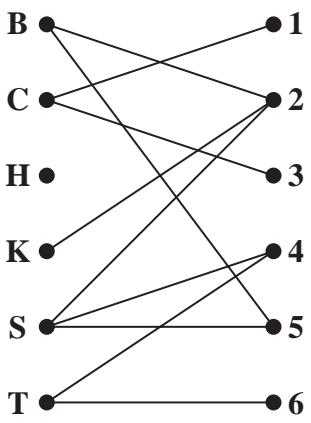

Figure 2

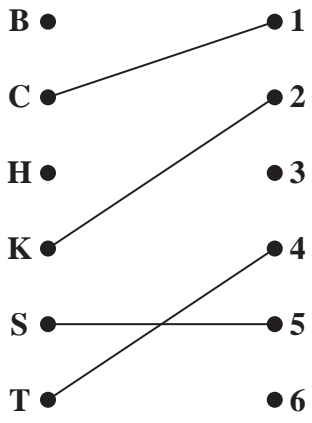

Figure 3

Leave blank

Question 3 continued

B ●	● **1**	**B** ●	● **1**
C ●	● **2**	**C** ●	● **2**
H ●	● **3**	**H** ●	● **3**
K ●	● **4**	**K** ●	● **4**
S ●	● **5**	**S** ●	● **5**
T ●	● **6**	**T** ●	● **6**

Q3

(Total 8 marks)

Leave blank

4.

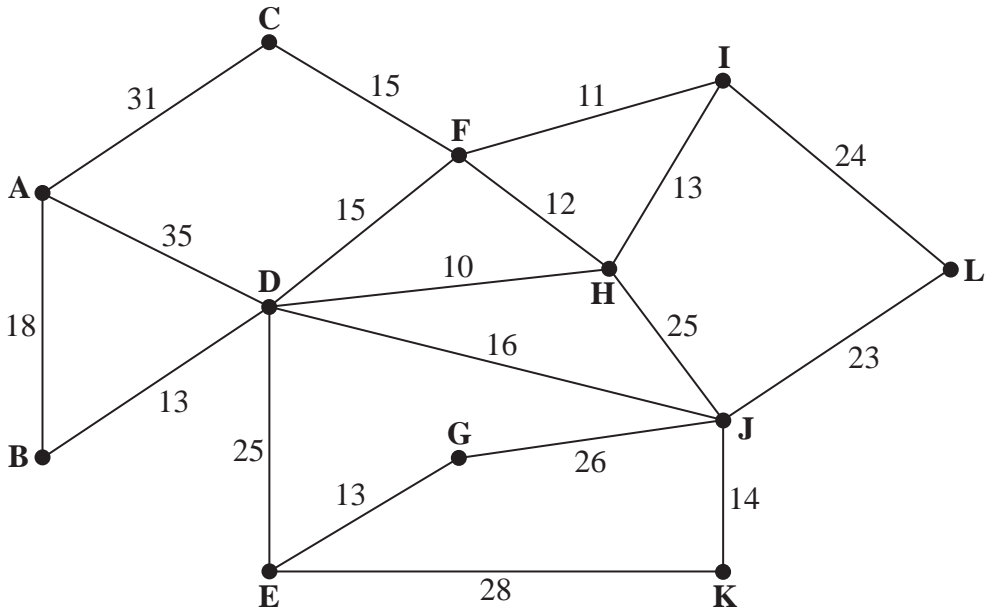

Figure 4

[*The total weight of the network is 367 metres*]

P 4 3 0 1 3 A 0 8 1 6

Leave blank

Question 4 continued

Q4

(Total 8 marks)

Leave blank

5. (a)

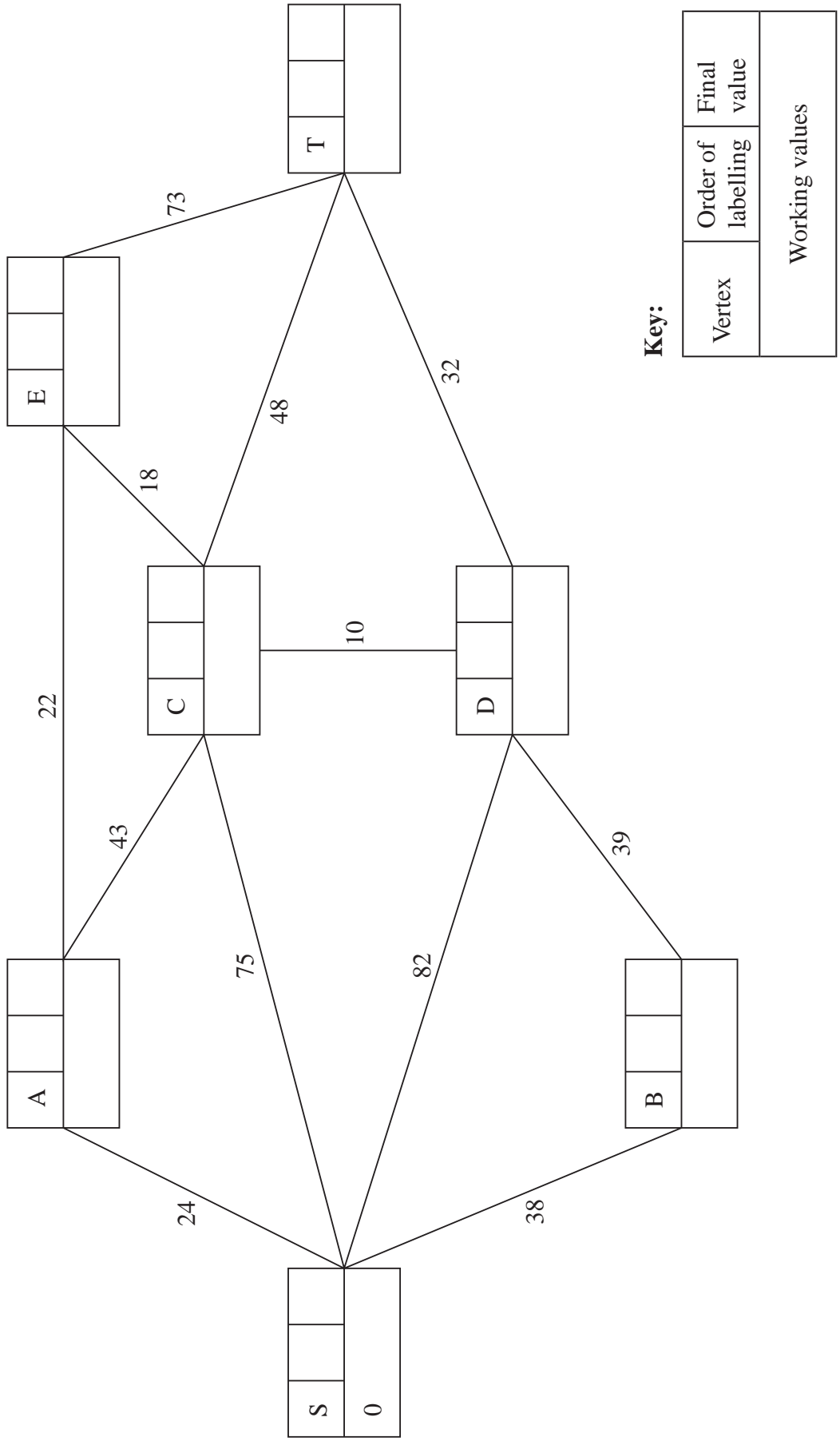

P 4 3 0 1 3 A 0 1 0 1 6

Question 5 continued

Shortest route from S to T: _____

Length of shortest route from S to T: _____

(b)

First shortest route from S to T **excluding arc CE**: _____

Second shortest route from S to T **excluding arc CE**: _____

Length of shortest route from S to T **excluding arc CE**: _____

(Total 9 marks)

Q5

Leave blank

Leave blank

6.

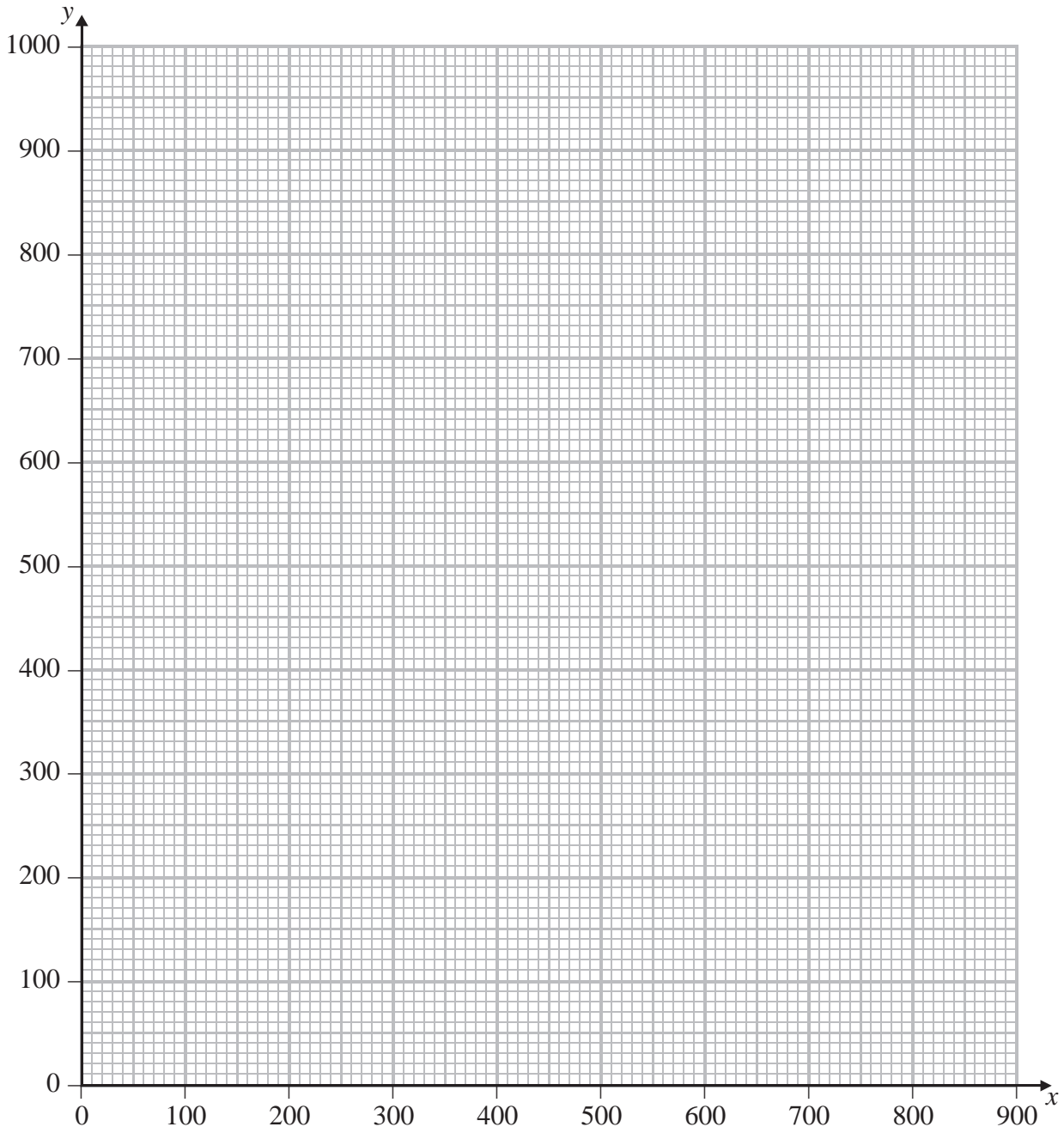

Diagram 1

P 4 3 0 1 3 A 0 1 2 1 6

Leave blank

Question 6 continued

Q6

(Total 12 marks)

Leave blank

7. (a)

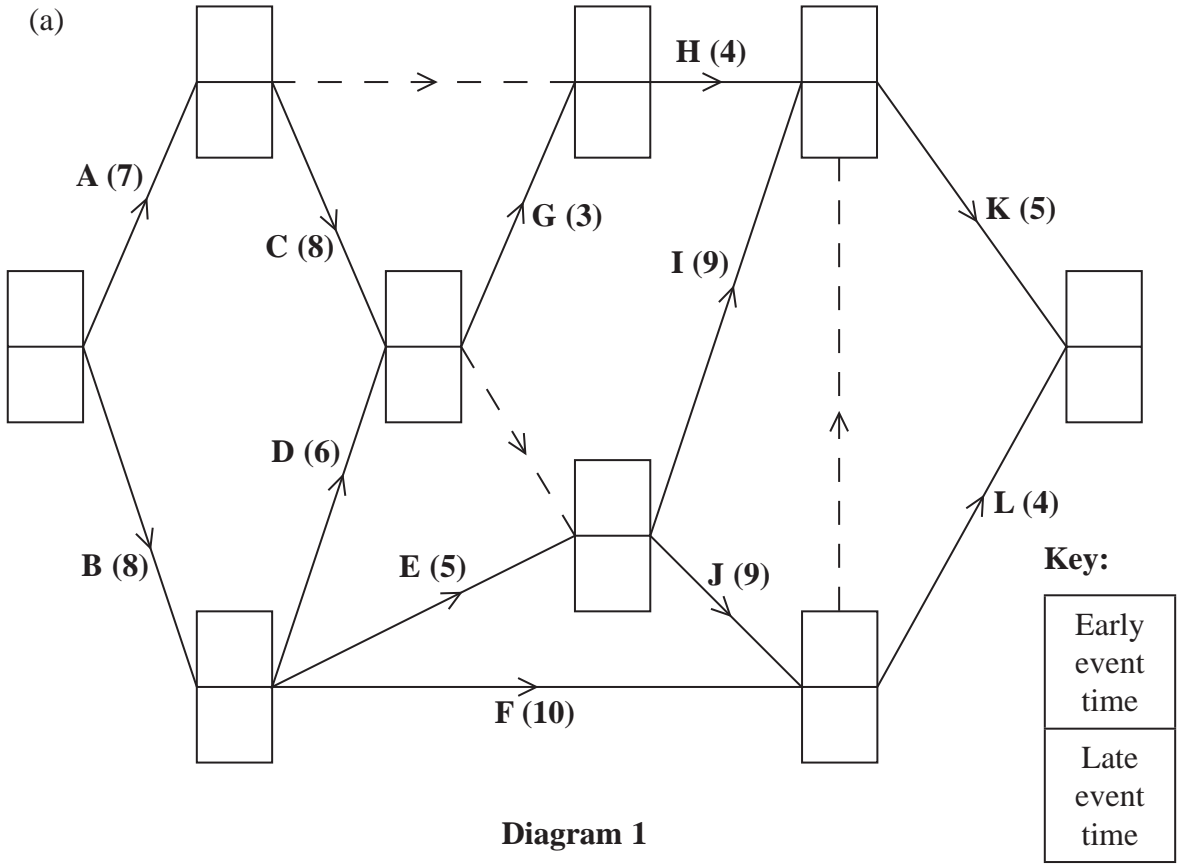

Diagram 1

(b)

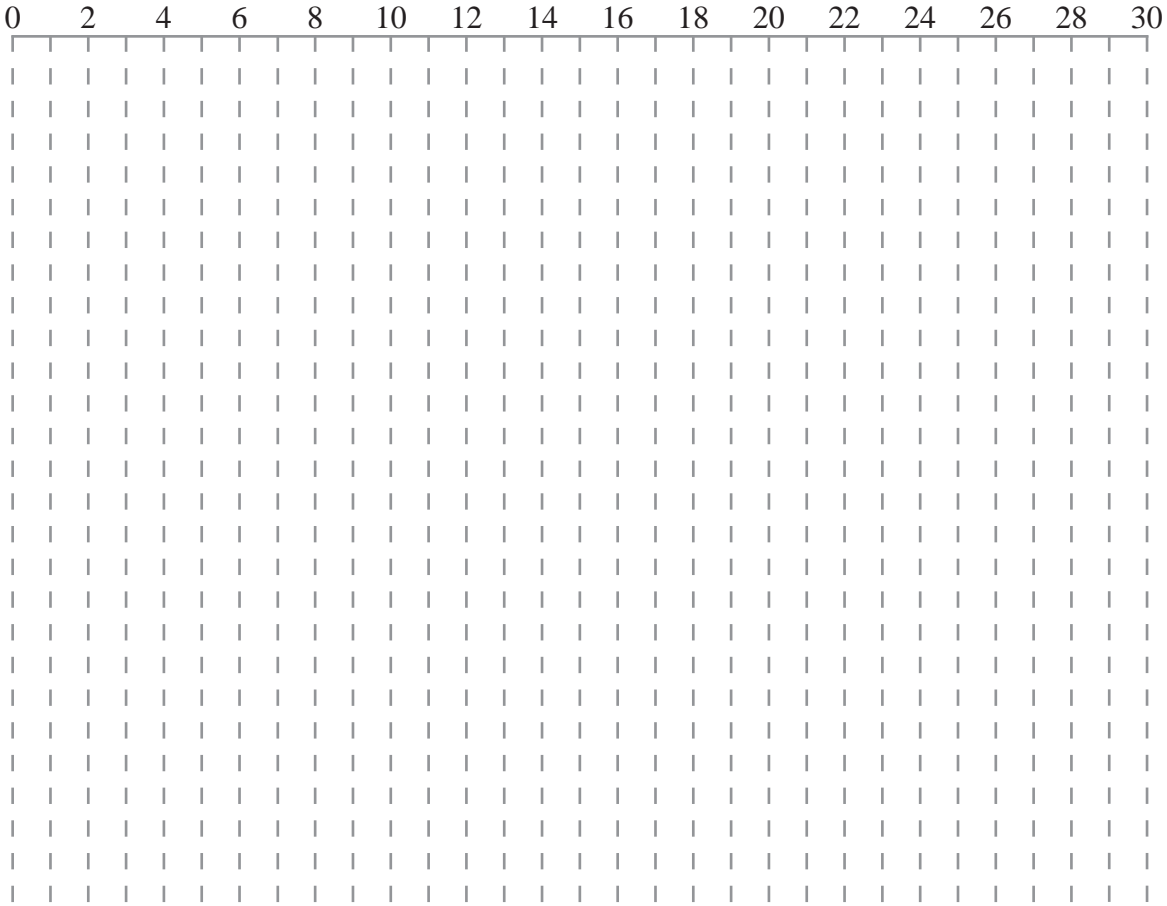

Grid 1

P 4 3 0 1 3 A 0 1 4 1 6

Leave blank

Question 7 continued

(c)

(d)

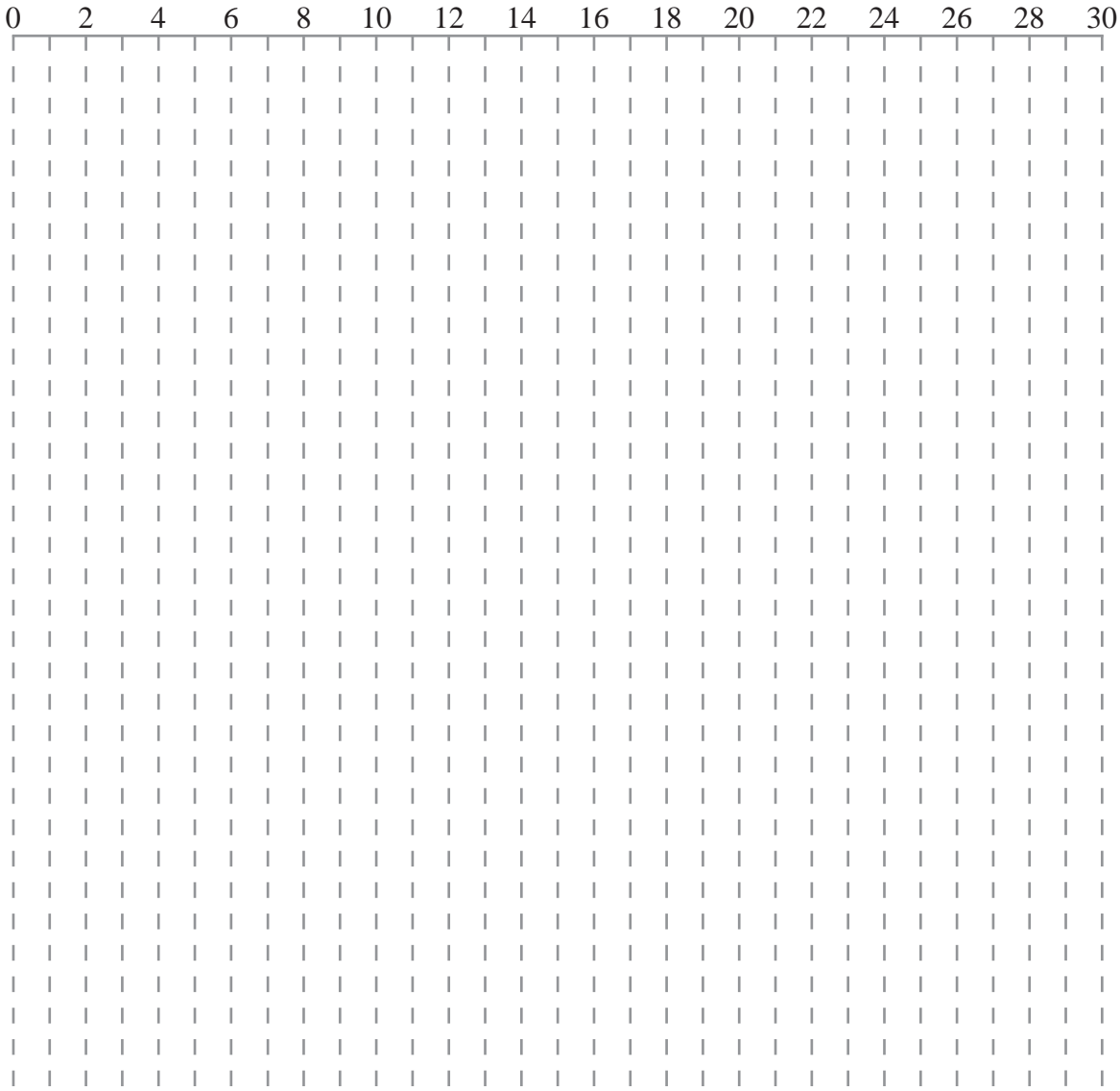

Grid 2

Q7

(Total 14 marks)

Leave blank

8.

Q8

(Total 6 marks)

TOTAL FOR PAPER: 75 MARKS

END