Cambridge International AS & A Level

Cambridge Assessment International Education
Cambridge International Advanced Subsidiary and Advanced Level

GEOGRAPHY **9696/43**

Paper 4 Advanced Human Geography Options **October/November 2019**

INSERT

1 hour 30 minutes

7552014917-I

READ THESE INSTRUCTIONS FIRST

This Insert contains all the resources referred to in the questions.

This document consists of **4** printed pages.

DC (LK/SW) 166683/4
© UCLES 2019

Cambridge Assessment International Education

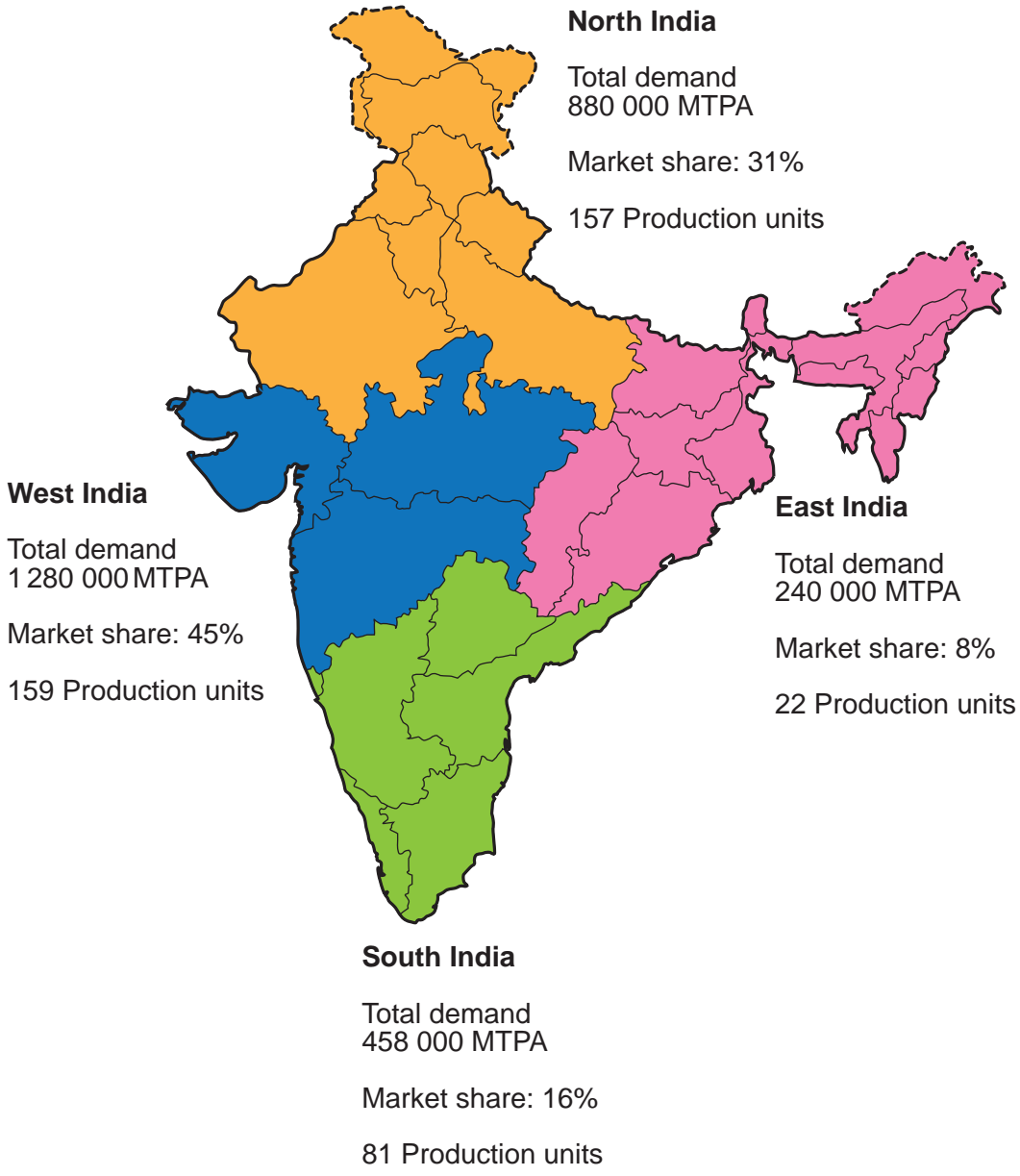

Fig. 1.1 for Question 1

Metal forging* industry in India, an MIC in Asia, 2013–14

* Forging is a manufacturing process which shapes metals using heat and pressure.

Key

MTPA	metric tonnes per annum (year)
Market share	percentage of the market for forged metal products the region has

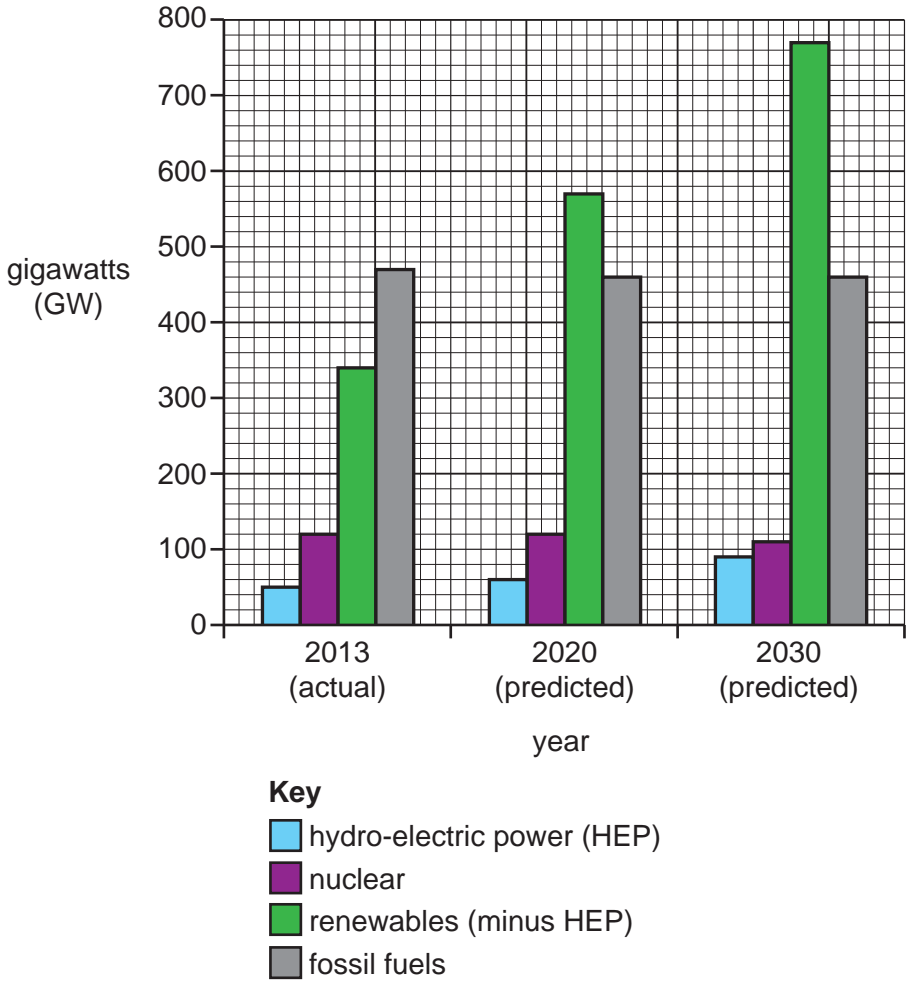

Fig. 4.1 for Question 4

Electricity generating capacity in Europe, by fuel type, 2013 and predicted for 2020 and 2030

The boundaries and names shown, the designations used and the presentation of material on the maps contained in this question paper/insert do not imply official endorsement or acceptance by Cambridge Assessment International Education concerning the legal status of any country, territory, or area or of its authorities, or of the delimitation of its frontiers or boundaries.

Permission to reproduce items where third-party owned material protected by copyright is included has been sought and cleared where possible. Every reasonable effort has been made by the publisher (UCLES) to trace copyright holders, but if any items requiring clearance have unwittingly been included, the publisher will be pleased to make amends at the earliest possible opportunity.

To avoid the issue of disclosure of answer-related information to candidates, all copyright acknowledgements are reproduced online in the Cambridge Assessment International Education Copyright Acknowledgements Booklet. This is produced for each series of examinations and is freely available to download at www.cambridgeinternational.org after the live examination series.

Cambridge Assessment International Education is part of the Cambridge Assessment Group. Cambridge Assessment is the brand name of the University of Cambridge Local Examinations Syndicate (UCLES), which itself is a department of the University of Cambridge.

© UCLES 2019

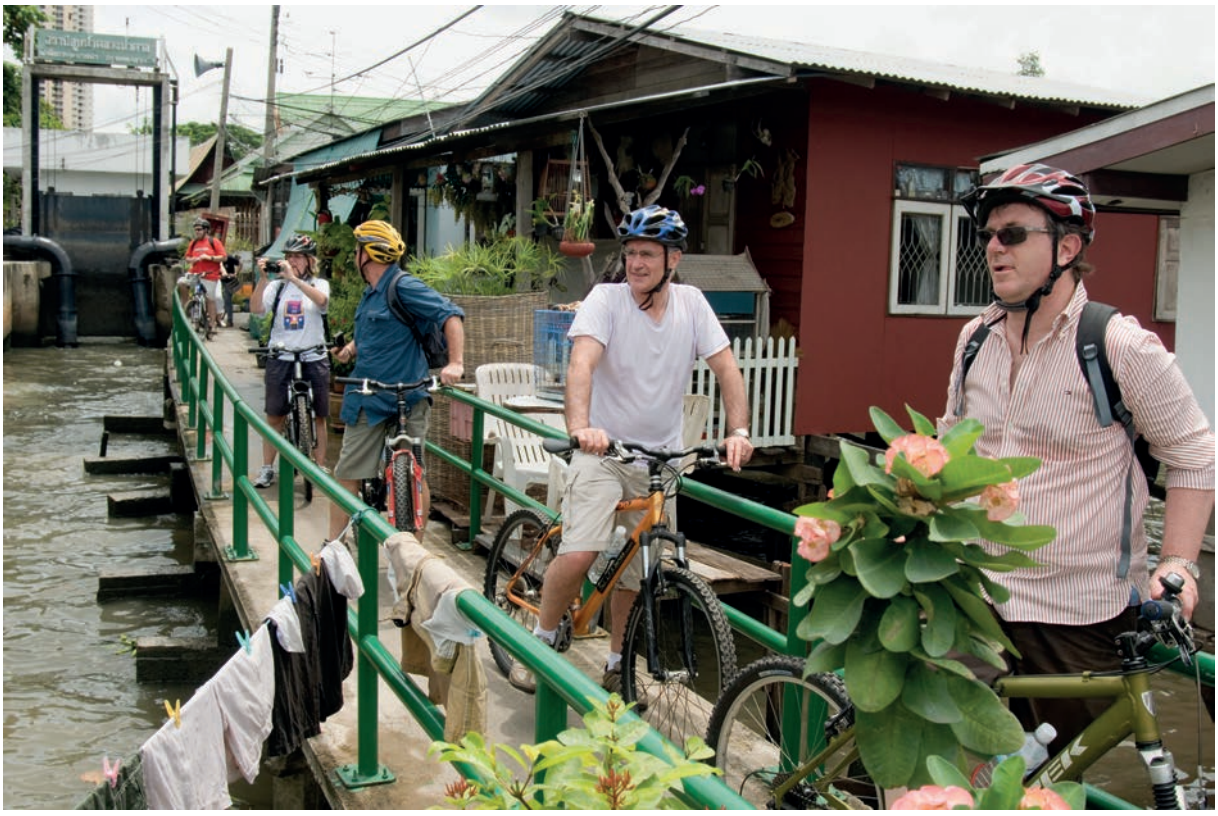

Fig. 7.1 for Question 7

Tourists on bicycles in a residential area of Bangkok, Thailand, an MIC in Asia

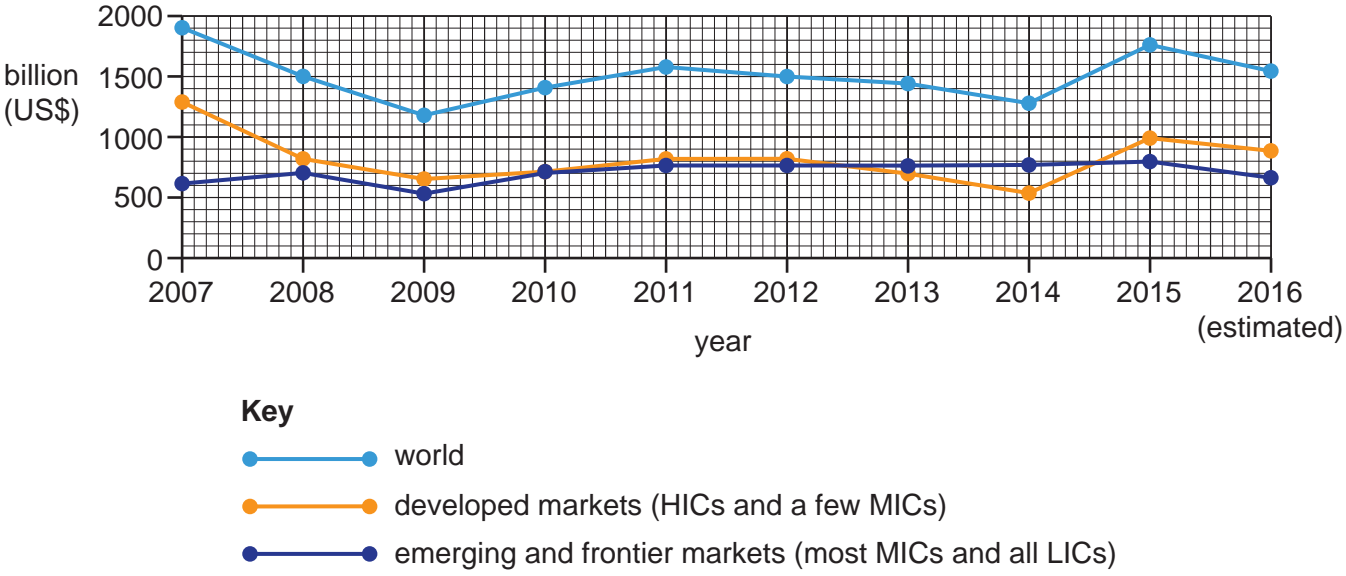

Fig. 10.1 for Question 10

Foreign direct investment (FDI), 2007–16