Q1. How many isomers have the molecular formula C_5H_{12}?

A 2 ☐

B 3 ☐

C 4 ☐

D 5 ☐

(Total 1 mark)

Q2. How many structural isomers have the molecular formula C_4H_9Br?

A 2 ☐

B 3 ☐

C 4 ☐

D 5 ☐

(Total 1 mark)

Q3. How many secondary amines have the molecular formula $C_4H_{11}N$?

A 2 ☐

B 3 ☐

C 4 ☐

D 5 ☐

(Total 1 mark)

PhysicsAndMathsTutor.com

Q4. Which one of the following can exhibit both geometrical and optical isomerism?

A $(CH_3)_2C{=}CHCH(CH_3)CH_2CH_3$

B $CH_3CH_2CH{=}CHCH(CH_3)CH_2CH_3$

C $(CH_3)_2C{=}C(CH_2CH_3)_2$

D $CH_3CH_2CH(CH_3)CH(CH_3)C{=}CH_2$

(Total 1 mark)

Q5. How many different alkenes are formed when 2-bromo-3-methylbutane reacts with ethanolic potassium hydroxide?

A 2

B 3

C 4

D 5

(Total 1 mark)

Q6.

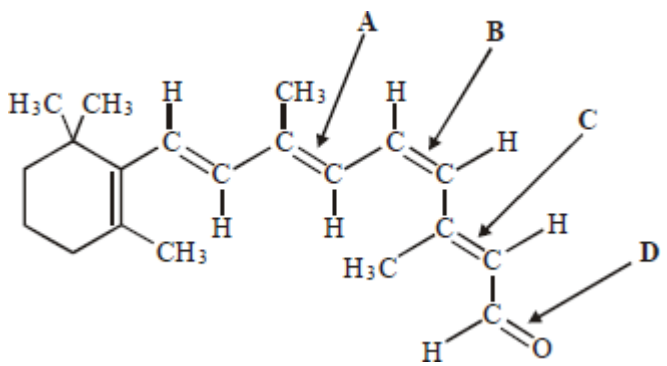

The compound *cis*-retinal is shown below.

Which one of the labelled bonds leads to the prefix in the name?

(Total 1 mark)

PhysicsAndMathsTutor.com

Q7. Which one of the following is a pair of functional group isomers?

A $CH_3COOCH_2CH_3$ and $CH_3CH_2COOCH_3$

B $(CH_3)_2CHCH(CH_3)_2$ and $(CH_3)_3CCH_2CH_3$

C $CH_3CH_2OCH_3$ and $(CH_3)_2CHOH$

D $ClCH_2CH_2CH{=}CH_2$ and $CH_3CH{=}CHCH_2Cl$

(Total 1 mark)

Q8. Propanone can be reduced to form an alcohol. A functional group isomer of the alcohol formed is

A $CH_3CH_2CH_2OH$

B CH_3CH_2CHO

C $CH_3OCH_2CH_3$

D CH_3COCH_3

(Total 1 mark)

PhysicsAndMathsTutor.com

Q9.

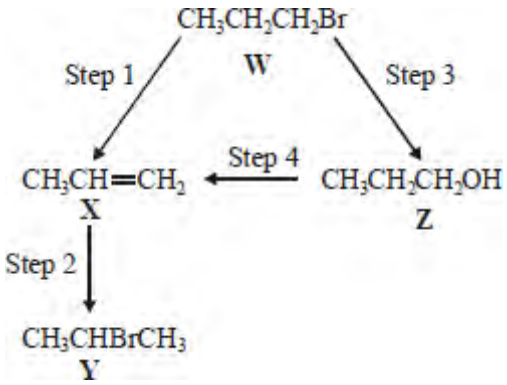

For this question refer to the reaction scheme below.

Which one of the following statements is **not** correct?

A **W** and **Y** are structural isomers.

B **Z** is a primary alcohol.

C **Y** gives two peaks in its proton n.m.r. spectrum.

C **X** has geometrical isomers.

(Total 1 mark)

PhysicsAndMathsTutor.com

Q10.

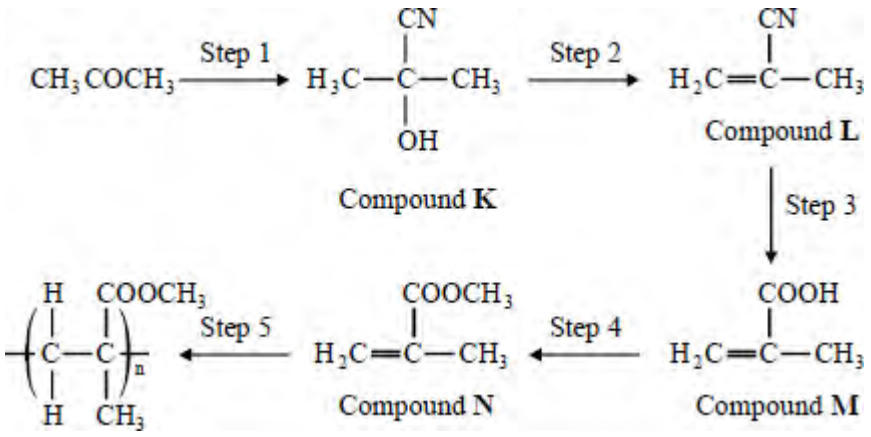

This question concerns the preparation of the plastic poly(methyl 2-methylpropenoate) (*Perspex*), starting from propanone.

Which one of the following is **not** a structural isomer of Compound **M**?

A 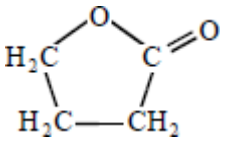

B 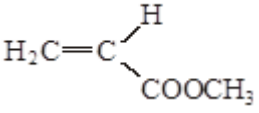

C 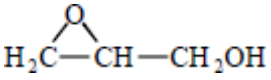

D 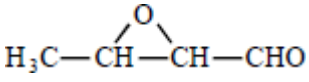

(Total 1 mark)

PhysicsAndMathsTutor.com

Q11.

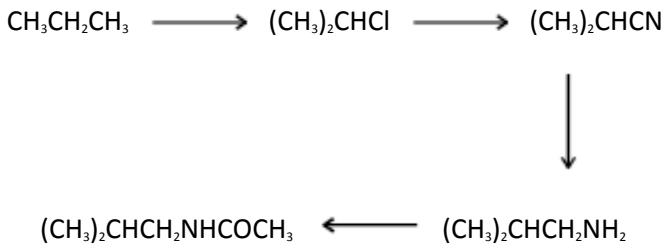

Which one of the following types of reaction mechanism is **not** involved in the above sequence?

A free-radical substitution

B nucleophilic substitution

C elimination

D nucleophilic addition-elimination

(Total 1 mark)

PhysicsAndMathsTutor.com

Q12.

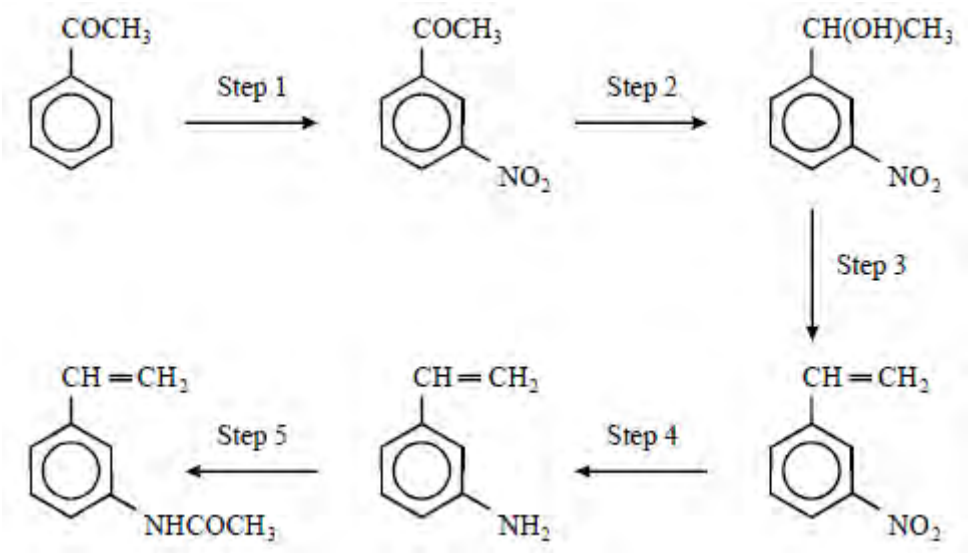

Refer to the following reaction sequence:

Which one of the following types of reaction mechanism is **not** involved in the above sequence?

A electrophilic addition

B electrophilic substitution

C addition–elimination

D elimination

(Total 1 mark)

Q13.

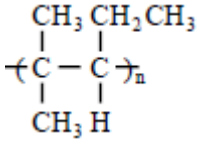

The correct name for the alkene monomer which forms the polymer shown below is

A 2-methyl-3-ethylpropene

B 2-methylpent-2-ene

C 2-methylpent-3-ene

D 4-methylpent-2-ene

(Total 1 mark)

PhysicsAndMathsTutor.com

Q14. The number of structural isomers of $C_3H_2Cl_6$ is

A 2

B 3

C 4

D 5

(Total 1 mark)

Q15. Which one of the following mechanisms is **not** involved in the reaction sequence below?

$CH_3CH_3 \rightarrow CH_3CH_2Cl \rightarrow CH_3CH_2OH \rightarrow CH_2{=}CH_2 \rightarrow CH_3CH_2Br$

A electrophilic addition

B electrophilic substitution

C nucleophilic substitution

D free-radical substitution

(Total 1 mark)

Q16. The correct systematic name for 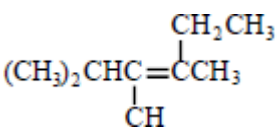 is

A 2-ethyl-3,4-dimethylpent-2-ene

B 4-ethyl-2,3-dimethylpent-3-ene

C 2,3,4-trirnethylhex-3-ene

D 3,4,5-trimethylhex-3-ene

(Total 1 mark)

PhysicsAndMathsTutor.com

Q17. The correct systematic name for 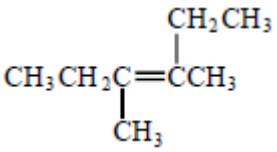 is

A 2,3-diethylbut-2-ene

B 2-ethyl-3-methylpent-2-ene

C 4-ethyl-3-methylpent-3-ene

D 3,4-dimethylhex-3-ene

(Total 1 mark)

Q18. How many structural isomers, which are aldehydes, have the molecular formula $C_5H_{10}O$?

A 2

B 3

C 4

D 5

(Total 1 mark)

PhysicsAndMathsTutor.com

Q19. In which of the following is a curly arrow used incorrectly?

A

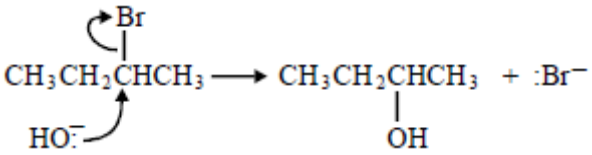

B

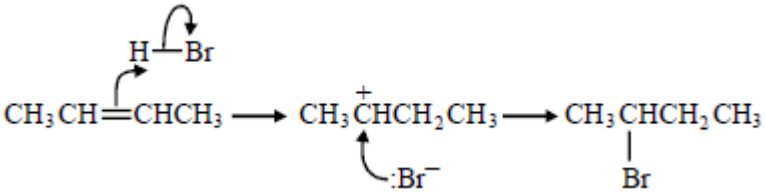

C

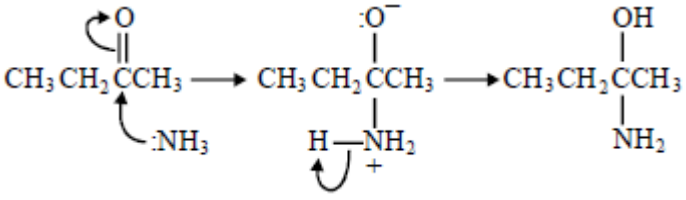

D

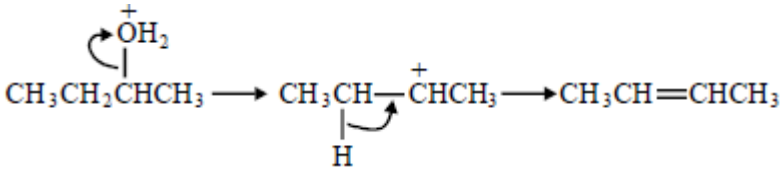

(Total 1 mark)

Q20. Which one of the following is the correct name for 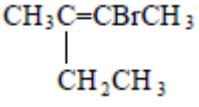 ?

A 2-bromo-3-methylpent-2-ene

B 2-bromo-3-ethylbut-2-ene

C 3-bromo-2-ethylbut-2-ene

D 4-bromo-3-methylpent-3-ene

(Total 1 mark)

PhysicsAndMathsTutor.com

Q21. Which one of the following can react both by nucleophilic addition and by nucleophilic substitution?

A 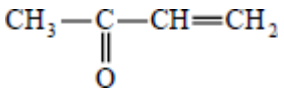

B 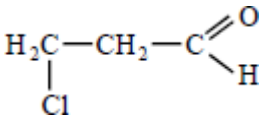

C 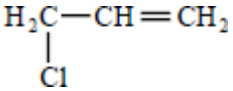

D 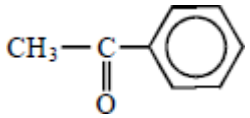

(Total 1 mark)

Q22. The structural formula of ethyl 2-methylpropanoate is

A 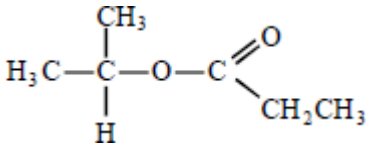

B 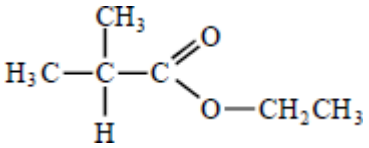

C 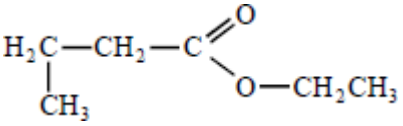

D 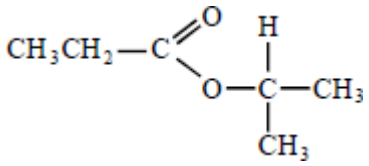

(Total 1 mark)

PhysicsAndMathsTutor.com

Q23. How many structural isomers, which are esters, have the molecular formula $C_4H_8O_2$?

A 2

B 3

C 4

D 5

(Total 1 mark)

Q24. In which one of the following are the curly arrows **not** used correctly?

A

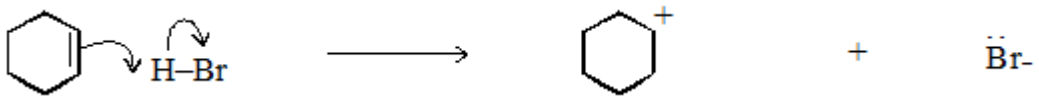

B

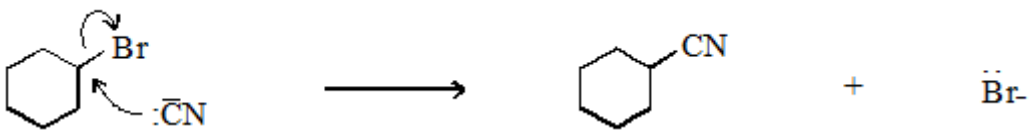

C

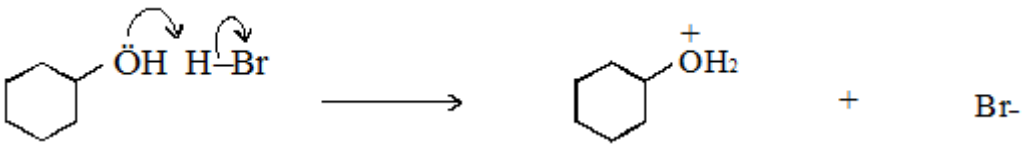

D

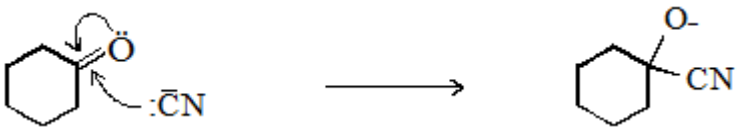

(Total 1 mark)

PhysicsAndMathsTutor.com

Q25. CH_2O is the empirical formula of

A methanol

B methyl methanoate

C ethane-1,2-diol

D butanal

(Total 1 mark)

Q26.

Summarised directions for recording responses to multiple completion questions			
A (i), (ii) and (iii) only	**B** (i) and (iii) only	**C** (ii) and (iv) only	**D** (iv) alone

Isomers of the ester $HCOOCH_2CH_2CH_3$, include

(i) ethyl ethanoate

(ii) methyl propanoate

(iii) butanoic acid

(iv) butyl methanoate

(Total 1 mark)

Q27. The number of structural isomers of molecular formula C_4H_9Br is

A 5

B 4

C 3

D 2

(Total 1 mark)

PhysicsAndMathsTutor.com