OCR
Oxford Cambridge and RSA

GCSE Physics B (Twenty First Century Science)

J259/02 Depth in physics (Foundation Tier)

Question Set 12

1 Sarah investigates what happens when light shines on different coloured cards.

(a)

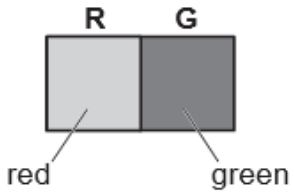

Fig. 1.1

She places two coloured square cards next to each other, as shown in **Fig. 1.1**.

Card **R** is red and card **G** is green.

Sarah shines **green** light on both cards.

Fig. 1.2 shows the observed colour of the cards.

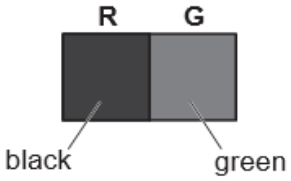

Fig. 1.2

(i) Complete the following sentences about the observation in **Fig. 1.2**.

Use words from the list.

You may use each word once, more than once, or not at all.

absorbs **refracts** **scatters** **transmits**

Card **R** looks black because it ..... the green light.

Card **G** looks green because it ..... the green light. **[2]**

(ii) What colour light can Sarah shine on the red and green cards to make them both appear **black**?

Put a ring around the correct colour.

blue **green** **red** **white** **[1]**

(b) Sarah is now investigating the refraction of light.

A narrow beam of green light is incident on a plastic block.

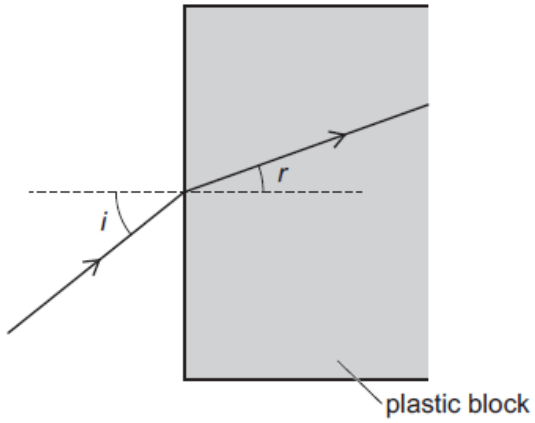

Fig. 1.3

She measures the angle of incidence, *i*, and the angle of refraction, *r*, as shown in **Fig. 1.3**.

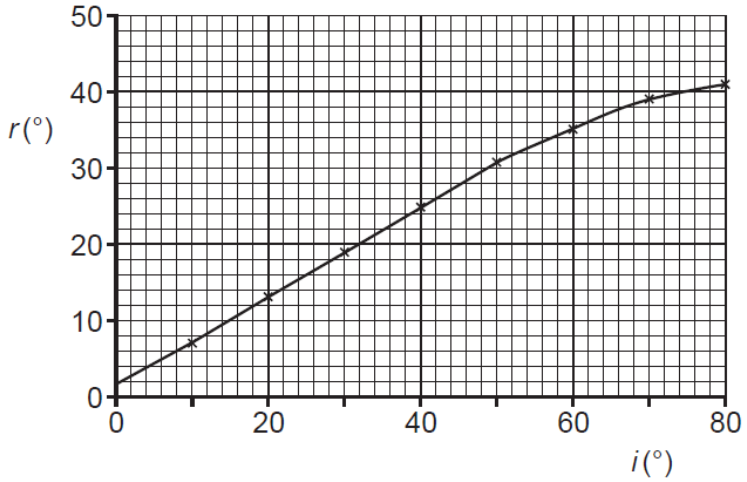

Fig. 1.4

Sarah then draws a graph of angle of refraction, *r*, against angle of incidence, *i*, as shown in **Fig. 1.4**.

Sarah makes the following hypothesis.

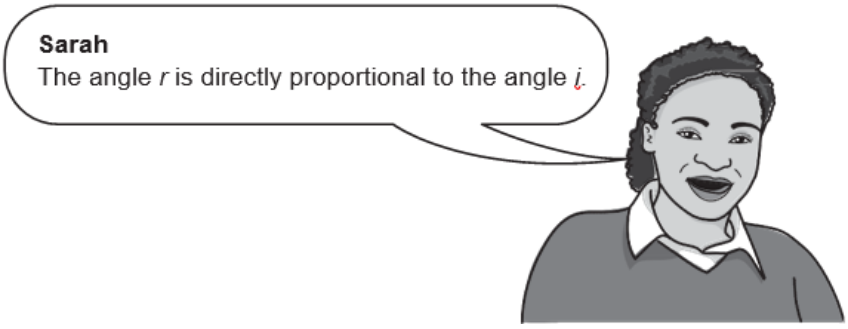

Use **Fig. 1.4** to explain if Sarah is correct.

[2]

(c) Green light has wavelength 5.6×10^{-7} m and frequency 5.4×10^{14} Hz.

Calculate the **wave speed** of the green light.

Use the equation: wave speed = frequency × wavelength

Give your answer in standard form and to **2** significant figures.

Wave speed = ... m/s **[3]**

Total Marks for Question Set 12: 8

OCR
Oxford Cambridge and RSA

Copyright Information

OCR is committed to seeking permission to reproduce all third-party content that it uses in its assessment materials. OCR has attempted to identify and contact all copyright holders whose work is used in this paper. To avoid the issue of disclosure of answer-related information to candidates, all copyright acknowledgements are reproduced in the OCR Copyright Acknowledgements Booklet. This is produced for each series of examinations and is freely available to download from our public website (www.ocr.org.uk) after the live examination series.

If OCR has unwittingly failed to correctly acknowledge or clear any third-party content in this assessment material, OCR will be happy to correct its mistake at the earliest possible opportunity.

For queries or further information please contact The OCR Copyright Team, The Triangle Building, Shaftesbury Road, Cambridge CB2 8EA.

OCR is part of the Cambridge Assessment Group; Cambridge Assessment is the brand name of University of Cambridge Local Examinations Syndicate (UCLES), which is itself a department of the University of Cambridge