OCR
Oxford Cambridge and RSA

GCSE Physics B (Twenty First Century Science)

J259/02 Depth in physics (Foundation Tier)

Question Set 20

1 Nina does an experiment to show the refraction of a ray of white light through a glass block.

(a)

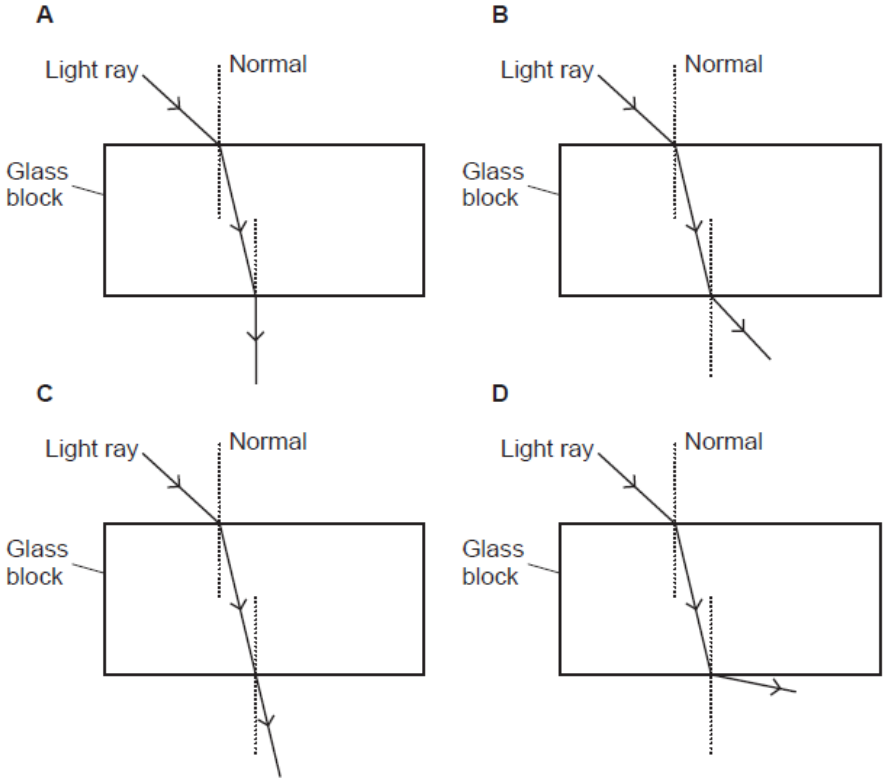

Which diagram, **A**, **B**, **C** or **D**, shows the correct path of the ray of white light through the glass block?

Tick (✓) **one** box.

- **A** ☐
- **B** ☑
- **C** ☐
- **D** ☐

[1]

(b)

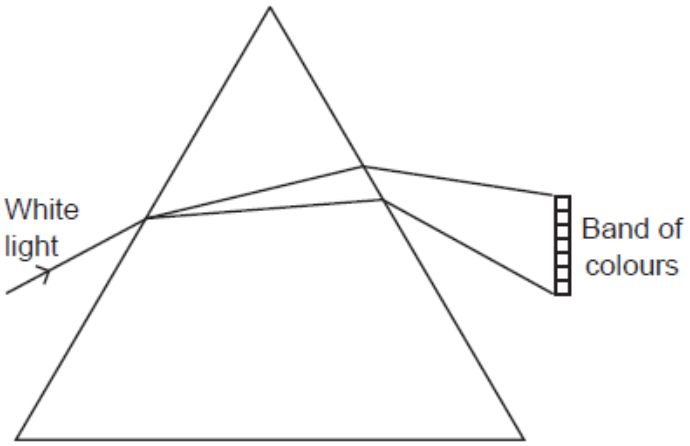

Nina then shines the ray of white light through a triangular prism, and observes that the white light spreads out into a band of colours, as shown in **Fig. 1.1**.

What is the correct scientific name for the **band** of colours?

Put a ring around the correct answer.

Dispersion **Rainbow** **Reflection** **Spectrum** **[1]**

(c) When white light passes through the prism, the different colours of white light refract by different amounts, which forms the band of colours shown in **Fig. 1.1.**

(i) Which colour of white light refracts the most?

Tick (✓) **one** box.

- Red ☐
- Green ☐
- Violet ☑
- Yellow ☐

[1]

(ii) Which colour of white light refracts the least?

Tick (✓) **one** box.

- Red ☑
- Green ☐
- Violet ☐
- Yellow ☐

[1]

(iii) Why do the different colours of white light refract by different amounts in **Fig. 1.1**? **[1]**

Different colours have different wavelengths and thus different speeds.

OCR
Oxford Cambridge and RSA

Copyright Information

OCR is committed to seeking permission to reproduce all third-party content that it uses in its assessment materials. OCR has attempted to identify and contact all copyright holders whose work is used in this paper. To avoid the issue of disclosure of answer-related information to candidates, all copyright acknowledgements are reproduced in the OCR Copyright Acknowledgements Booklet. This is produced for each series of examinations and is freely available to download from our public website (www.ocr.org.uk) after the live examination series.

If OCR has unwittingly failed to correctly acknowledge or clear any third-party content in this assessment material, OCR will be happy to correct its mistake at the earliest possible opportunity.

For queries or further information please contact The OCR Copyright Team, The Triangle Building, Shaftesbury Road, Cambridge CB2 8EA.

OCR is part of the Cambridge Assessment Group; Cambridge Assessment is the brand name of University of Cambridge Local Examinations Syndicate (UCLES), which is itself a department of the University of Cambridge