2021 ASSESSMENT MATERIALS

GCSE
PHYSICS

Physics Test 6: Space Physics (Higher)

Total number of marks: 36

Permission to reproduce all copyright material has been applied for. In some cases, efforts to contact copyright-holders may have been unsuccessful and AQA will be happy to rectify any omissions of acknowledgements. If you have any queries please contact the Copyright Team.

Copyright © 2021 AQA and its licensors. All rights reserved

0 5 . 1 The light from distant galaxies shows red-shift.

Complete the sentence.

[1 mark]

The term red-shift describes the observed increase

in the _____ of the light from a distant galaxy.

0 5 . 2 The Big Bang theory is one model used to explain the origin of the universe.

How does the Big Bang theory describe the universe when it began?

[1 mark]

Figure 9 shows data scientists have calculated from measurements of red-shift.

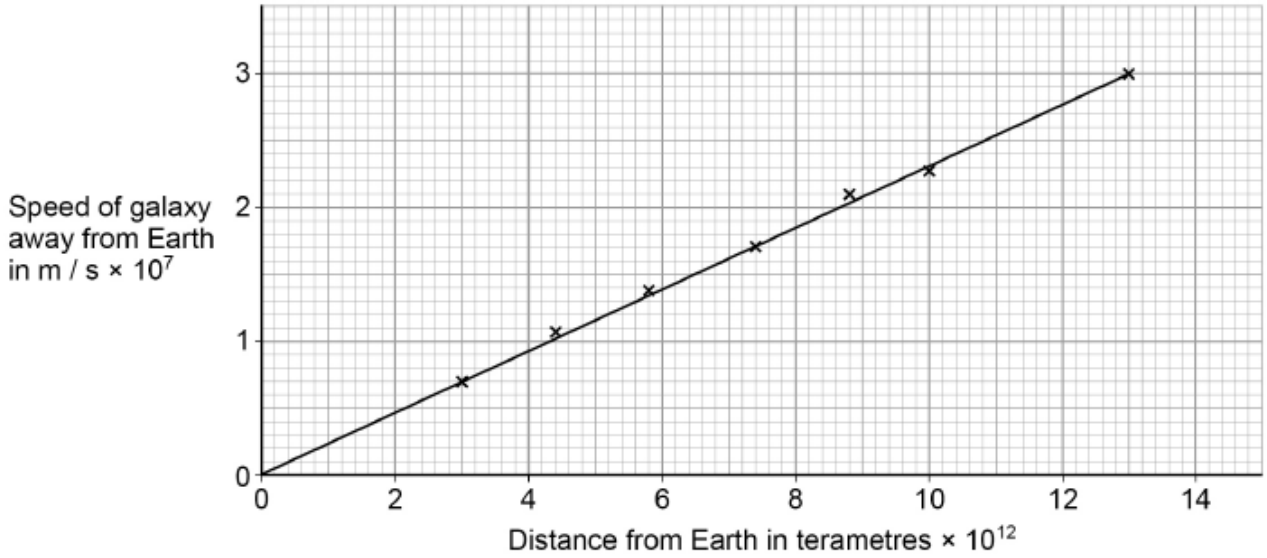

Figure 9

0 5 . 3 Describe the relationship between the speed of a galaxy and the distance the galaxy is from the Earth.

[1 mark]

0 5 . 4 Which of the following is the same as 6×10^{12} terametres?

[1 mark]

Tick (✓) **one** box.

6×10^{15} m ☐

6×10^{18} m ☐

6×10^{21} m ☐

6×10^{24} m ☐

0 5 . 5 Explain how the data in **Figure 9** supports the suggestion that the universe began from a very small region.

[2 marks]

0 5 . 6 The Big Bang theory suggested that gravity would slow the rate at which galaxies move away from the Earth.

New observations suggest that distant galaxies are moving away from the Earth at an increasingly fast rate.

What do the new observations suggest is happening to the universe?

[1 mark]

0 5 . 7 New observations and data that do not fit existing theories should undergo peer review.

Give **one** reason why peer review is an important process.

[1 mark]

0 5 . 8 The Andromeda galaxy is moving towards the Earth.

Describe how the wavelength and frequency of the light from Andromeda seem to have changed when viewed from the Earth.

[2 marks]

0 2 . 1 Complete the sentences.

[2 marks]

The Sun is a stable star. This is because the forces pulling inwards caused by

_____ are in equilibrium with the forces pushing outwards caused

by the energy released by nuclear _____.

0 2 . 4 Some stars are much more massive than the Sun.

Describe the life cycle of stars much more massive than the Sun, including the formation of new elements.

[6 marks]

0 2 . 5 Stars emit radiation with a range of wavelengths.

Which property of a star does the range of wavelengths depend on?

[1 mark]

Tick (✓) **one** box.

Density ☐

Mass ☐

Temperature ☐

Volume ☐

0 8 A satellite is in a circular orbit around the Earth.

Figure 14 shows the velocity of the satellite at two different positions in the orbit.

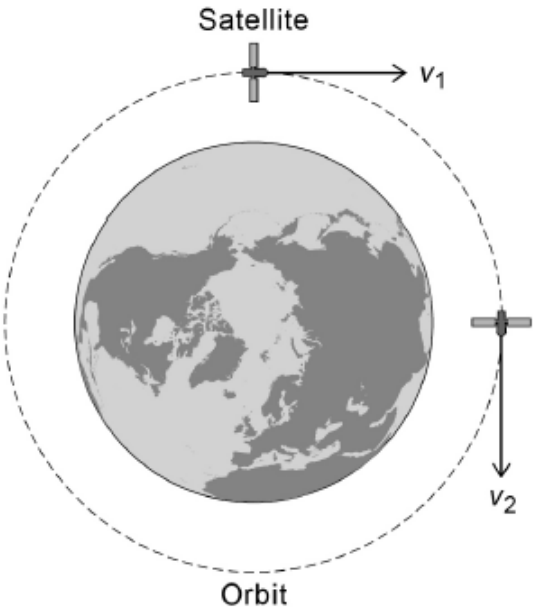

Figure 14

0 8 . 1 Explain why the velocity of the satellite changes as it orbits the Earth.

[3 marks]

0 8 . 2

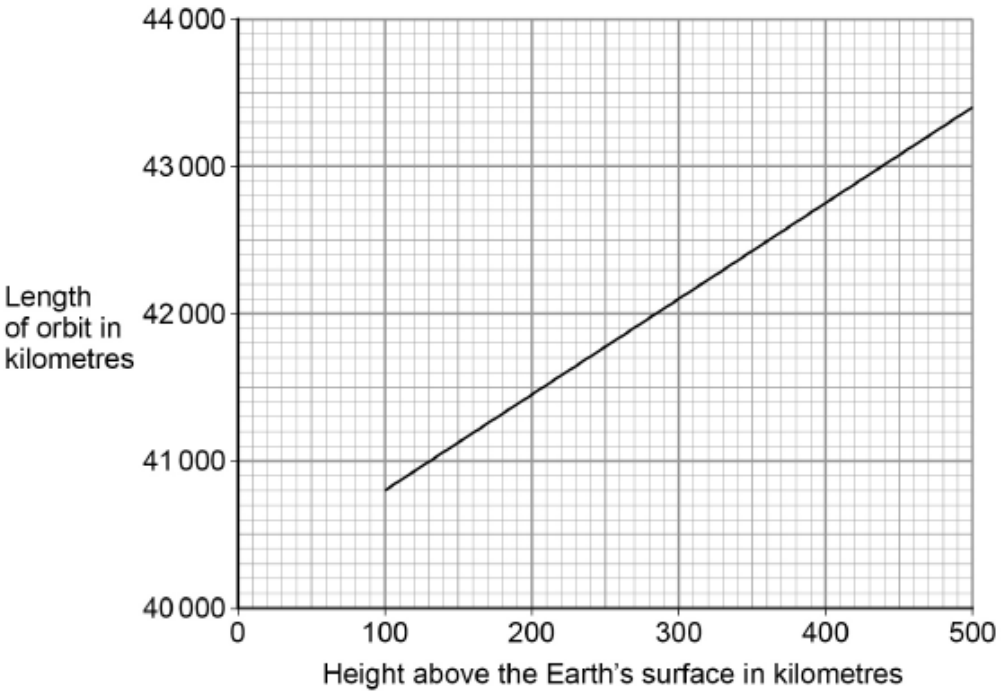

Figure 15

Figure 15 shows how the length of a satellite orbit depends on the height of the satellite above the Earth's surface.

A satellite orbits 300 km above the Earth's surface at a speed of 7.73 km/s.

Calculate how many complete orbits of the Earth the satellite will make in 24 hours.

[5 marks]

Number of complete orbits = _____

In 1772, an astronomer called J Bode developed an equation to predict the orbital radii of the planets around the Sun.

Table 3 shows Bode's predicted orbital radii and the actual orbital radii for the planets that were known in 1772.

Table 3

Planet	**Predicted orbital radius in millions of kilometres**	**Actual orbital radius in millions of kilometres**
Mercury	60	58
Venus	105	108
Earth	150	150
Mars	240	228
Jupiter	780	778
Saturn	1500	1430

0 8 . 3 The predicted data can be considered to be accurate.

Give the reason why.

[1 mark]

0 8 . 4 J Bode used his equation to predict the existence of a planet with an orbital radius of 2940 million kilometres.

The planet Uranus was discovered in 1781.

Uranus has an orbital radius of 2875 million kilometres.

Explain why the discovery of Uranus was important.

[2 marks]

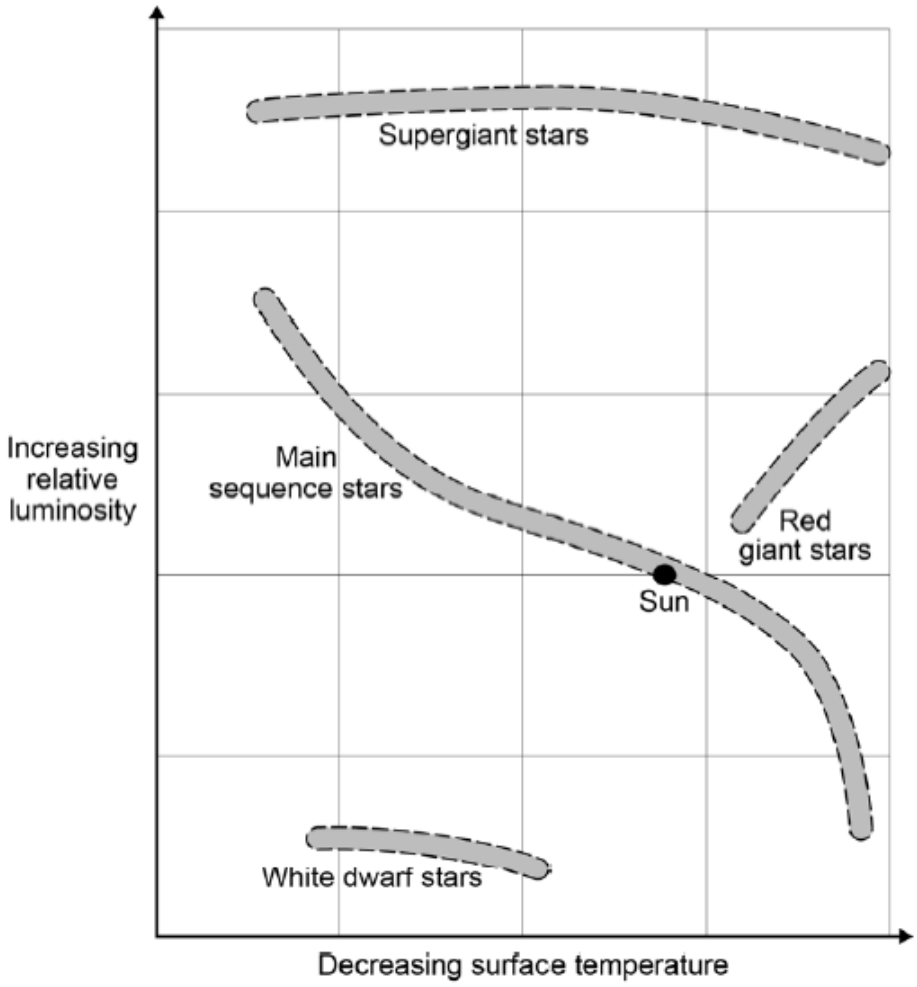

Figure 7

Figure 7 shows four groups of stars.

The surface temperature and relative luminosity determine which group a star is in.

A star with a relative luminosity of 1 emits the same amount of energy every second as the Sun.

0 4 . 7 The Sun is in the group of main sequence stars. These stars are stable.

Explain why a star remains stable.

[2 marks]

0 4 . 8 At different points in their lifecycle stars change from one group to another.

Describe what will happen to the Sun between it leaving the main sequence group and becoming a white dwarf.

Use information from **Figure 7**.

[4 marks]