2021 ASSESSMENT MATERIALS

A-level
PHYSICS

7408 – Waves, Electricity, Fields and their consequences

Total number of marks: 47

Permission to reproduce all copyright material has been applied for. In some cases, efforts to contact copyright-holders may have been unsuccessful and AQA will be happy to rectify any omissions of acknowledgements. If you have any queries please contact the Copyright Team.

Copyright © 2021 AQA and its licensors. All rights reserved.

0 5

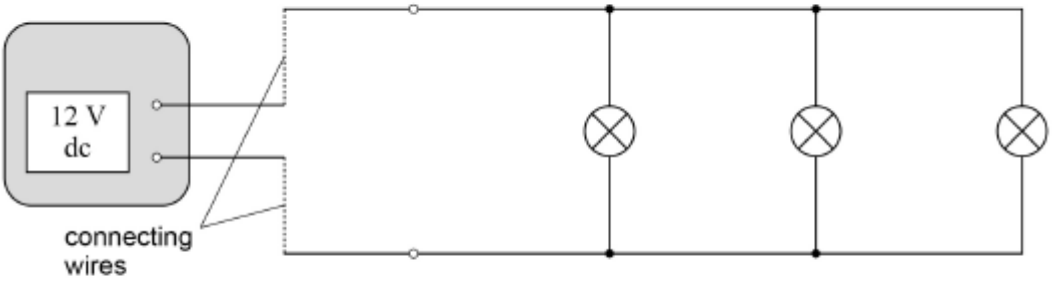

Figure 9

Figure 9 shows some of the apparatus used in a demonstration of electrical power transmission using a dc power supply.

A power supply of emf 12 V and negligible internal resistance is connected to three identical 12 V, 1.5 W lamps in parallel.

0 5 . 1 Show that the resistance of one of the lamps when it is operating at 12 V is about 100 Ω.

[1 mark]

0 5 . 2 Initially the power supply is connected to the lamps using two short copper wires of negligible resistance.

Calculate the current in the power supply.

[2 marks]

current = _____ A

0 4

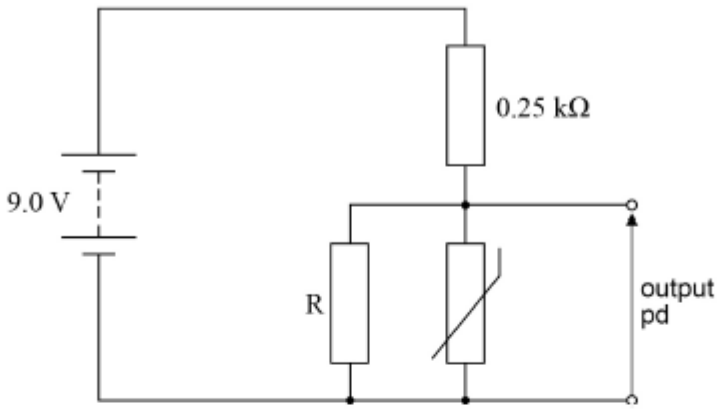

Figure 7

Figure 7 shows a circuit designed by a student to monitor temperature changes.

The supply has negligible internal resistance and the thermistor has a resistance of 750 Ω at room temperature. The student wants the output potential difference (pd) at room temperature to be 5.0 V

0 4 . 1 The 0.25 kΩ resistor is made of 50 turns of wire that is wound around a non-conducting cylinder of diameter 8.0 mm

Resistivity of the wire = 4.2×10^{-7} Ω m

Determine the area of cross-section of the wire that has been used for the resistor.

[3 marks]

area of cross-section = _____ m^2

0 4 . 2 The student selects a resistor rated at 0.36 W for the 0.25 kΩ resistor in **Figure 7**.

Determine whether this resistor is suitable.

[2 marks]

0 4 . 3 Determine the value of R that the student should select.

Give your answer to an appropriate number of significant figures.

[5 marks]

value of R = _____ Ω

0 3 . 1 Explain how a stationary wave is produced when a stretched string is plucked.

[3 marks]

0 3 . 2 The vibrating length of one of the strings of a violin is 0.33 m
When the tension in the string is 25 N, the string vibrates with a first-harmonic frequency of 370 Hz

Show that the mass of a 1.0 m length of the string is about 4×10^{-4} kg

[2 marks]

0 3 . 3 Determine the speed at which waves travel along the string in question **03.2** when it vibrates with a first-harmonic frequency of 370 Hz

[1 mark]

speed of waves = _____ $m\ s^{-1}$

0 3 . 4

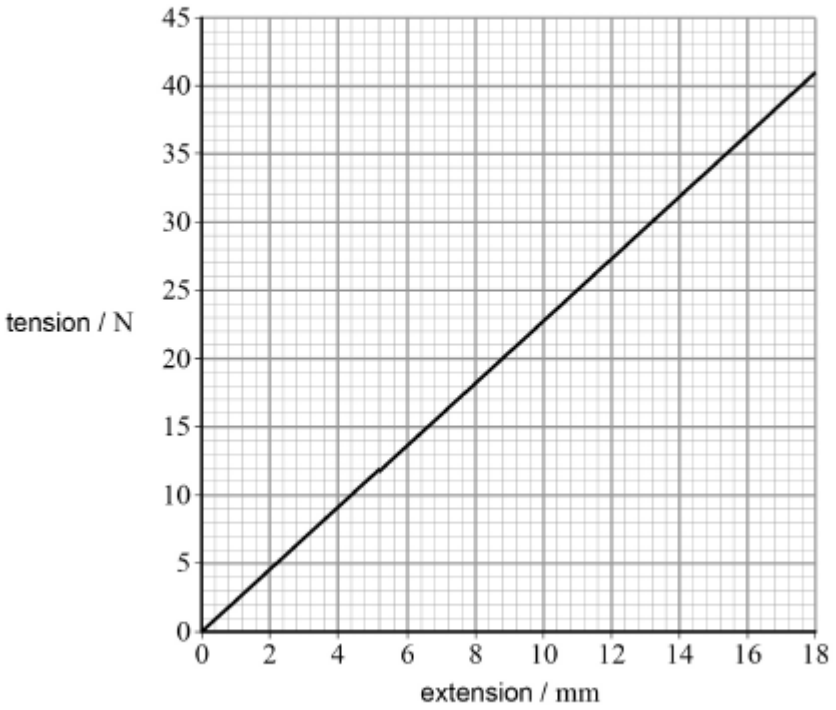

Figure 6

Figure 6 shows how the tension in the string in question **03.2** varies with the extension of the string.

The string with its initial tension of 25 N is vibrating at a frequency of 370 Hz
The diameter of the circular peg is 7.02 mm

Determine the higher frequency that is produced when the string is stretched by rotating the tuning peg through an angle of 75°

Assume that there is no change in the diameter of the string.

[4 marks]

frequency = _____ Hz

0 3 . 1 Define gravitational potential at a point.

[1 mark]

0 3 . 2

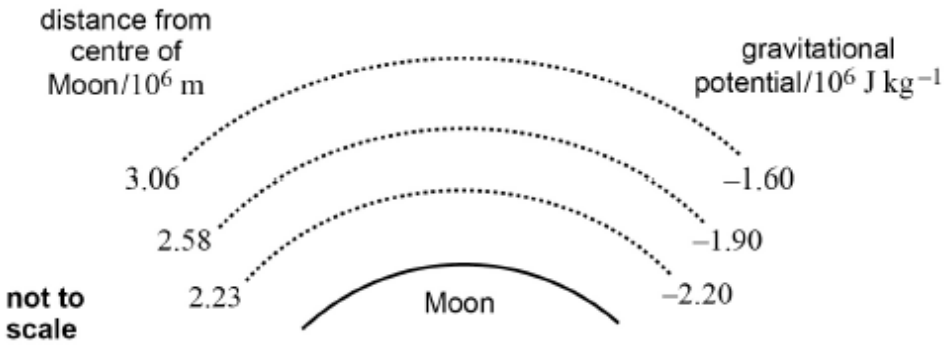

Figure 2

Figure 2 shows the positions of equipotential surfaces at different distances from the centre of the Moon.

Explain how the equipotential surfaces in **Figure 2** show that the gravitational field is **not** uniform.

[1 mark]

0 4

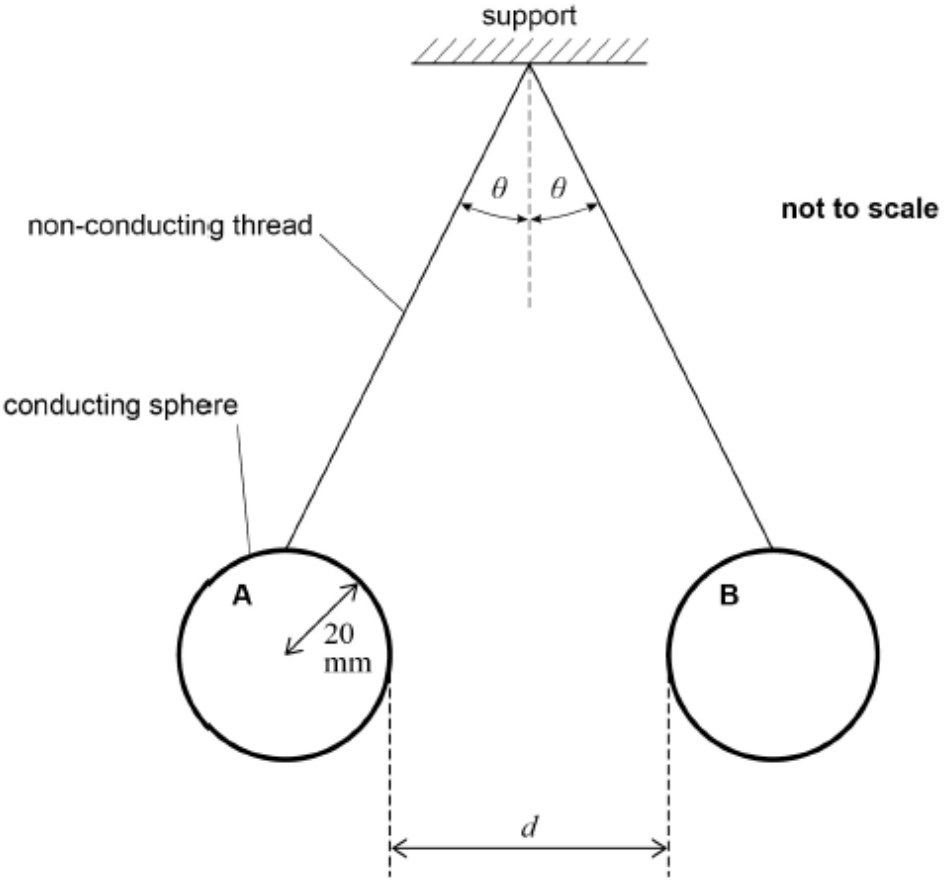

Figure 3

Figure 3 shows an arrangement used to investigate the repulsive forces between two identical charged conducting spheres.
The spheres are suspended by non-conducting thread.

Each sphere has a mass of 3.2×10^{-3} kg and a radius of 20 mm.
The distance d is 40 mm.

The capacitance of a sphere of radius r is $4\pi\varepsilon_0 r$.

Each sphere is charged by connecting it briefly to the positive terminal of a high-voltage supply, the other terminal of which is at 0 V.
After this has been done the charge on each sphere is 52 nC.

0 4 . 1 Calculate the potential of one of the spheres.

[3 marks]

potential = _____ V

0 4 . 2 The charged spheres in **Figure 3** are at equilibrium.

Draw labelled arrows on **Figure 3** to show the forces on sphere **B**.

[2 marks]

0 4 . 3 Suggest a solution to **one** problem involved in the measurement of d in **Figure 3**.

[2 marks]

0 4 . 4 Show that the magnitude of the electrostatic force on each sphere is about 4×10^{-3} N.

[3 marks]

0 3

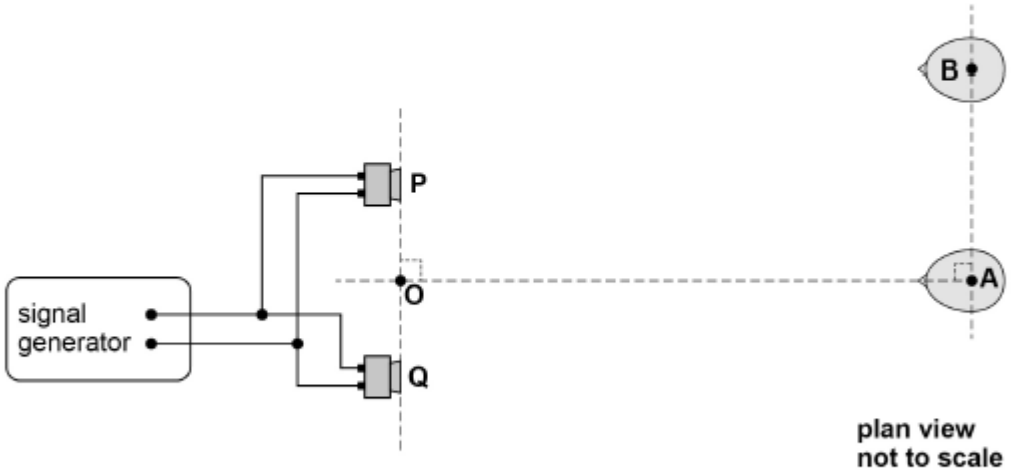

Figure 3

A student investigates the interference of sound waves using two loudspeakers, P and Q, connected to a signal generator (oscillator). Each loudspeaker acts as a point source of sound.

Figure 3 shows the arrangement.

Point O is the midpoint between P and Q.

0 3 . 1 Explain why the two loudspeakers are coherent sources of sound waves.

[2 marks]

0 3 . 2 The student faces the two loudspeakers at point A. Point A is at equal distances from P and Q.
He then moves to point B, at right angles to the line OA, still facing the two loudspeakers.
As his head moves from A to B the amplitude of the sound wave he hears decreases and then increases. The amplitude starts to decrease again as he moves beyond B.

Explain why the variation in amplitude occurs as he moves from A to B.

[3 marks]

2 3

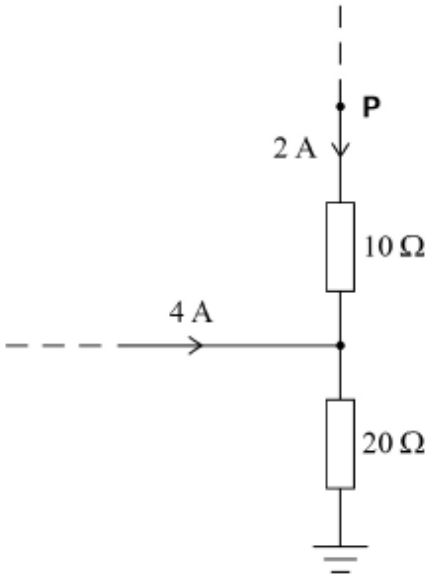

The diagram shows part of a circuit and the currents in the circuit.

What is the potential difference between point **P** and earth?

[1 mark]

A 60 V

B 100 V

C 120 V

D 140 V

1 8 Stationary waves are set up on a rope of length 1.0 m fixed at both ends.

Which statement is **not** correct?

[1 mark]

A The first harmonic has a wavelength of 2.0 m.

B The midpoint of the rope is always stationary for even-numbered harmonics.

C A harmonic of wavelength 0.4 m can be set up on the rope.

D There are five nodes on the rope for the fifth harmonic.

1 4

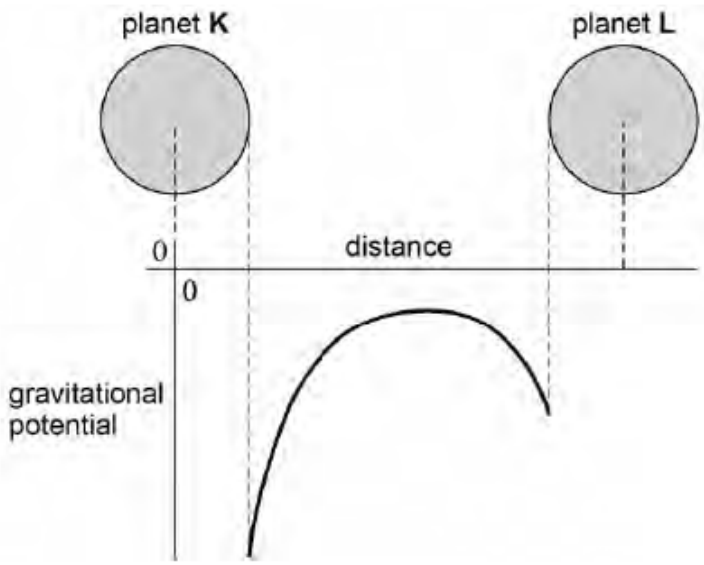

The graph shows how the gravitational potential varies with distance between two planets, **K** and **L**, that have the same radius.

Which statement is correct?

[1 mark]

A The mass of **L** is greater than the mass of **K**. ⬭

B The gravitational field strength at the surface of **L** is greater than that at the surface of **K**. ⬭

C The escape velocity from planet **L** is greater than that from planet **K**. ⬭

D More work must be done to move a mass of 1 kg from the surface of **K** to a distant point, than 1 kg from the surface of **L**. ⬭

1 5

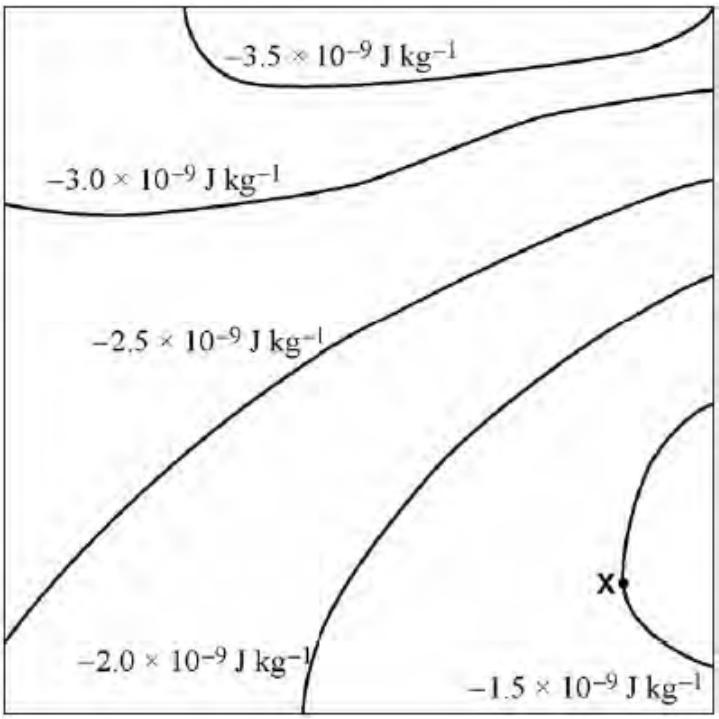

The diagram shows equipotential lines near a group of asteroids.

Which arrow shows the direction of the gravitational field at **X**?

[1 mark]

A ↑

B ↓

C ←

D →

1 9 An uncharged capacitor is connected to a power supply which supplies a constant current of 10 μA.

After 100 ms, the potential difference across the capacitor is 5.0 kV.

What is the capacitance of the capacitor?

[1 mark]

A 2.0×10^{-10} F

B 4.0×10^{-10} F

C 2.5×10^{9} F

D 5.0×10^{9} F

2 0 When a parallel-plate capacitor is connected across a battery, the energy stored in the capacitor is W.

The battery remains connected as the distance between the capacitor plates is halved.

What is the energy now stored in the capacitor?

[1 mark]

A $0.5W$ ⬭

B W ⬭

C $2W$ ⬭

D $4W$ ⬭

2 0 A $1.0\ \mu F$ capacitor is charged for $20\ s$ using a constant current of $10\ \mu A$.

What is the energy transferred to the capacitor?

[1 mark]

A $5.0 \times 10^{-3}\ J$ ⬭

B $1.0 \times 10^{-2}\ J$ ⬭

C $2.0 \times 10^{-2}\ J$ ⬭

D $4.0 \times 10^{-2}\ J$ ⬭