OCR
Oxford Cambridge and RSA

GCSE (9 – 1) Mathematics

J560/04 Paper 4 (Higher Tier)

Question Set 2

1. **(a)** Anne, Barry and Colin share a prize in the ratio 3 : 4 : 5.
Colin gives $\frac{1}{3}$ of his share to a charity.

What fraction of the whole prize does Colin give to the charity?

(a) ..... **[3]**

(b) Delia, Edwin and Freya share some money in the ratio 5 : 7 : 8.
Freya's share is £1600.

How much money did they share?

(b) £ ..... **[2]**

2

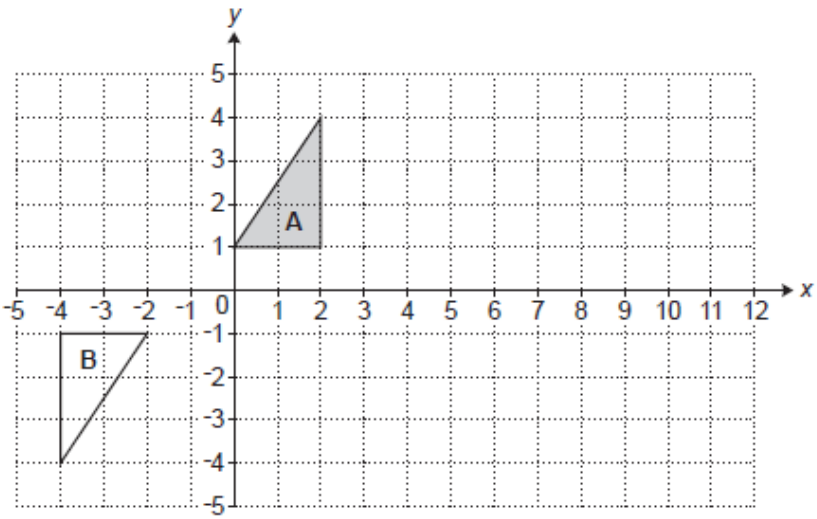

(a) Triangle **A** and triangle **B** are drawn on the coordinate grid.

(a) Describe fully the **single** transformation that maps triangle **A** onto triangle **B**.

.....

..... **[3]**

(b) Describe fully the **single** transformation that is equivalent to:

- a reflection in the line $x = 3$, followed by
- a translation by $\begin{pmatrix} 4 \\ 0 \end{pmatrix}$.

You may use the grid above to help you.

.....

..... **[3]**

3

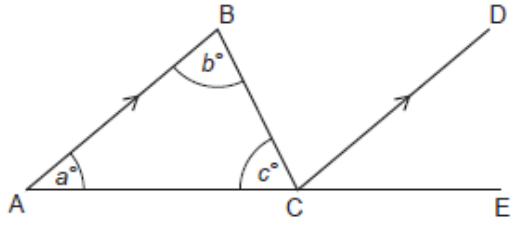

(a) The diagram shows triangle ABC.
CD is parallel to AB.
A, C and E lie in a straight line.
Angles of size $a°$, $b°$ and $c°$ are shown.

Not to scale

(a) Insert $a°$, $b°$ or $c°$ to make this statement true.
Give a reason for your answer.

Angle DCE = ... because .....

..... **[2]**

(b) Use the diagram and the answer to part **(a)** to show that the angles of a triangle add up to 180°.
Give a reason for each statement you make. **[3]**

4 The area of a rectangle is 56 m^2, correct to the nearest m^2.
The length of the rectangle is 9.2 m, correct to the nearest 0.1 m.

Calculate the smallest possible width of the rectangle.

..... m **[4]**

5 **(a)** Here are the first four terms of a sequence.

$^{-}1 \quad 4 \quad 9 \quad 14$

Write an expression for the nth term of this sequence.

(a) ..... **[2]**

(b) The nth term of another sequence is given by

$$an^2 + bn$$

The third term is 9 and the sixth term is 126.

Find the value of a and the value of b.

(b) $a =$ .....

$b =$ ..... **[5]**

6

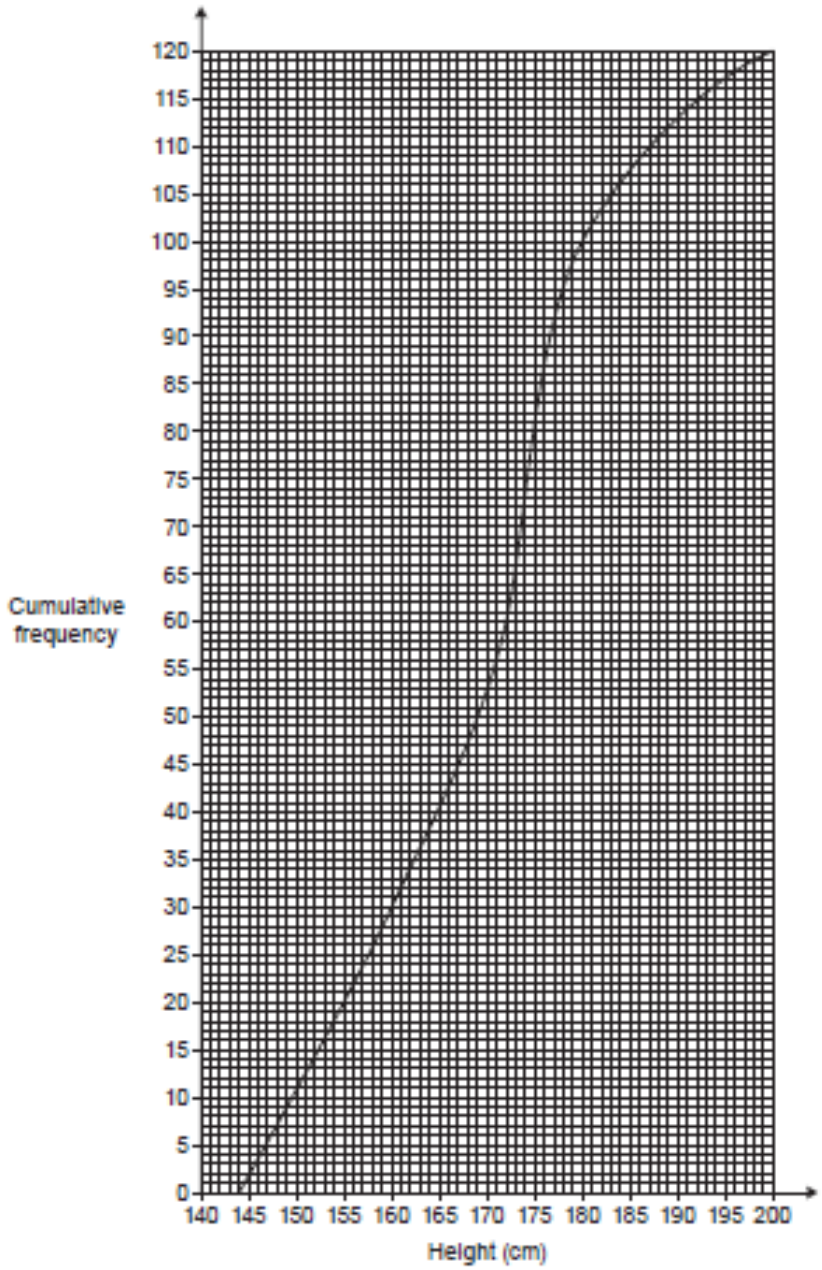

(a) The cumulative frequency graph shows the distribution of the heights of members of a rowing club.

(i)

(i) Find the median.

(a)(i) ..... cm **[1]**

(ii) Find the interquartile range.

(ii) ..... cm **[2]**

(iii) Calculate the percentage of the members who are at least 180 cm tall.

(iii) ..... % **[3]**

(b)

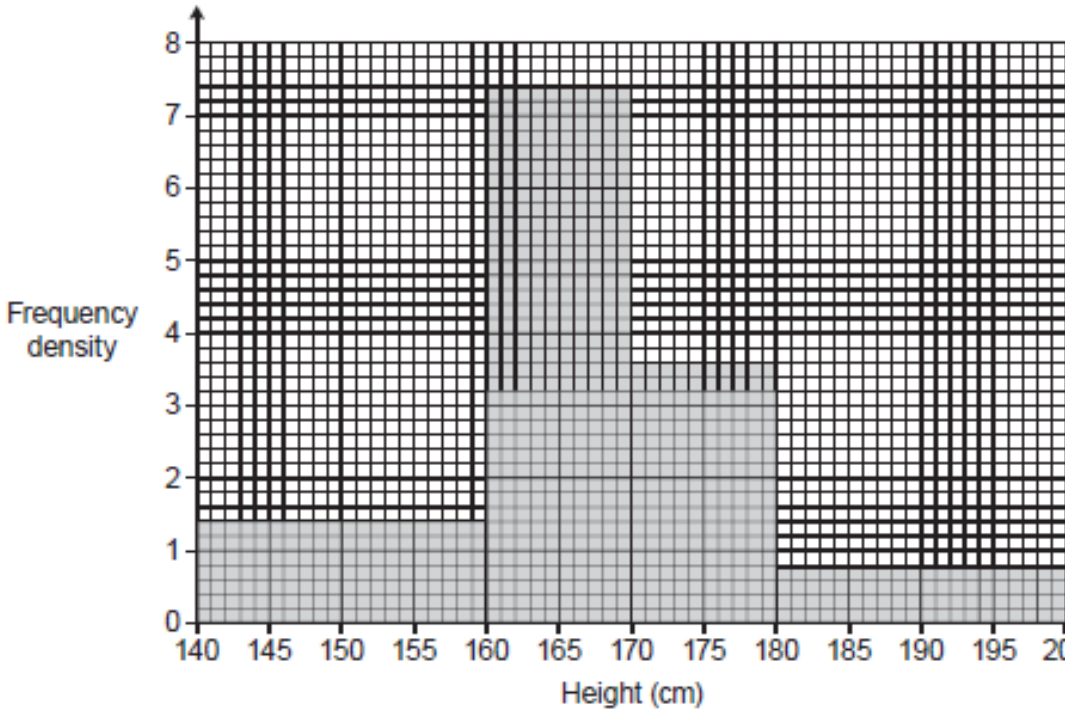

) The histogram summarises the heights of the 153 members of a swimming club.

Which club has the greater median height?
You must show all your working.

.....

7

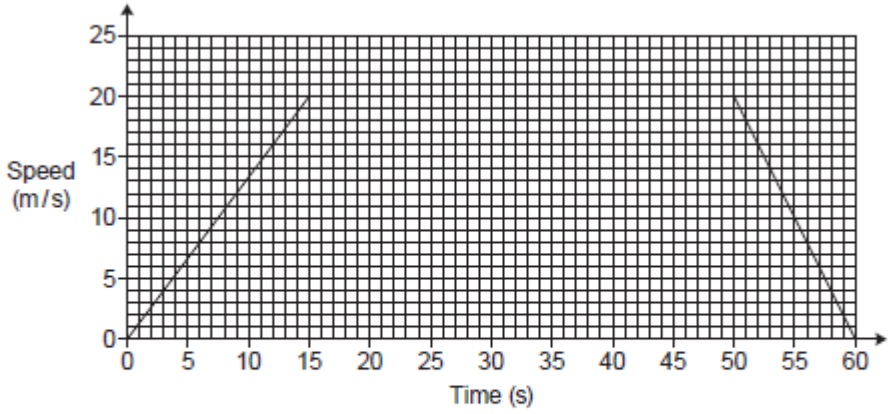

(a) The graph shows the speed of a train during the first 60 seconds of motion.

(a) What is the speed of the train after 9 seconds?

(a) ..... m/s **[1]**

(b) What does the straight line suggest about the speed of the train over the first 15 seconds?

.....

..... **[1]**

(c) Work out the average speed of the train, in m/s, during the 60 seconds.

(c) ..... m/s **[5]**

8 Solve this equation algebraically.
Give your solutions correct to 2 decimal places.

$$3x^2 + 8x - 5 = 0$$

$x =$ ..... or $x =$ ..... **[4]**

Total Marks for Question Set : 49

OCR
Oxford Cambridge and RSA

Copyright Information

OCR is committed to seeking permission to reproduce all third-party content that it uses in its assessment materials. OCR has attempted to identify and contact all copyright holders whose work is used in this paper. To avoid the issue of disclosure of answer-related information to candidates, all copyright acknowledgements are reproduced in the OCR Copyright Acknowledgements Booklet. This is produced for each series of examinations and is freely available to download from our public website (www.ocr.org.uk) after the live examination series.

If OCR has unwittingly failed to correctly acknowledge or clear any third-party content in this assessment material, OCR will be happy to correct its mistake at the earliest possible opportunity.

For queries or further information please contact The OCR Copyright Team, The Triangle Building, Shaftesbury Road, Cambridge CB2 8EA.

OCR is part of the Cambridge Assessment Group; Cambridge Assessment is the brand name of University of Cambridge Local Examinations Syndicate (UCLES), which is itself a department of the University of Cambridge