OCR
Oxford Cambridge and RSA

GCSE Mathematics - Paper 1 (Foundation tier)

J560/01 Paper 1 Mathematics (Foundation tier)

Question Set 3

1 **(a)** Complete this list to show all the factors of 30.

1 2 .... 10 ..... 30 **[2]**

(b) Write down the highest common factor (HCF) of 25 and 30.

(b) ..... **[1]**

2

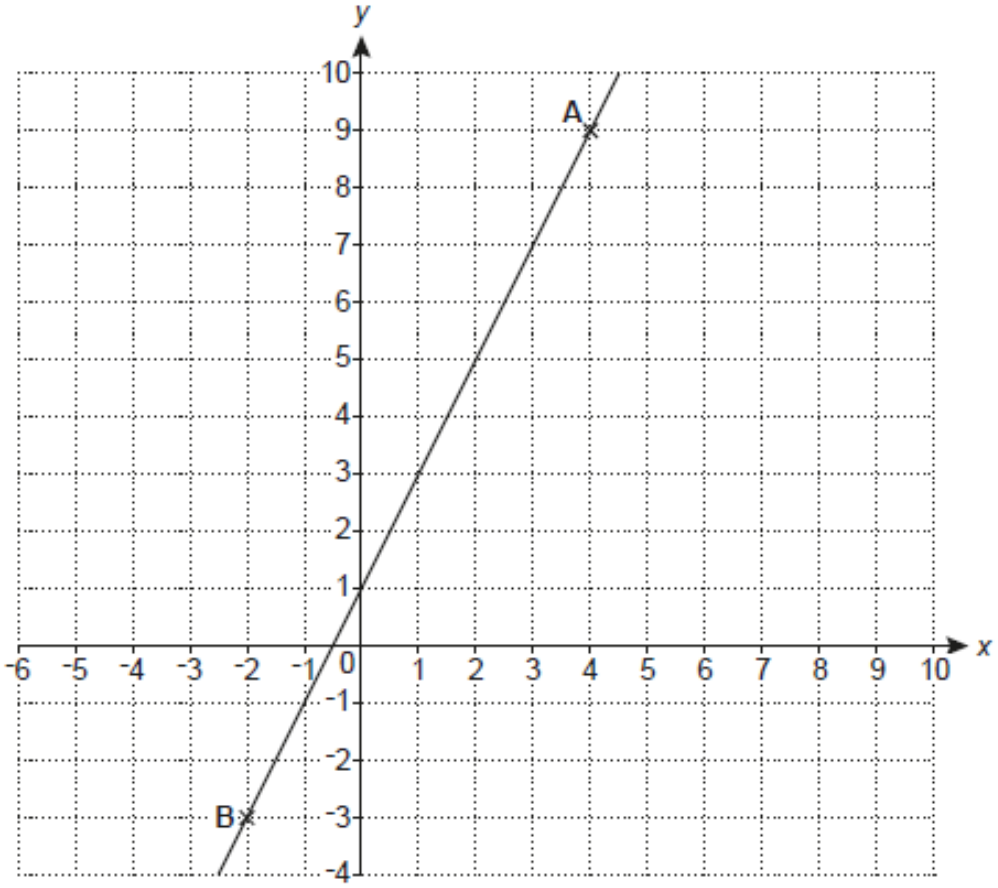

Line AB is shown on this coordinate grid.

(a) Write down the coordinates of

(i) point A,

(a)(i) (..... , ...) **[1]**

(ii) point B.

(ii) (..... , ...) **[1]**

(b) Plot point C on the grid at (7, −2). **[1]**

(c) The equation of line AB is $y = 2x + 1$.
A line parallel to AB goes through the point (0, 4).

Write down the equation of the parallel line.

(c) ..... **[2]**

3

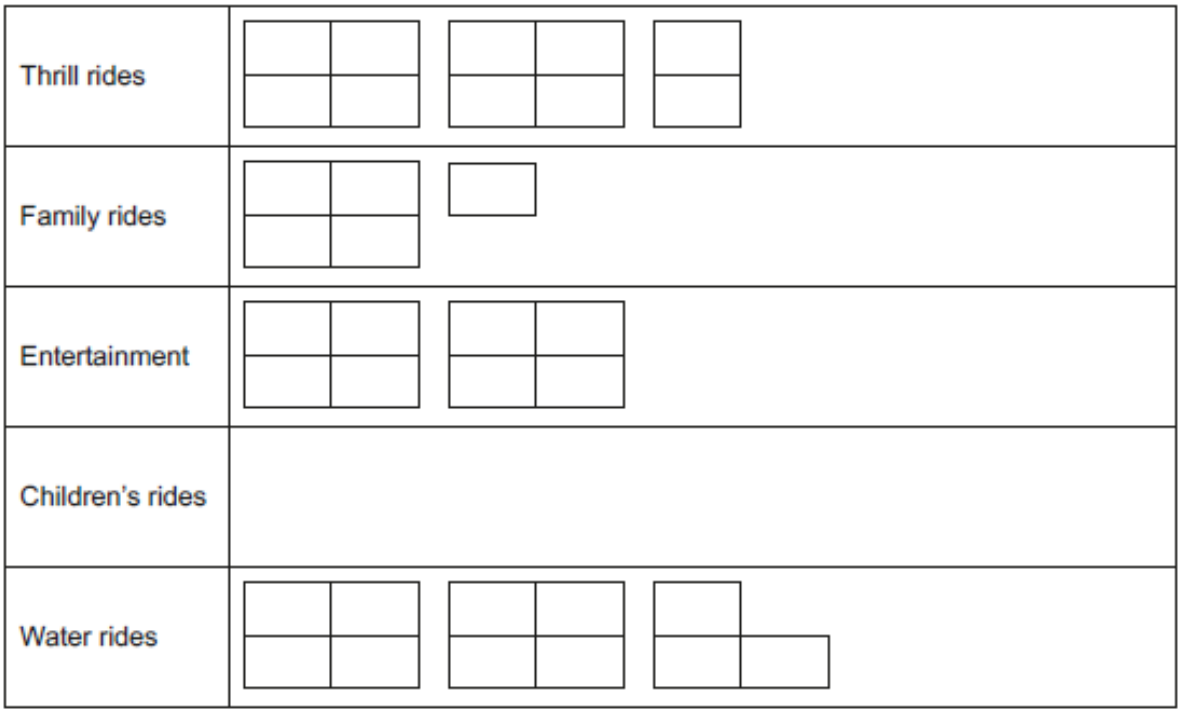

A theme park asked 900 people to choose their favourite activity from a list of five.
The pictogram shows the results for four of the activities.

Key: 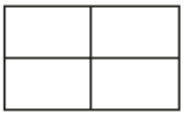 represents 100 people

(a) **(i)** How many people chose entertainment?

(a)(i) ..... **[1]**

(ii) How many **more** people chose water rides than family rides?

(ii) ..... **[2]**

(iii) All 900 people chose one of the five activities.

Complete the pictogram for children's rides. **[3]**

Will plays a game at the theme park.
There are 20 cards numbered from 1 to 20.
Will takes a card at random.
He wins if the card he chooses shows a prime number.

Work out the probability that Will wins.
Give your answer as a fraction in its simplest form.

(b) ..... **[4]**

A family ticket for the theme park costs £68.
If the ticket is bought online it costs 15% less.

How much does it cost to buy a family ticket online?

(c) £ ..... **[3]**

4

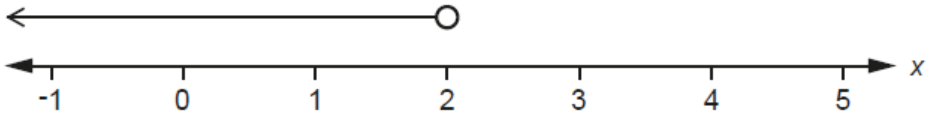

Write down the inequality shown on this number line.

..... **[2]**

5 Mr and Mrs Jones buy cinema tickets for themselves and their three children.
The cost of an adult ticket is £6 more than a child ticket.
The total cost of the **five** tickets is £45.

Work out the cost of an adult ticket.

An adult ticket costs £ ..... **[5]**

6

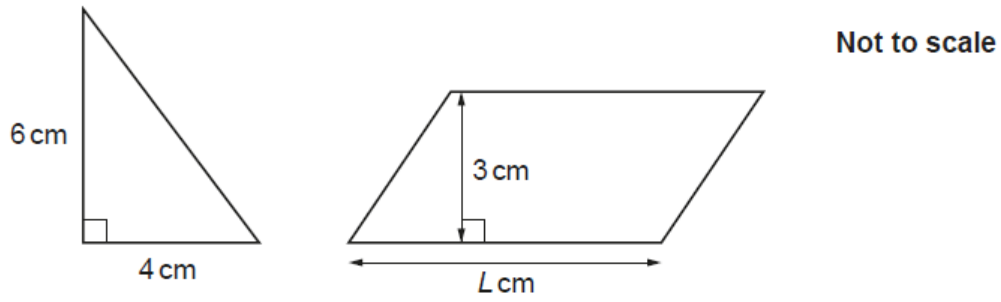

The area of the parallelogram is four times the area of the triangle.

Calculate the length, L, of the parallelogram.

..... cm **[5]**

7 The volume of a cube is $125\,\text{cm}^3$.

Calculate the total surface area of the cube.
Give the units of your answer.

..... **[5]**

8 Dean drives a distance of 760 km in 9 hours.
Robert drives a distance of 559 km in 6 hours 30 minutes.

Who has the highest average speed?
Show how you decide.

..... because .....

..... **[4]**

9 Bob makes dry concrete by mixing cement, sand and stone in the ratio 1 : 2 : 3 by weight.
He buys the cement, sand and stone in bags as shown in this table.

	Weight of bag (kg)	Cost per bag (£)
Cement	25	5.50
Sand	20	2.00
Stone	15	3.90

He packs the dry concrete into 30 kg bags.

Bob buys just enough cement, sand and stone to make 50 bags of dry concrete.

(a) Show that Bob buys 500 kg of sand. **[3]**

(b) Bob sells the 50 bags of dry concrete for a total of £396.

Calculate Bob's percentage profit.

(b) ..... % **[5]**

Total Marks for Question Set 3: 50

OCR
Oxford Cambridge and RSA

Copyright Information

OCR is committed to seeking permission to reproduce all third-party content that it uses in its assessment materials. OCR has attempted to identify and contact all copyright holders whose work is used in this paper. To avoid the issue of disclosure of answer-related information to candidates, all copyright acknowledgements are reproduced in the OCR Copyright Acknowledgements Booklet. This is produced for each series of examinations and is freely available to download from our public website (www.ocr.org.uk) after the live examination series.

If OCR has unwittingly failed to correctly acknowledge or clear any third-party content in this assessment material, OCR will be happy to correct its mistake at the earliest possible opportunity.

For queries or further information please contact The OCR Copyright Team, The Triangle Building, Shaftesbury Road, Cambridge CB2 8EA.

OCR is part of the Cambridge Assessment Group; Cambridge Assessment is the brand name of University of Cambridge Local Examinations Syndicate (UCLES), which is itself a department of the University of Cambridge