OCR
Oxford Cambridge and RSA

GCSE Mathematics - Paper 1 (Foundation tier)

J560/01 Paper 1 Mathematics (Foundation tier)

Question Set 2

1 **(a)** Write down each of the following.

(i) An odd number.

(a)(i) ..... **[1]**

(ii) A factor of 25.

(ii) ..... **[1]**

(iii) A prime number between 20 and 30.

(iii) ..... **[1]**

(b) Show that 55 is **not** a square number. **[2]**

2 Here are the first four terms of a sequence.

3 8 13 18

(a) **(i)** Write down the next term of the sequence.

(a)(i) ..... **[1]**

(ii) Explain how you worked out your answer.

..... **[1]**

(b) Explain why 534 is **not** a term in this sequence.

..... **[1]**

3

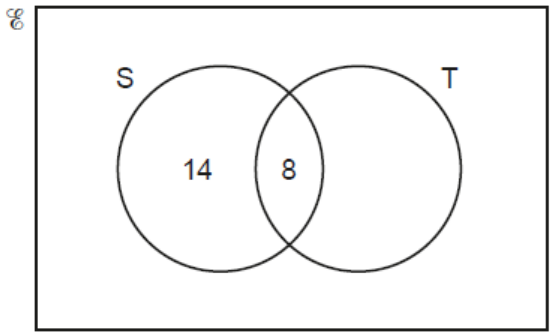

A survey asked whether some students went swimming (S) or played tennis (T) last month.

- 17 played tennis.
- 11 did not go swimming and did not play tennis.
- 22 went swimming.
- 8 went swimming and played tennis.

Some of this information is shown on the Venn diagram below.

How many students were in the survey?

..... **[3]**

4 Mr and Mrs Wilde have five children who are all **different** ages.

- The mean age is 6.4.
- The range is 9.
- The median is 6.
- The oldest child is 12.

Work out the ages of the children.
Write their ages from youngest to oldest.

....

youngest *oldest*

[4]

5

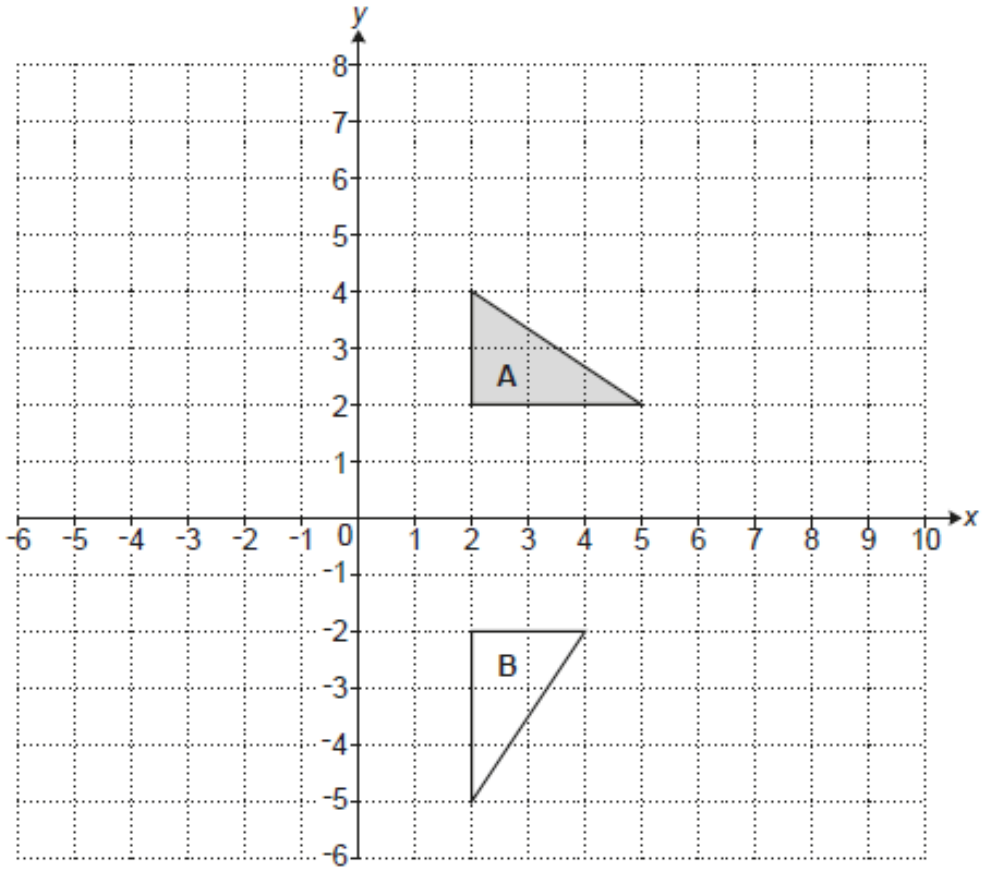

Triangles **A** and **B** are drawn on the coordinate grid.

(a) Describe fully the **single** transformation that maps triangle **A** onto triangle **B**.

.....

..... **[3]**

(b) **(i)** On the grid, reflect triangle **A** in the line $x = 0$.

Label the image **C**. **[2]**

(ii) On the grid, translate triangle **A** by vector $\begin{pmatrix} -5 \\ -4 \end{pmatrix}$.

Label the image **D**. **[2]**

6 Jack and Alex take rubbish to be recycled.
Jack takes 520 kilograms, 87% of which can be recycled.
Alex takes 750 kilograms, 61% of which can be recycled.

Calculate who takes the greatest amount of rubbish that can be recycled and by how much.

..... by ..... kg **[3]**

7 Anna and Paddy take part in the same fun run.

Anna completed the fun run in 2 hours.
Her average speed was 6 kilometres per hour.
Paddy completed the fun run in 90 minutes.

(a) Work out Paddy's average speed in kilometres per hour.

(a) ..... km/h **[4]**

(b) Anna says

> Because I stopped for drinks, my average running speed was faster than 6 kilometres per hour.

Give one reason to support Anna's statement.

.....

..... **[1]**

8 The volume of a piece of wood is $620\,cm^3$.
Its density is $0.85\,g/cm^3$.

Work out its mass.

..... g **[2]**

9 **(a)** Complete this table for $y = 4x - 2$.

x	0	1	2	3	4
y	-2	2	6		14

[1]

(b)

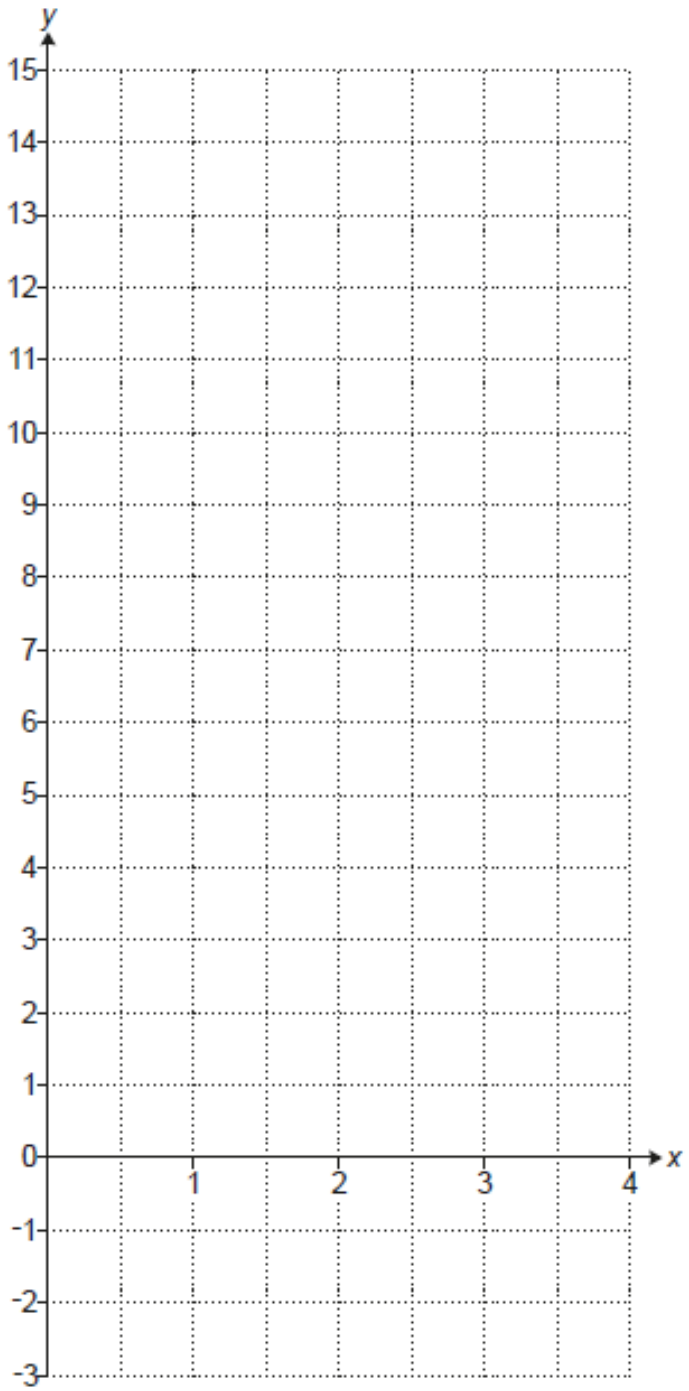

On the grid below, draw the graph of $y = 4x - 2$ for values of x from 0 to 4.

[2]

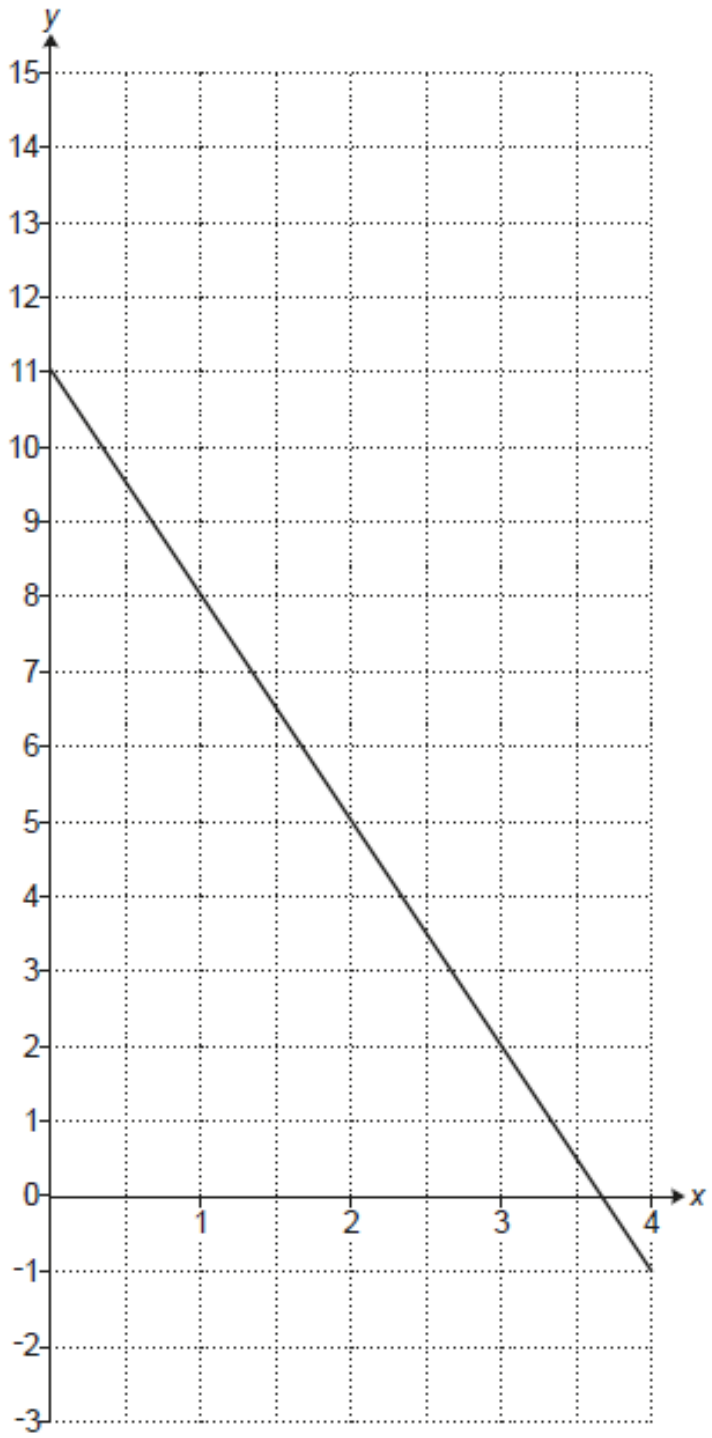

The diagram below shows part of another straight line.

Find the equation of this straight line.

(c) ..... **[3]**

10

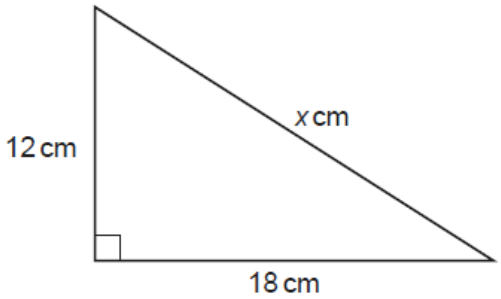

Here is a right-angled triangle.

Not to scale

Work out the value of x.

$x =$ ..... **[3]**

11 James and Elizabeth buy some clothes.

James buys 5 shirts and 4 jumpers. He pays £163.
Elizabeth buys 3 shirts and 2 jumpers. She pays £89.

Assume that each shirt has the same cost and that each jumper has the same cost.

Work out the cost of one shirt and the cost of one jumper.
You must show your working.

Cost of one shirt £ .....

Cost of one jumper £ ..... **[5]**

12 Claudia invests £25 000 at a rate of 2% per year compound interest.

Calculate the total amount of **interest** she will have earned after 5 years.
Give your answer correct to the nearest penny.

£ ..... **[4]**

Total Marks for Question Set 2: 50

OCR
Oxford Cambridge and RSA

Copyright Information

OCR is committed to seeking permission to reproduce all third-party content that it uses in its assessment materials. OCR has attempted to identify and contact all copyright holders whose work is used in this paper. To avoid the issue of disclosure of answer-related information to candidates, all copyright acknowledgements are reproduced in the OCR Copyright Acknowledgements Booklet. This is produced for each series of examinations and is freely available to download from our public website (www.ocr.org.uk) after the live examination series.

If OCR has unwittingly failed to correctly acknowledge or clear any third-party content in this assessment material, OCR will be happy to correct its mistake at the earliest possible opportunity.

For queries or further information please contact The OCR Copyright Team, The Triangle Building, Shaftesbury Road, Cambridge CB2 8EA.

OCR is part of the Cambridge Assessment Group; Cambridge Assessment is the brand name of University of Cambridge Local Examinations Syndicate (UCLES), which is itself a department of the University of Cambridge