2021 ASSESSMENT MATERIALS

GCSE
MATHEMATICS (8300)
HIGHER

Probability and Statistics

Total number of marks: 38 per optional item

Permission to reproduce all copyright material has been applied for. In some cases, efforts to contact copyright-holders may have been unsuccessful and AQA will be happy to rectify any omissions of acknowledgements. If you have any queries please contact the Copyright Team.

Copyright © 2021 AQA and its licensors. All rights reserved.

Q6a

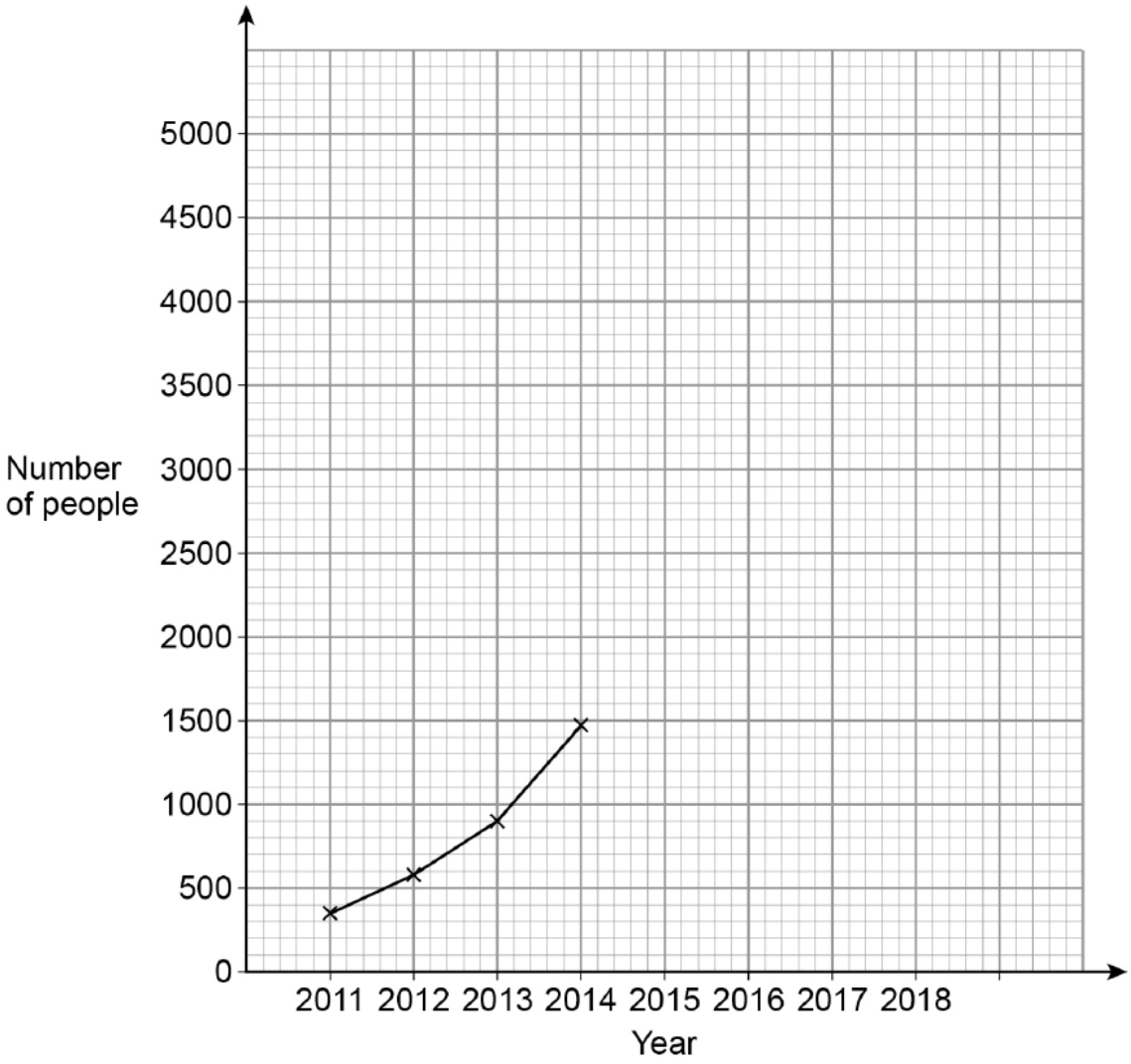

A music festival has taken place each year from 2011

The table shows the number of people who attended each year.

Year	2011	2012	2013	2014	2015	2016	2017	2018
Number of people	350	583	906	1471	2023	2612	3251	3780

The festival organisers draw a time series graph to represent the data.

The first four years have been plotted.

(a) Complete the graph.

(Total 2 marks)

Q6b

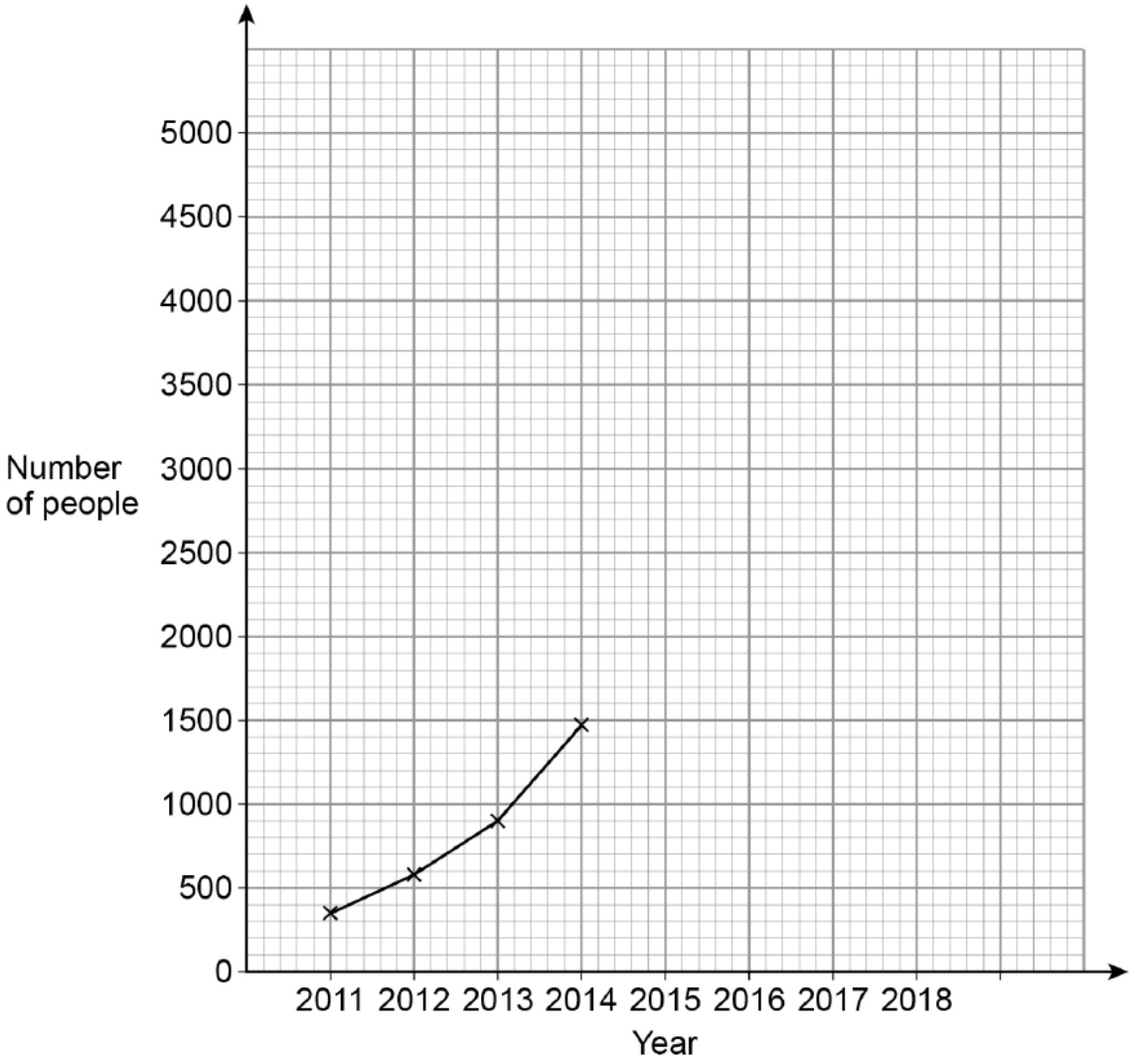

A music festival has taken place each year from 2011

The table shows the number of people who attended each year.

Year	2011	2012	2013	2014	2015	2016	2017	2018
Number of people	350	583	906	1471	2023	2612	3251	3780

The festival organisers draw a time series graph to represent the data.

The first four years have been plotted.

(b) Use the graph to estimate the number of people who will attend the festival in 2019.

(Total 2 marks)

Q8a

A coin is thrown 50 times.

It lands on heads 31 times.

Write down the relative frequency it lands on heads.

(Total 1 mark)

Q8b

Raj says,

"The coin is biased towards heads."

Use the data to give a reason why he might be correct.

(Total 1 mark)

Q16a

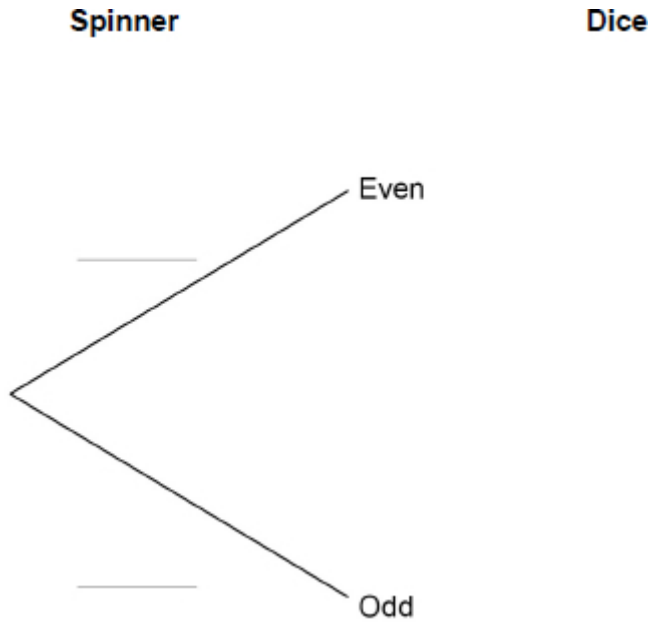

A fair spinner has five equal sections numbered 1, 2, 3, 4 and 5

A fair six-sided dice has five red faces and one green face.

The spinner is spun.

If the spinner shows an even number, the dice is thrown.

(a) Complete the tree diagram for the spinner and the dice.

(Total 2 marks)

Q16b

A fair spinner has five equal sections numbered 1, 2, 3, 4 and 5

A fair six-sided dice has five red faces and one green face.

The spinner is spun.

If the spinner shows an even number, the dice is thrown.

(b) Work out the probability of getting an even number and the colour green.

(Total 2 marks)

Q19a

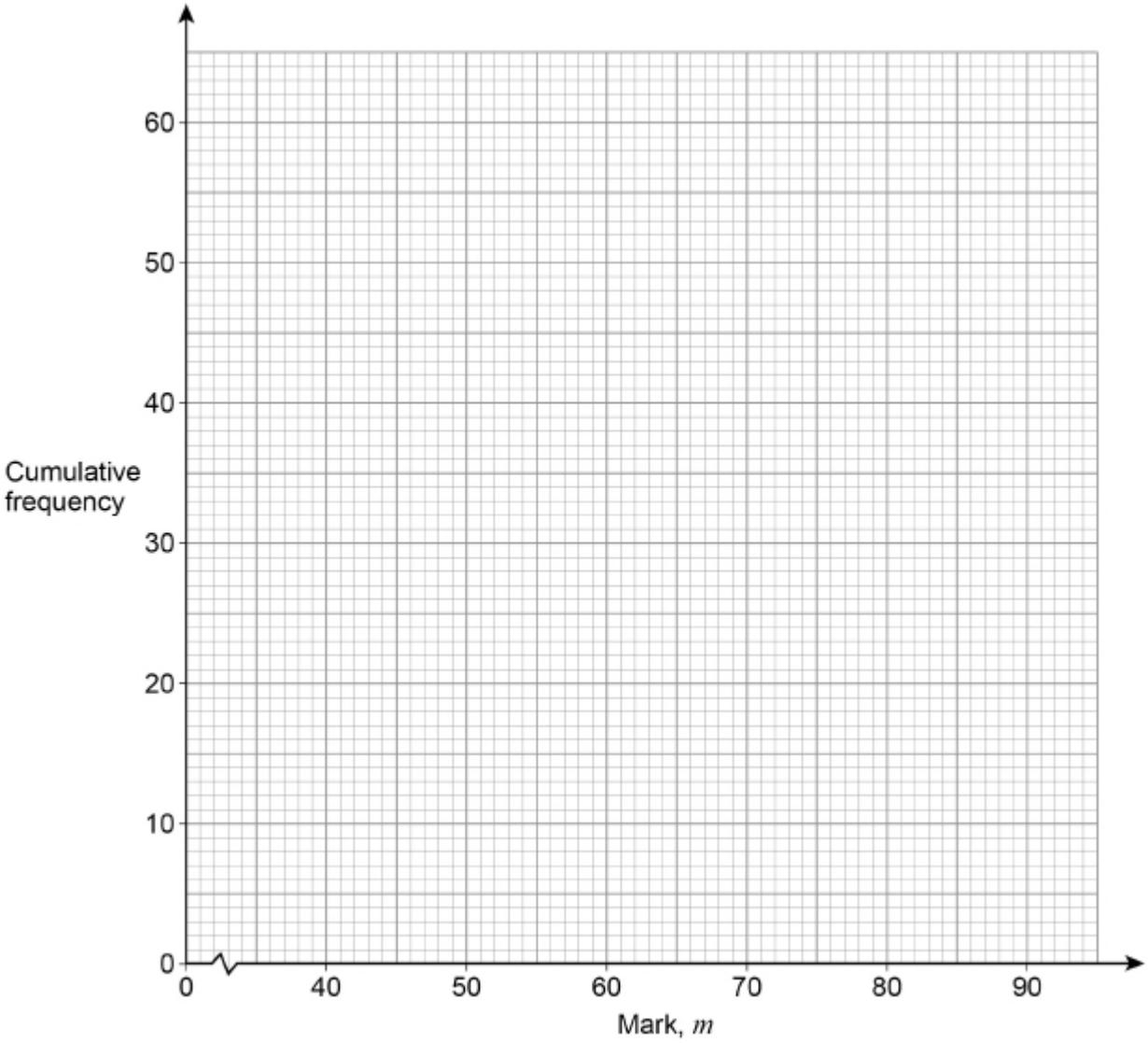

Here is some information about the marks of 60 students in a test.

Mark, m	Frequency
$40 < m \leq 50$	9
$50 < m \leq 60$	16
$60 < m \leq 70$	20
$70 < m \leq 80$	8
$80 < m \leq 90$	7

(a) on the grid, draw a cumulative frequency graph.

(Total 3 marks)

Q19b

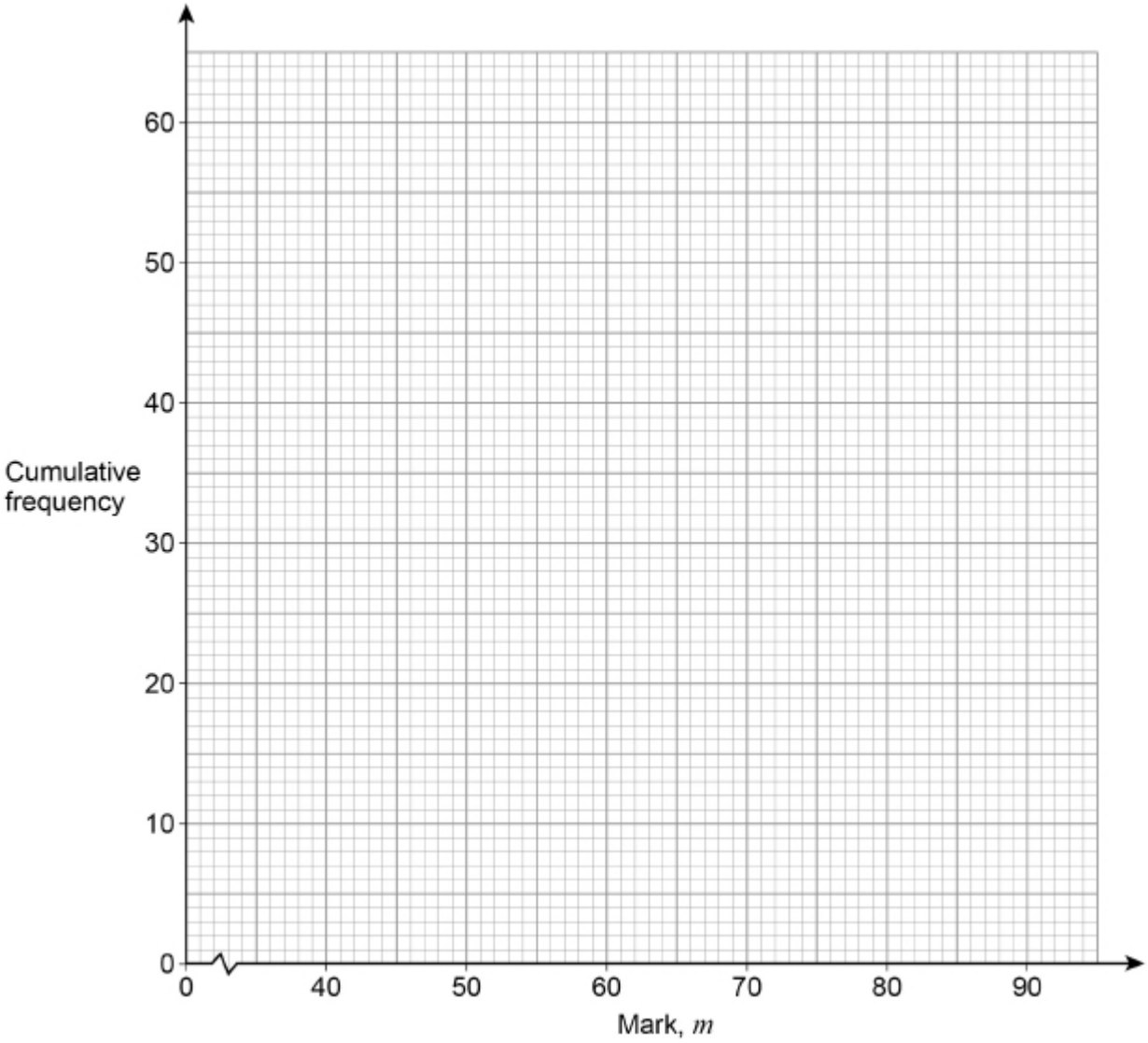

Here is some information about the marks of 60 students in a test.

Mark, m	**Frequency**
$40 < m \leq 50$	9
$50 < m \leq 60$	16
$60 < m \leq 70$	20
$70 < m \leq 80$	8
$80 < m \leq 90$	7

Draw a cumulative frequency graph on the grid.

(b) Use your graph to estimate the lowest mark of the top 20% of students.

(Total 2 marks)

Q8a

In a choir there are 35 men and 48 women.

The probability that a man chosen at random wears glasses is $\frac{2}{5}$

The probability that a woman chosen at random wears glasses is $\frac{3}{8}$

Work out the number of people in the choir who wear glasses.

[3 marks]

Q8b

In a choir there are 35 men and 48 women.

The probability that a man chosen at random wears glasses is $\frac{2}{5}$

The probability that a woman chosen at random wears glasses is $\frac{3}{8}$

A person is chosen at random from the choir.

Work out the probability that the person does **not** wear glasses.

[2 marks]

Q18

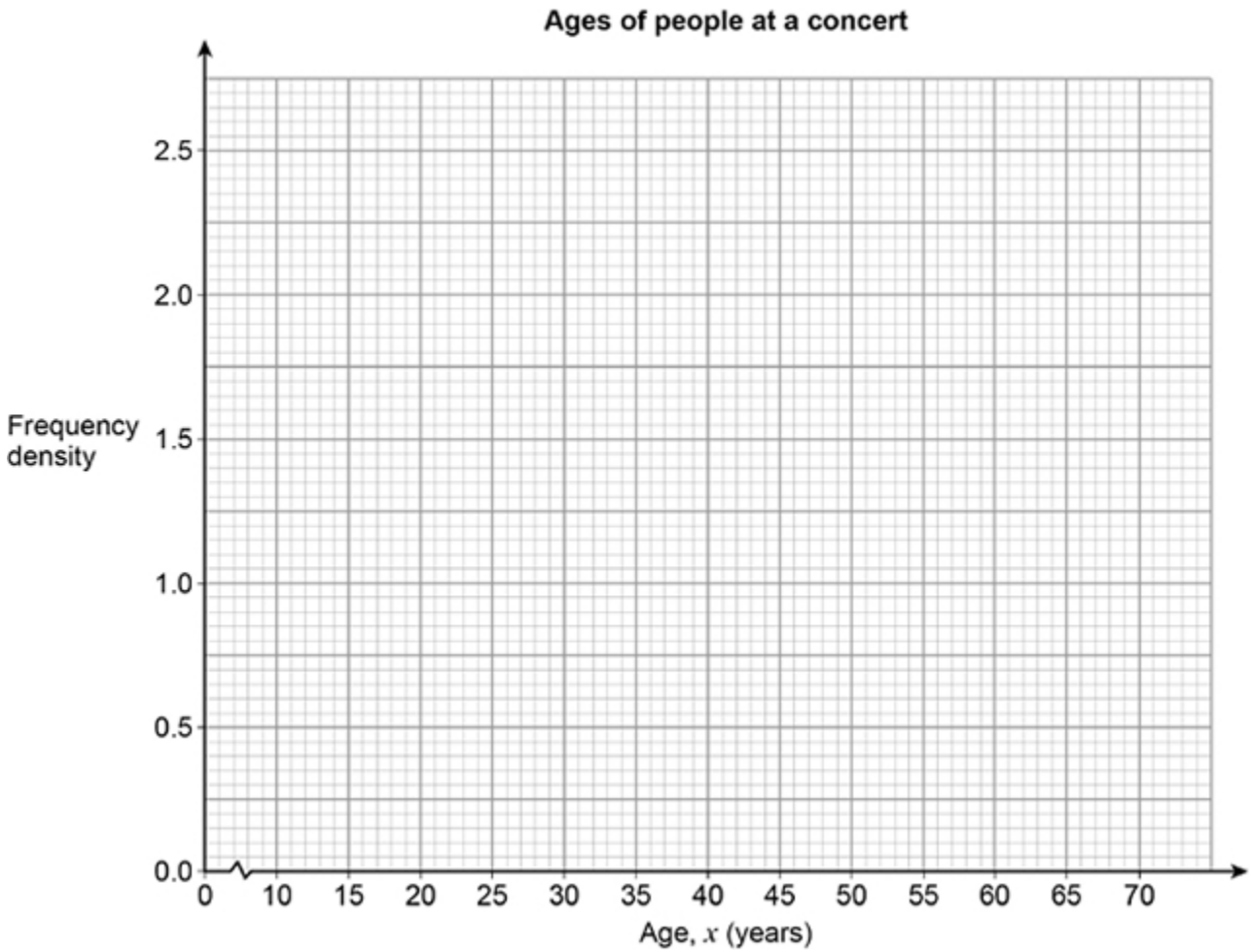

Here is some information about the ages of people at a concert.

Age, x (years)	**Frequency**
$10 \leq x < 15$	8
$15 \leq x < 25$	24
$25 \leq x < 40$	30
$40 \leq x < 70$	39

Draw a histogram to represent the information.

(Total 3 marks)

Q13a

Naga states a hypothesis.

"Most people read more than 100 books a year."

She asks a sample of five people in a book club how many books they read last month.

The table shows the results.

	Lynn	**Ali**	**Paul**	**Chen**	**Ruth**
Number of books	10	11	8	10	13

(a) Show how Naga could use the data to support her hypothesis.

(Total 2 marks)

Q13b

Naga states a hypothesis.

"Most people read more than 100 books a year."

She asks a sample of five people in a book club how many books they read last month.

The table shows the results.

	Lynn	**Ali**	**Paul**	**Chen**	**Ruth**
Number of books	10	11	8	10	13

(b) Give two reasons why this sample should **not** be used to support her hypothesis.

(Total 2 marks)

Q9a

In a sport, injury time is added time played at the end of a match.
The table shows the injury time, t (minutes) played in 380 matches.

Injury time, *t* (minutes)	**Frequency**
$0 < t \leqslant 2$	59
$2 < t \leqslant 4$	158
$4 < t \leqslant 6$	106
$6 < t \leqslant 8$	45
$8 < t \leqslant 10$	12

Circle the **two** words that describe the data.

continuous discrete grouped ungrouped

(Total 1 mark)

Q9b

In a sport, injury time is added time played at the end of a match.

The table shows the injury time, t (minutes) played in 380 matches.

Injury time, *t* (minutes)	**Frequency**
$0 < t \leqslant 2$	59
$2 < t \leqslant 4$	158
$4 < t \leqslant 6$	106
$6 < t \leqslant 8$	45
$8 < t \leqslant 10$	12

Which class interval contains the median?

You **must** show your working.

Answer _____ $< t \leqslant$ _____

(Total 2 marks)

Q19a

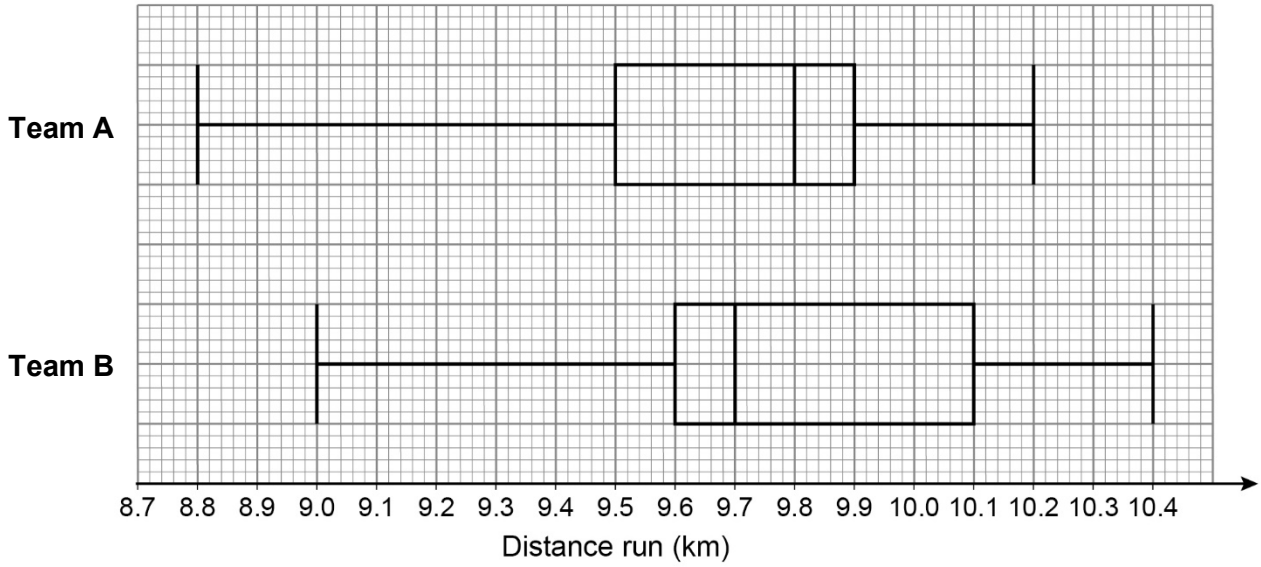

The box plots represent the distances run by the players in a football match.

On average, which team's players ran further?

Tick a box.

☐ Team A ☐ Team B

Give a reason for your answer.

(Total 1 mark)

Q19b

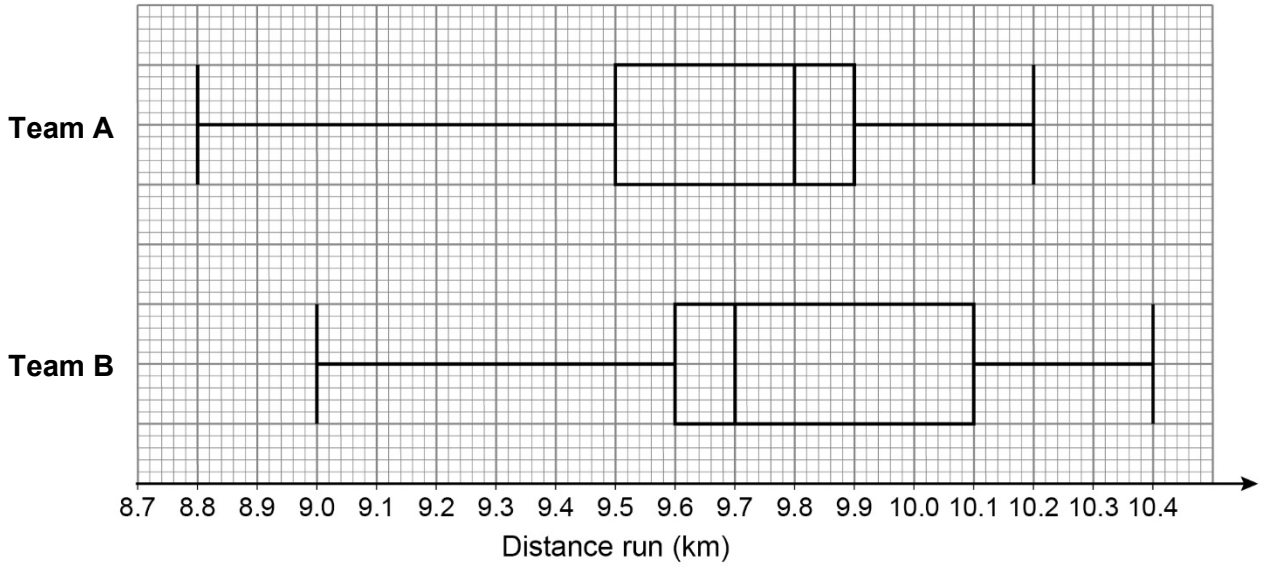

The box plots represent the distances run by the players in a football match.

The players in Team A ran more consistent distances.

How do the box plots show this?

(Total 1 mark)

Q16

In a running club there are 50 females and 80 males.

If a female is chosen at random, the probability she has blue eyes is 0.38

If a male is chosen at random, the probability he has blue eyes is 0.6

One person is chosen at random.

Show that the probability the person has blue eyes is **more than** 0.5

(Total 4 marks)

Q14

14

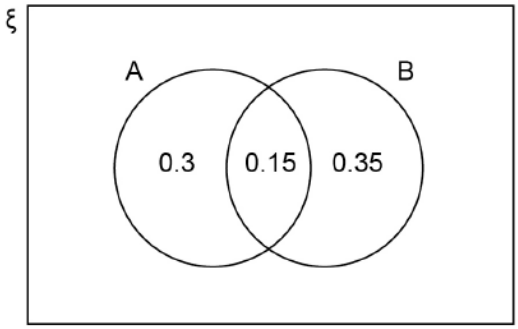

A and B are two events.

Some probabilities are shown on the Venn diagram.

Work out $P(A' \cup B)$

[2 marks]

Answer _____