OCR
Oxford Cambridge and RSA

# AS Level Mathematics A

**H230/02** Pure Mathematics and Mechanics

## Question Set 5

**1**

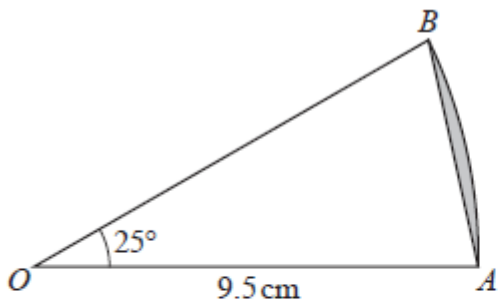


The diagram shows a sector $AOB$ of a circle with centre $O$ and radius 9.5 cm. The angle $AOB$ is 25°.

**(a)** Calculate the length of the straight line $AB$. **[2]**

**(b)** Find the area of the segment shaded in the diagram. **[3]**

**2** Two curves have equations $y = \ln x$ and $y = \frac{k}{x}$, where $k$ is a positive constant.

**(a)** Sketch the curves on a **single** diagram. **[3]**

**(b)** Explain how your diagram shows that the equation $x \ln x - k = 0$ has exactly one real root. **[2]**

**3** **In this question you must show detailed reasoning.**

Find the equation of the normal to the curve $y = 4\sqrt{x} - 3x + 1$ at the point on the curve where $x = 4$. Give your answer in the form $ax + by + c = 0$, where $a$, $b$ and $c$ are integers. **[7]**

**4** **In this question you must show detailed reasoning.**

The cubic polynomial $6x^3 + kx^2 + 57x - 20$ is denoted by $\mathrm{f}(x)$. It is given that $(2x - 1)$ is a factor of $\mathrm{f}(x)$.

**(a)** Use the factor theorem to show that $k = -37$. **[2]**

**(b)** Using this value of $k$, factorise $\mathrm{f}(x)$ completely. **[3]**

**(c)** **(i)** Hence find the three values of $t$ satisfying the equation $6e^{-3t} - 37e^{-2t} + 57e^{-t} - 20 = 0$. **[2]**

**(ii)** Express the sum of the three values found in part **(c)(i)** as a single logarithm. **[2]**

**5** A curve has equation $y = a(x+b)^2 + c$, where $a$, $b$ and $c$ are constants. The curve has a stationary point at $(-3, 2)$.

**(a)** State the values of $b$ and $c$. **[2]**

When the curve is translated by $\begin{pmatrix} 4 \\ 0 \end{pmatrix}$ the transformed curve passes through the point $(3, -18)$.

**(b)** Determine the value of $a$. **[3]**

**6**

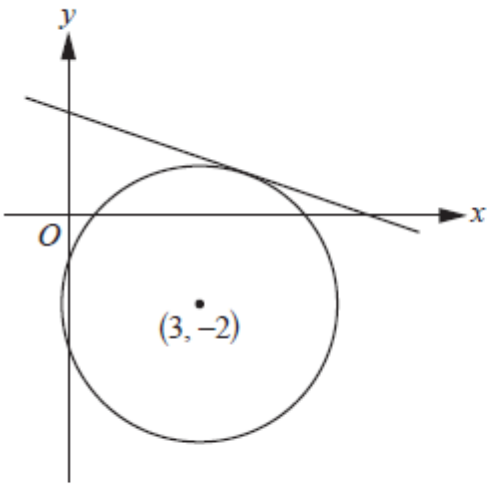

**In this question you must show detailed reasoning.**

The diagram shows the line $3y + x = 7$ which is a tangent to a circle with centre $(3, -2)$.

Find an equation for the circle. **[6]**

7

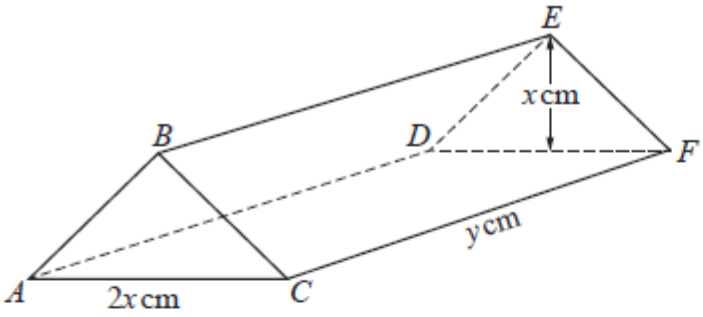


The diagram shows a model for the roof of a toy building. The roof is in the form of a solid triangular prism $ABCDEF$. The base $ACFD$ of the roof is a horizontal rectangle, and the cross-section $ABC$ of the roof is an isosceles triangle with $AB = BC$.

The lengths of $AC$ and $CF$ are $2x$ cm and $y$ cm respectively, and the height of $BE$ above the base of the roof is $x$ cm.

The total surface area of the **five** faces of the roof is $600\,\text{cm}^2$ and the volume of the roof is $V\,\text{cm}^3$.

**(a)** Show that $V = kx(300 - x^2)$, where $k = \sqrt{a} + b$ and $a$ and $b$ are integers to be determined. **[6]**

**(b)** Use differentiation to determine the value of $x$ for which the volume of the roof is a maximum. **[4]**

**(c)** Find the maximum volume of the roof. Give your answer in $\text{cm}^3$, correct to the nearest integer. **[1]**

**(d)** Explain why, for this roof, $x$ must be less than a certain value, which you should state. **[2]**

## Total Marks for Question Set 5: 50

OCR
Oxford Cambridge and RSA

**Copyright Information**

OCR is committed to seeking permission to reproduce all third-party content that it uses in its assessment materials. OCR has attempted to identify and contact all copyright holders whose work is used in this paper. To avoid the issue of disclosure of answer-related information to candidates, all copyright acknowledgements are reproduced in the OCR Copyright Acknowledgements Booklet. This is produced for each series of examinations and is freely available to download from our public website (www.ocr.org.uk) after the live examination series.

If OCR has unwittingly failed to correctly acknowledge or clear any third-party content in this assessment material, OCR will be happy to correct its mistake at the earliest possible opportunity.

For queries or further information please contact The OCR Copyright Team, The Triangle Building, Shaftesbury Road, Cambridge CB2 8EA.

OCR is part of the Cambridge Assessment Group; Cambridge Assessment is the brand name of University of Cambridge Local Examinations Syndicate (UCLES), which is itself a department of the University of Cambridge