OCR
Oxford Cambridge and RSA

A Level Mathematics B (MEI)

H640/01 MEI Pure Mathematics and Mechanics

Mechanics

Question Set 6

1 Rory pushes a box of mass 2.8 kg across a rough horizontal floor against a resistance of 19 N. Rory applies a constant horizontal force. The box accelerates from rest to $1.2\,\text{m s}^{-1}$ as it travels 1.8 m.

(a) Calculate the acceleration of the box. **[2]**

(b) Find the magnitude of the force that Rory applies. **[2]**

2 The position vector $\mathbf{r}$ metres of a particle at time t seconds is given by

$$\mathbf{r} = (1 + 12t - 2t^2)\mathbf{i} + (t^2 - 6t)\mathbf{j}.$$

(a) Find an expression for the velocity of the particle at time t. **[2]**

(b) Determine whether the particle is ever stationary. **[2]**

3

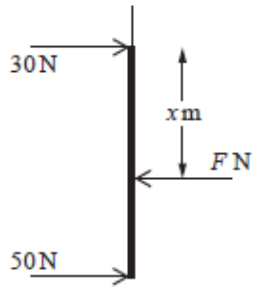

Fig. 3

A rod of length 2 m hangs vertically in equilibrium. Parallel horizontal forces of 30 N and 50 N are applied to the top and bottom and the rod is held in place by a horizontal force F N applied x m below the top of the rod as shown in Fig. 3.

(a) Find the value of F. **[1]**

(b) Find the value of x. **[2]**

4

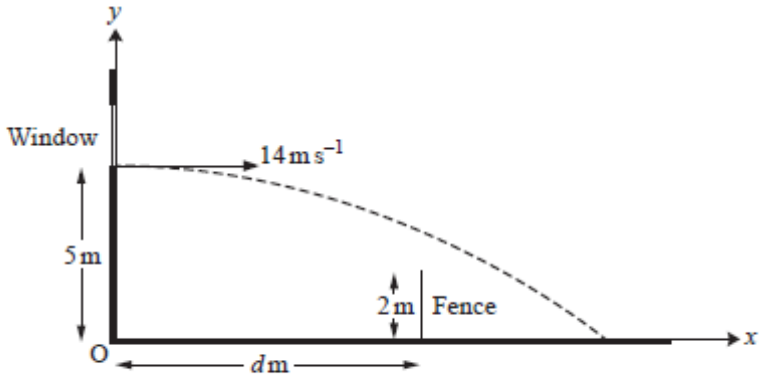

Fig. 4

A pebble is thrown horizontally at $14\,\text{m s}^{-1}$ from a window which is 5 m above horizontal ground. The pebble goes over a fence 2 m high d m away from the window as shown in Fig. 4. The origin is on the ground directly below the window with the x-axis horizontal in the direction in which the pebble is thrown and the y-axis vertically upwards.

(a) Find the time the pebble takes to reach the ground. **[3]**

(b) Find the cartesian equation of the trajectory of the pebble. **[4]**

(c) Find the range of possible values for d. **[3]**

5

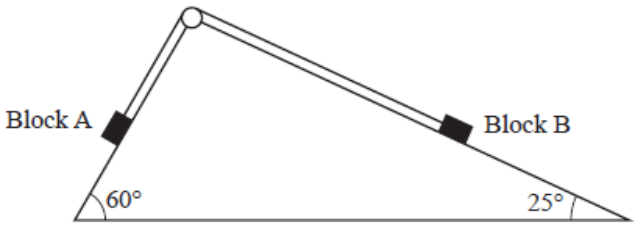

Fig. 5

Fig. 5 shows two blocks at rest, connected by a light inextensible string which passes over a smooth pulley. Block A of mass 4.7 kg rests on a smooth plane inclined at 60° to the horizontal. Block B of mass 4 kg rests on a rough plane inclined at 25° to the horizontal. On either side of the pulley, the string is parallel to a line of greatest slope of the plane. Block B is on the point of sliding up the plane.

(a) Show that the tension in the string is 39.9 N correct to 3 significant figures. **[2]**

(b) Find the coefficient of friction between the rough plane and Block B. **[5]**

6 The velocity of a car, $v\,\text{m s}^{-1}$ at time t seconds, is being modelled. Initially the car has velocity $5\,\text{m s}^{-1}$ and it accelerates to $11.4\,\text{m s}^{-1}$ in 4 seconds.

In model A, the acceleration is assumed to be uniform.

(a) Find an expression for the velocity of the car at time t using this model. **[3]**

(b) Explain why this model is not appropriate in the long term. **[1]**

Model A is refined so that the velocity remains constant once the car reaches $17.8\,\mathrm{m\,s^{-1}}$.

(c) Sketch a velocity-time graph for the motion of the car, making clear the time at which the acceleration changes. **[3]**

(d) Calculate the displacement of the car in the first 20 seconds according to this refined model. **[3]**

In model B, the velocity of the car is given by

$$v = \begin{cases} 5 + 0.6t^2 - 0.05t^3 & \text{for } 0 \leqslant t \leqslant 8, \\ 17.8 & \text{for } 8 < t \leqslant 20. \end{cases}$$

(e) Show that this model gives an appropriate value for v when $t = 4$. **[1]**

(f) Explain why the value of the acceleration immediately before the velocity becomes constant is likely to mean that model B is a better model than model A. **[3]**

(g) Show that model B gives the same value as model A for the displacement at time 20 s. **[3]**

Total Marks for Question Set 6: 45

Resource Materials

Question Set No: 6 Fig. 3

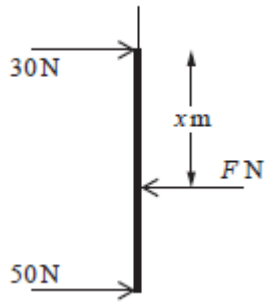

Question Set No: 6 Fig. 4

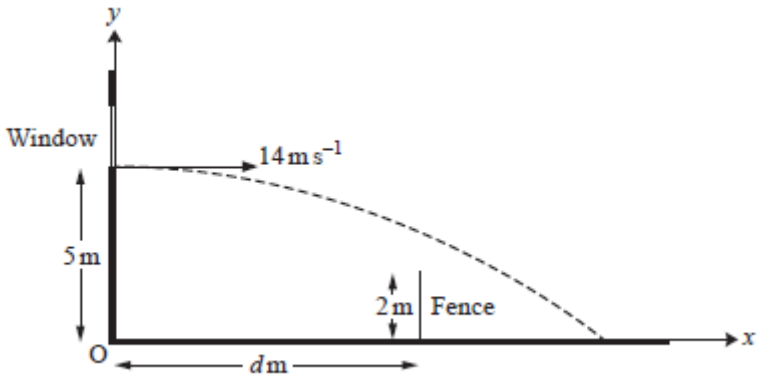

Question Set No: 6 Fig. 5

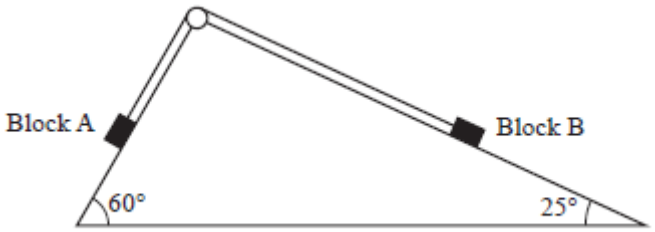

OCR
Oxford Cambridge and RSA

Copyright Information

OCR is committed to seeking permission to reproduce all third-party content that it uses in its assessment materials. OCR has attempted to identify and contact all copyright holders whose work is used in this paper. To avoid the issue of disclosure of answer-related information to candidates, all copyright acknowledgements are reproduced in the OCR Copyright Acknowledgements Booklet. This is produced for each series of examinations and is freely available to download from our public website (www.ocr.org.uk) after the live examination series.

If OCR has unwittingly failed to correctly acknowledge or clear any third-party content in this assessment material, OCR will be happy to correct its mistake at the earliest possible opportunity.

For queries or further information please contact The OCR Copyright Team, The Triangle Building, Shaftesbury Road, Cambridge CB2 8EA.

OCR is part of the Cambridge Assessment Group; Cambridge Assessment is the brand name of University of Cambridge Local Examinations Syndicate (UCLES), which is itself a department of the University of Cambridge