OCR
Oxford Cambridge and RSA

GCSE Chemistry A (Gateway Science)

J248/02 C4-C6 and C7 Foundation (Foundation Tier)

Question Set 23

1 This question is about the corrosion of metals.

(a) A student investigates the rusting of iron.

Fig. 1.1 shows the experiments she sets up.

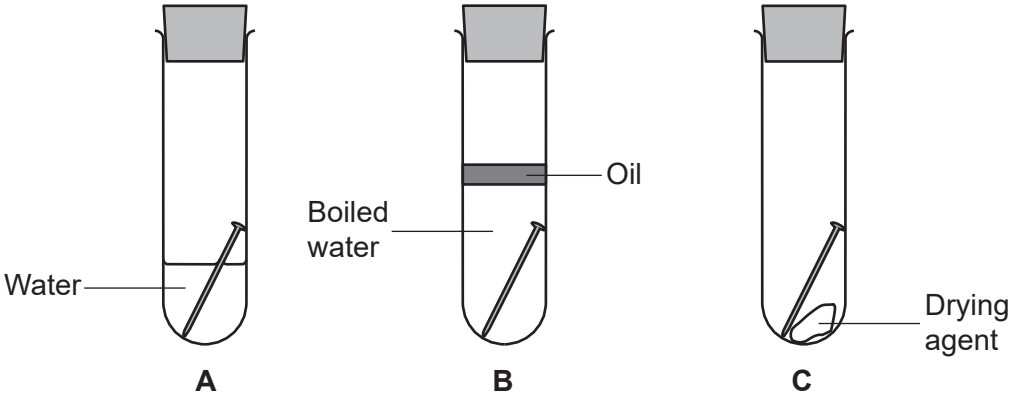

Fig. 1.1

Write about what the student would observe in each tube after one week.

Explain the observations.

Tube **A** The iron rust because both air and water are present

Tube **B** No rust because water is present without air

Tube **C** No rust because oxygen is present without water

[3]

(b)

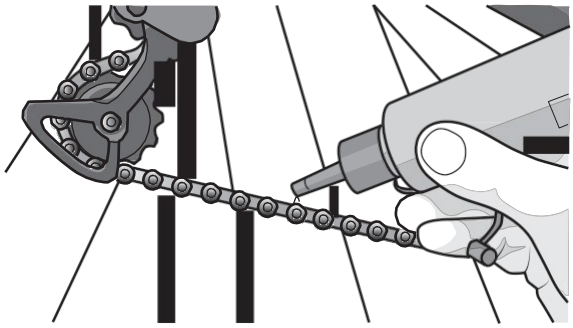

Fig. 1.2

Another student buys a new bicycle. The bicycle chain is made of iron.

The student decides to oil the chain to prevent it from rusting, as shown in **Fig. 1.2**.

Explain why oiling the chain will prevent the iron from rusting. **[2]**

It forms a protective barrier around iron against moisture / water

(c) A galvanised iron bucket is made of iron coated with a layer of zinc.

After years of use, the zinc coating has become scratched.

The iron below the zinc has been exposed but the iron has not rusted.

Explain why the iron has not rusted. **[2]**

Because zinc is still contacting the iron and acting as an anode. Since it is more reactive than iron. Hence zinc reacts with moisture and oxygen instead of iron.

Total Marks for Question Set 23: 7

OCR
Oxford Cambridge and RSA

Copyright Information

OCR is committed to seeking permission to reproduce all third-party content that it uses in its assessment materials. OCR has attempted to identify and contact all copyright holders whose work is used in this paper. To avoid the issue of disclosure of answer-related information to candidates, all copyright acknowledgements are reproduced in the OCR Copyright Acknowledgements Booklet. This is produced for each series of examinations and is freely available to download from our public website (www.ocr.org.uk) after the live examination series.

If OCR has unwittingly failed to correctly acknowledge or clear any third-party content in this assessment material, OCR will be happy to correct its mistake at the earliest possible opportunity.

For queries or further information please contact The OCR Copyright Team, The Triangle Building, Shaftesbury Road, Cambridge CB2 8EA.

OCR is part of the Cambridge Assessment Group; Cambridge Assessment is the brand name of University of Cambridge Local Examinations Syndicate (UCLES), which is itself a department of the University of Cambridge