OCR
Oxford Cambridge and RSA

AS Level Chemistry A

H032/01 Breadth in chemistry

Question Set 6
4.2 Alcohols, haloalkanes and analysis

Multiple Choice Questions

1. Which alcohol reacts with an acid catalyst to form *E* and *Z* stereoisomers?

A pentan-3-ol

B pentan-1-ol

C 2-methylbutan-2-ol

D 2,2-dimethylpropan-1-ol

Your answer ☐

[1]

2.

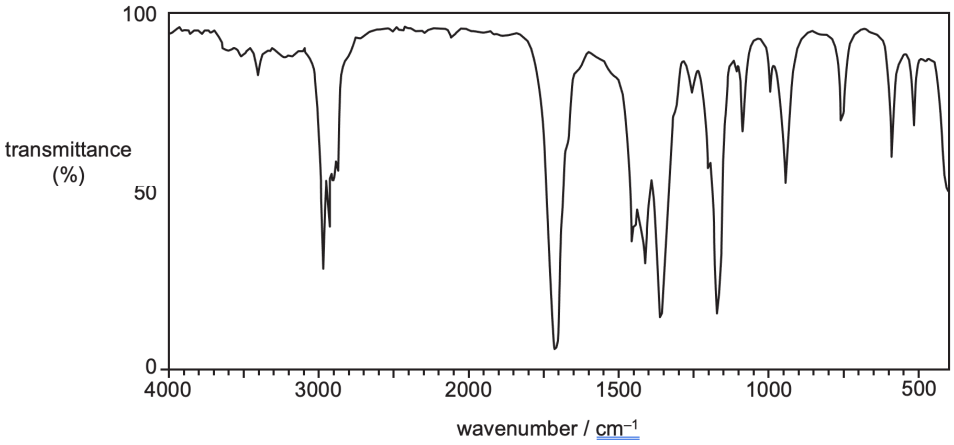

An alcohol **A** is heated under reflux with sulfuric acid and potassium dichromate(VI).

The organic compound formed produces the infrared spectrum below.

Which compound could be alcohol **A**?

A

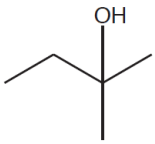

B

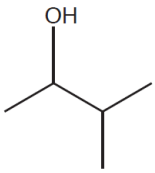

C

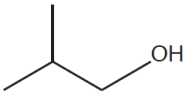

D

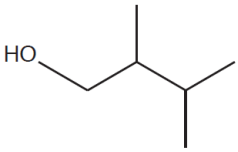

Your answer ☐

[1]

3. Which alcohol is **not** likely to have a fragment ion at $m/z = 43$ in its mass spectrum?

A $CH_3CH_2CH(OH)CH_3$

B $CH_3CH_2CH_2CH_2OH$

C $CH_3CH(OH)CH_2CH_2CH_3$

D $(CH_3)_2CHCH_2OH$

Your answer ☐

[1]

4. Which alcohol is likely to have a fragment ion at $m/z = 31$ in its mass spectrum?

A $CH_3CH_2CH(OH)CH_3$

B $CH_3CH_2CH_2C(OH)(CH_3)_2$

C $CH_3CH(OH)CH_2CH_2CH_3$

D $(CH_3)_2CHCH_2OH$

Your answer ☐

[1]

5. Which compound is **not** likely to have a fragment ion at $m/z = 43$ in its mass spectrum?

A	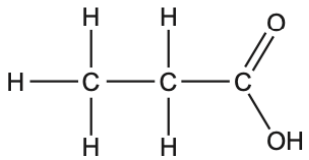
B	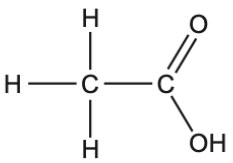
C	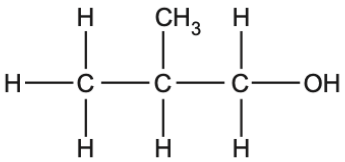
D	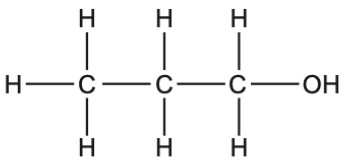

Your answer ☐

[1]

6. Which statement about infrared radiation is **not** correct?

A The energy from IR radiation causes some covalent bonds to vibrate more.

B Absorption of IR radiation by some atmospheric gases is linked by some scientists to global warming.

C IR radiation is used to monitor gases causing air pollution.

D The action of IR radiation on CFCs in the upper atmosphere leads to the formation of chlorine radicals.

Your answer ☐

[1]

7.

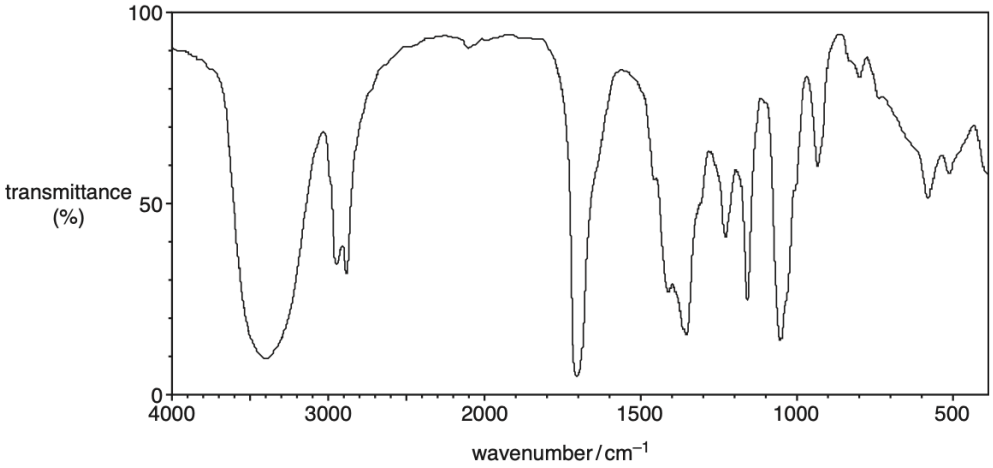

An unknown compound produces the infrared spectrum below.

Which compound could have produced the infrared spectrum?

A	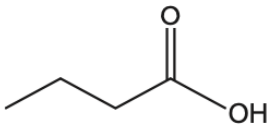
B	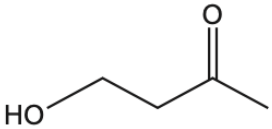
C	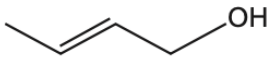
D	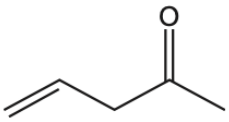

Your answer ☐

[1]

Total Marks for Question Set 6: 7

OCR
Oxford Cambridge and RSA

Copyright Information

OCR is committed to seeking permission to reproduce all third-party content that it uses in its assessment materials. OCR has attempted to identify and contact all copyright holders whose work is used in this paper. To avoid the issue of disclosure of answer-related information to candidates, all copyright acknowledgements are reproduced in the OCR Copyright Acknowledgements Booklet. This is produced for each series of examinations and is freely available to download from our public website (www.ocr.org.uk) after the live examination series.

If OCR has unwittingly failed to correctly acknowledge or clear any third-party content in this assessment material, OCR will be happy to correct its mistake at the earliest possible opportunity.

For queries or further information please contact The OCR Copyright Team, The Triangle Building, Shaftesbury Road, Cambridge CB2 8EA.

OCR is part of the Cambridge Assessment Group; Cambridge Assessment is the brand name of University of Cambridge Local Examinations Syndicate (UCLES), which is itself a department of the University of Cambridge