Pearson Edexcel

Additional Assessment Materials

Summer 2021

Pearson Edexcel GCE in Chemistry 9CH0

Resource Set 1 – Topic Group 4

Topics included:

Topic 6: Organic Chemistry I

Topic 7: Modern Analytical Techniques I

Topic 17: Organic Chemistry II

Topic 18A: Arenes – benzene,

Topic 18B: Amines, amides, amino acids and proteins

(Public release version)

Pearson: helping people progress, everywhere

Pearson aspires to be the world's leading learning company. Our aim is to help everyone progress in their lives through education. We believe in every kind of learning, for all kinds of people, wherever they are in the world. We've been involved in education for over 150 years, and by working across 70 countries, in 100 languages, we have built an international reputation for our commitment to high standards and raising achievement through innovation in education. Find out more about how we can help you and your students at: www.pearson.com/uk

Additional Assessment Materials, Summer 2021

All the material in this publication is copyright

© Pearson Education Ltd 2021

General guidance to Additional Assessment Materials for use in 2021

Context

- Additional Assessment Materials are being produced for GCSE, AS and A levels (with the exception of Art and Design).
- The Additional Assessment Materials presented in this booklet are an **optional** part of the range of evidence teachers may use when deciding on a candidate's grade.
- 2021 Additional Assessment Materials have been drawn from previous examination materials, namely past papers.
- Additional Assessment Materials have come from past papers both published (those materials available publicly) and unpublished (those currently under padlock to our centres) presented in a different format to allow teachers to adapt them for use with candidate.

Purpose

- The purpose of this resource to provide qualification-specific sets/groups of questions covering the knowledge, skills and understanding relevant to this Pearson qualification.
- This document should be used in conjunction with the mapping guidance which will map content and/or skills covered within each set of questions.
- These materials are only intended to support the summer 2021 series.

1 This is a question about alkanes.

(a) What is the reaction mechanism when ethane and chlorine react in UV light?

(1)

☒ **A** electrophilic addition

☒ **B** electrophilic substitution

☒ **C** free radical addition

☒ **D** free radical substitution

(b) What is the name of this alkane?

(1)

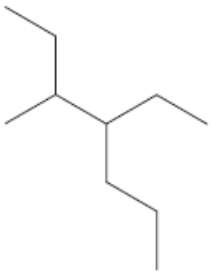

☒ **A** 2-ethyl-3-propylpentane

☒ **B** 4-ethyl-3-methylheptane

☒ **C** 3-methyl-4-propylhexane

☒ **D** 4-methyl-3-propylhexane

(c) Alkanes are obtained by processing crude oil.

(i) Explain why different alkanes in crude oil can be separated by fractional distillation.

(2)

.....

.....

.....

.....

(ii) Complete the equation for the cracking of octane to produce ethene and only one other organic compound. State symbols are not required.

(1)

C_8H_{18} → ..... + ...

(iii) Write the equation for the reforming of hexane into cyclohexane, using **displayed** formulae for the organic compounds. State symbols are not required.

(1)

(Total for Question 1 = 6 marks)

2 This question is about alkenes.

(a) Which of these has the molecular formula C_6H_{10}?

(1)

☒ **A**

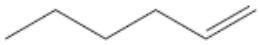

☒ **B**

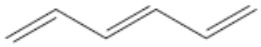

☒ **C**

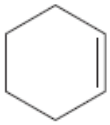

☒ **D**

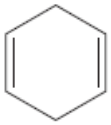

(b)

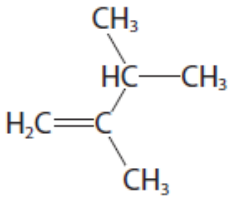

What is the systematic name of this alkene?

(1)

☒ **A** 2-methylpent-1-ene

☒ **B** 3-methylpent-1-ene

☒ **C** 2,3-dimethylbut-1-ene

☒ **D** 2,3-dimethylbut-3-ene

(c)

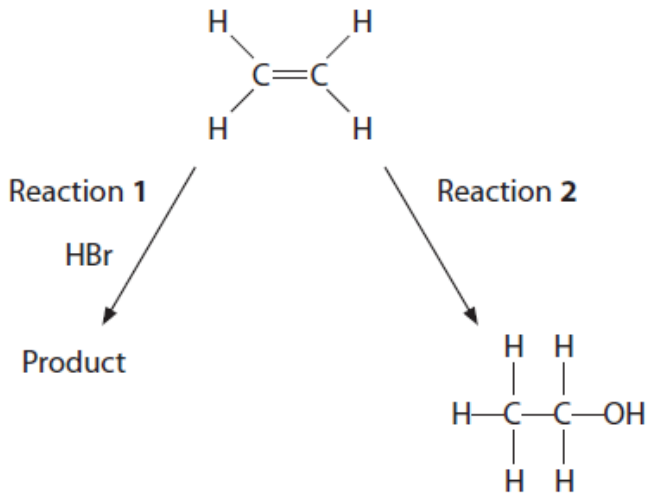

Two reactions of ethene are shown.

Complete the table.

(3)

Reaction	Reagent and condition	Product
1	HBr at room temperature	
2		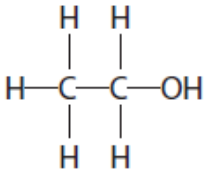

(d)

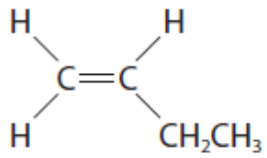

But-1-ene has the structure

(i) Draw the structure of the polymer formed when but-1-ene polymerises. Include **two** repeat units.

(1)

(ii) Calculate the number of molecules in 70.0 g of but-1-ene.
[Avogadro constant = 6.02×10^{23} mol^{-1}]

(2)

(Total for Question 2 = 8 marks)

4 This question is about the identification of some organic compounds.

(a) The skeletal formulae of four organic compounds are shown.

Compound **P** 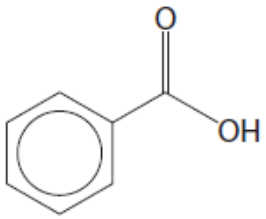	Compound **Q** 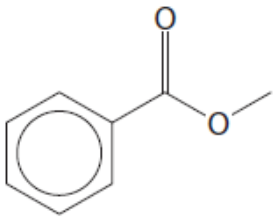
Compound **R** 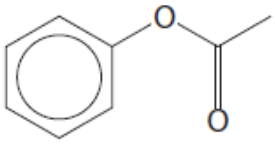	Compound **S** 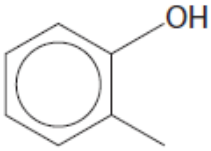

(i) Which of these compounds can be hydrolysed to form methanol as one of the products?

(1)

☒ **A** Compound **P**

☒ **B** Compound **Q**

☒ **C** Compound **R**

☒ **D** Compound **S**

(ii) Which of these compounds produces carbon dioxide when it reacts with aqueous sodium hydrogencarbonate?

(1)

☒ **A** Compound **P**

☒ **B** Compound **Q**

☒ **C** Compound **R**

☒ **D** Compound **S**

(b) Compound **T**, $C_4H_{10}O$, is oxidised by acidified potassium dichromate(VI) to form compound **U**, C_4H_8O.

U gives an orange precipitate with 2,4-dinitrophenylhydrazine (Brady's reagent) but does **not** give a red precipitate when heated with Fehling's solution.

T reacts with ethanoyl chloride to form compound **V**, $C_6H_{12}O_2$.

Deduce the structures of compounds **T**, **U** and **V**. Justify your answers.

(6)

.....

.....

.....

.....

.....

.....

.....

.....

.....

(Total for Question 4 = 8 marks)

8

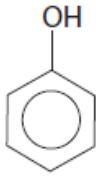

Phenol is a feedstock in the production of many organic molecules.

(a) Phenol reacts with bromine water.

(i) Complete the equation for the reaction of phenol with excess bromine water, using the **skeletal** formula of the organic product.

(2)

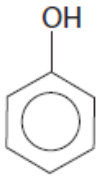

+ .....Br_2 →

(ii) Compare and contrast the bromination of phenol with the bromination of benzene.

(3)

.....

.....

.....

.....

.....

.....

.....

.....

.....

(b)

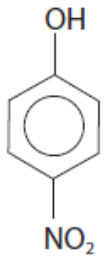

Phenol can be nitrated to produce 4-nitrophenol.

(i) The mechanisms of the nitration of phenol and of benzene are similar. Complete the diagram, using curly arrows, to show a possible mechanism for the reaction between the electrophile, NO_2^+, and phenol to produce 4-nitrophenol.

(3)

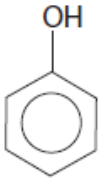

NO_2^+

(ii) What is the mass, in grams, of 4-nitrophenol produced from 0.94 g of phenol if the yield of this isomer is 15%?

(1)

☒ **A** 0.14

☒ **B** 0.21

☒ **C** 0.68

☒ **D** 1.39

(iii) Draw **two** structural isomers of 4-nitrophenol which have a benzene ring.

(1)

(Total for Question 8 = 10 marks)

6 This is a question about polymerisation.

(a)

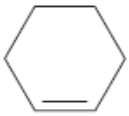

But-1-ene and cyclohexene both form addition polymers.

Draw a section of each polymer, showing **two** repeat units.

(2)

$CH_2{=}CHCH_2CH_3$ →

→

(b) Deduce the two monomers needed to produce the polyamide shown.

(2)

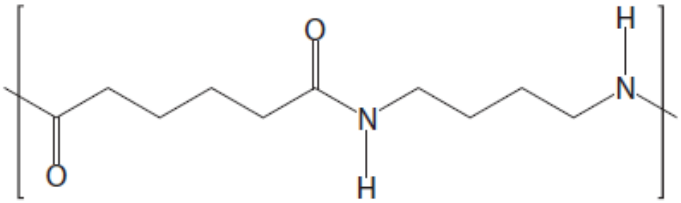

and

(c) Deduce the single monomer that could be used to produce the polyamide shown.

(1)

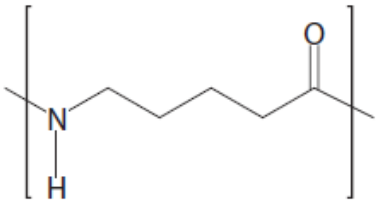

(d) PLA is a biodegradable polyester which is made from 2-hydroxypropanoic acid, $CH_3CH(OH)COOH$.

(i) Draw the two enantiomers of 2-hydroxypropanoic acid.

(2)

(ii) State how separate samples of these two enantiomers could be distinguished in a laboratory.

(1)

.....

.....

(Total for Question 6 = 8 marks)

Total for Test = 40 marks