OCR
Oxford Cambridge and RSA

GCSE Biology B (Twenty First Century Science)

J257/04 Depth in Biology (Higher Tier)

Question Set 1

1 Nina is learning about substances absorbed by plants. She finds out that plants absorb nitrate ions from the soil.

(a) Explain why nitrate ions are essential for plant growth and survival.

Only source of Nitrogen for plants which they need to make amino acids and proteins.

(b)

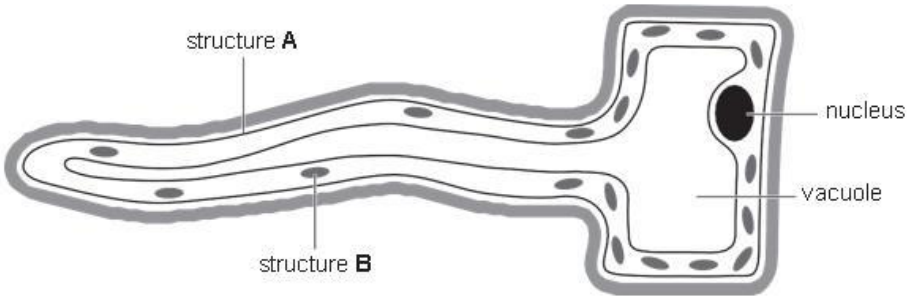

Nitrate ions are absorbed into a plant root through root hair

cells. Nina finds this diagram of a root hair cell.

(i) State the names of structures **A** and **B**. **[2]**

A = membrane B = Mitochondrion

(ii) Explain the roles of **A** and **B** in transporting nitrate ions into the root hair cell. **[2]**

A transports nitrate ions into cells using active transport.
B provides energy from respiration for active transport.

(iii) The shape of the root hair cell is an adaptation.

Explain how this adaptation helps the root hair cell to absorb nitrate ions more effectively. **[2]**

Increased surface area to volume ratio so there is more uptake of nitrate ions.

(c) The root hair cells also absorb water from the soil.

Complete the sentences below to describe how water is transported through a plant.

Choose the correct words from the list. **[2]**

Each word may be used once, more than once or not at all.

Diffusion flowers meristem osmosis phloem stomataxylem

Water is transported from the soil into the root cells by .....osmosis.....

Water is pulled from roots to leaves through the .....xylem.....tissue in the plant stem. Water molecules are lost from the leaves into the

atmosphere because of

.....diffusion..... through open .....stomata..... **[4]**

(d)

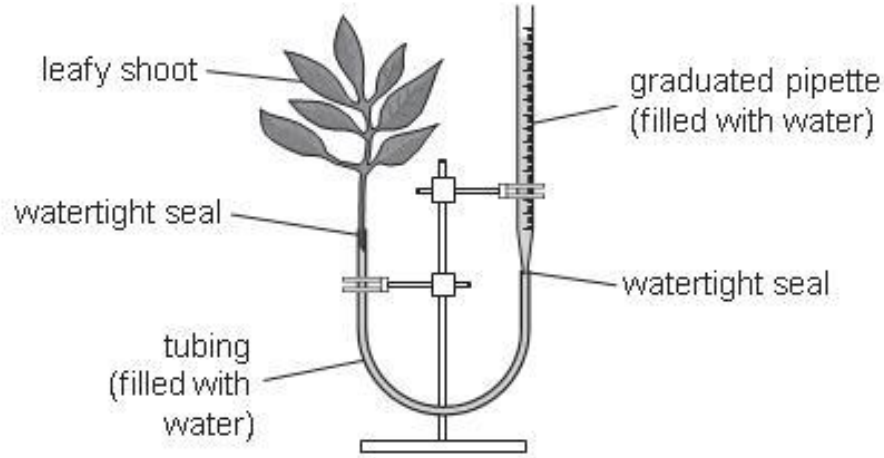

Nina wants to investigate how changing the light intensity affects the rate of water uptake by a leafy shoot.

She sets up a leafy shoot in a simple potometer as shown in the diagram.

Nina has access to other apparatus including:

Fan **glass tank filled with water** **lamp** **metre ruler**

small heater **stopwatch** **thermometer**

She does **not** have to use all the apparatus.

Describe the experimental procedure Nina should follow and how she should process her results. **[6]**

She should use the lamp to vary the light intensity by placing it at different distances from the leafy shoot. She should use a meter ruler to measure the distance of lamp from leafy shoot. She needs to use at least four different distances. At each distance use the stopwatch to record 30 minutes of time. Repeat the experiment several times at each distance. Control air movement by closing windows and control temperature by shining lamp through tank of water. Draw a table for the results with set distances on the side and volume of water taken in by plant on top side. As she will do multiple repeats make such a table that she can record volume taken up for all the repeats at each distance. Then work out mean volume of water drawn up by plant at each distance and record in table. Finally plot a graph with distances on x-axis and mean volume of water drawn up on y-axis and draw line of best fit.

Total Marks for Question Set 1: 18

OCR
Oxford Cambridge and RSA

Copyright Information

OCR is committed to seeking permission to reproduce all third-party content that it uses in its assessment materials. OCR has attempted to identify and contact all copyright holders whose work is used in this paper. To avoid the issue of disclosure of answer-related information to candidates, all copyright acknowledgements are reproduced in the OCR Copyright Acknowledgements Booklet. This is produced for each series of examinations and is freely available to download from our public website (www.ocr.org.uk) after the live examination series.

If OCR has unwittingly failed to correctly acknowledge or clear any third-party content in this assessment material, OCR will be happy to correct its mistake at the earliest possible opportunity.

For queries or further information please contact The OCR Copyright Team, The Triangle Building, Shaftesbury Road, Cambridge CB2 8EA.

OCR is part of the Cambridge Assessment Group; Cambridge Assessment is the brand name of University of Cambridge Local Examinations Syndicate (UCLES), which is itself a department of the University of Cambridge