OCR
Oxford Cambridge and RSA

GCSE Biology B (Twenty First Century Science)

J257/03 Breadth in Biology (Higher)

Question Set 20

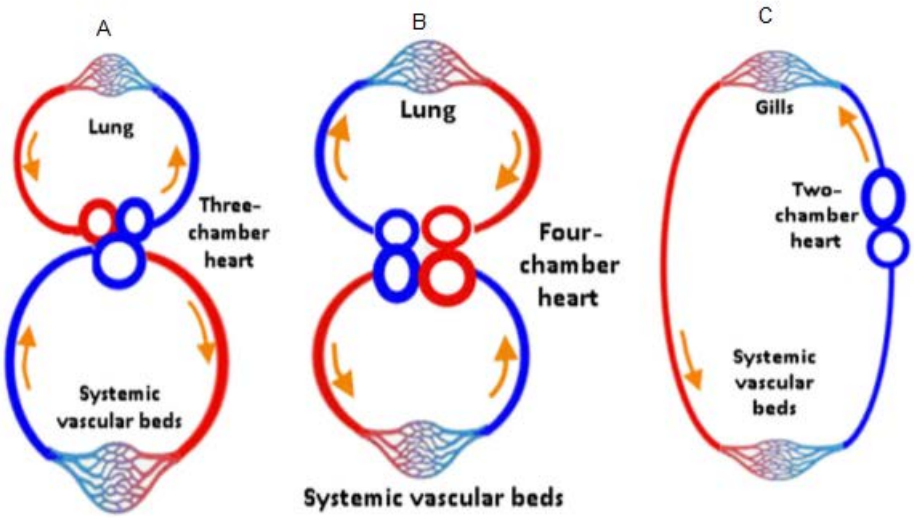

Fig. 1.1

1 **Fig. 1.1** shows three different circulatory systems.

Tick (✓) **one** box.

A ☐

B ☑

C ☐

Give a reason for your answer.

Double circulatory system. Heart consists of four chambers. **[2]**

(b) The human heart has many features that means it is adapted to its function.

For each statement decide which structure's function is described.

Tick (✓) **one** box in each row.

	Structure		
Function	**Heart valve**	**Cardiac muscle**	**Heart chambers**
Contracts to force blood from atria to ventricles		✓	
Contracts to force blood out of the ventricles through vessels		✓	
Prevents backflow of blood during contractions	✓		
Blood temporarily stored in these small spaces to allow blood to be pumped at a high pressure			✓

[4]

(c) Some babies are born with a heart defect known as a 'hole in the heart'. This is where there is a hole between two of the heart's chambers.

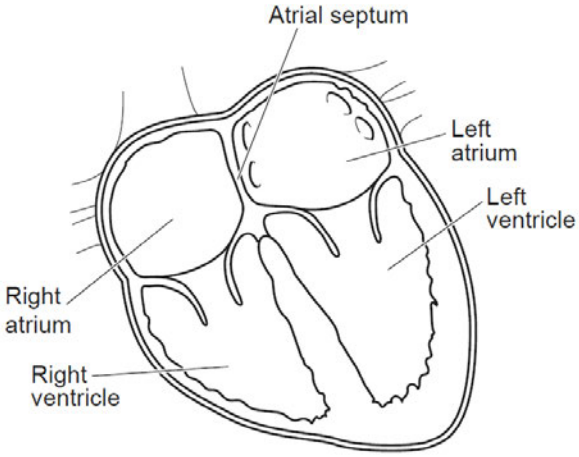

Fig. 1.2 shows a normal heart. **Fig. 1.3** shows a heart of a baby with a 'hole in the heart'.

Fig. 1.2

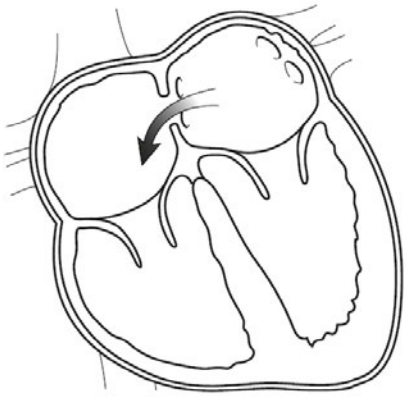

Fig. 1.3

Suggest how the defect in **Fig. 1.3** could affect the baby.

[1]

Oxygenated blood from the left side of the heart flows into the right atrium where it mixes with deoxygenated blood. A lower volume of oxygenated blood is pumped out of the aorta and travels to body tissues so aerobic respiration will be reduced. This may lead to shortness of breath, fatigue, underdevelopment etc.

(d)

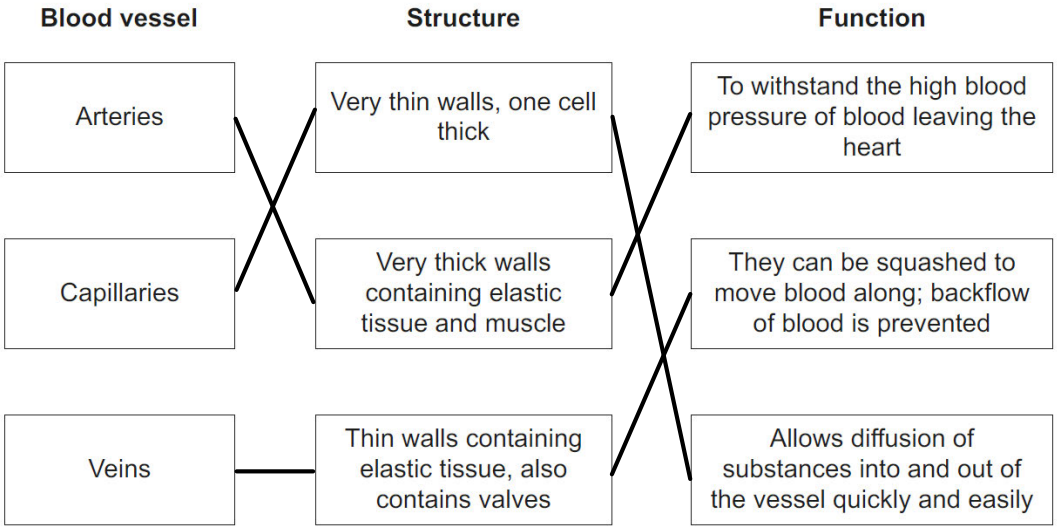

The human circulatory system has three types of blood vessel.

Draw lines to connect the **blood vessel** to the correct description of its **structure** and the explanation of how its structure allows it to carry out its **function**.

[3]

Total Marks for Question Set 20: 10

OCR
Oxford Cambridge and RSA

Copyright Information

OCR is committed to seeking permission to reproduce all third-party content that it uses in its assessment materials. OCR has attempted to identify and contact all copyright holders whose work is used in this paper. To avoid the issue of disclosure of answer-related information to candidates, all copyright acknowledgements are reproduced in the OCR Copyright Acknowledgements Booklet. This is produced for each series of examinations and is freely available to download from our public website (www ocr org.uk) after the live examination series.

If OCR has unwittingly failed to correctly acknowledge or clear any third-party content in this assessment material, OCR will be happy to correct its mistake at the earliest possible opportunity.

For queries or further information please contact The OCR Copyright Team, The Triangle Building, Shaftesbury Road, Cambridge CB2 8EA.

OCR is part of the Cambridge Assessment Group; Cambridge Assessment is the brand name of University of Cambridge Local Examinations Syndicate (UCLES), which is itself a department of the University of Cambridge