OCR
Oxford Cambridge and RSA

GCSE Biology A (Gateway)

J247/02 B4-B6 and B7 Foundation (Foundation Tier)

Question Set 1

Multiple Choice Questions

B4: Community Level Systems

1. Which statement is an example of sustainability?

A Harvesting selected trees from a forest and replanting.

B Replacing forests with food crops.

C Taking fish from the sea faster than they can reproduce.

D Using crude oil to make plastics.

Your answer ☐

[1]

2.

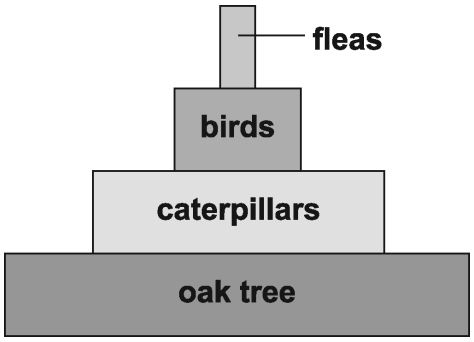

Look at the pyramid of biomass.

What can you tell from this pyramid of biomass?

A All four trophic levels contain consumers.

B Fleas are producers.

C The trophic level with oak trees has the lowest biomass.

D There are fewer birds than caterpillars.

Your answer ☐

[1]

3. A sperm cell of a mouse has 20 chromosomes.

Which row in the table shows the correct number of chromosomes in each cell?

	Number of chromosomes in	
	a mouse egg cell	**a mouse eye cell**
A	20	20
B	20	40
C	40	20
D	40	40

Your answer ☐

[1]

4. Which process in the carbon cycle takes in carbon dioxide from the air?

A Combustion

B Decomposition

C Photosynthesis

D Respiration

Your answer ☐

[1]

5.

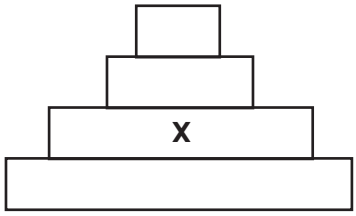

The diagram shows a pyramid of biomass.

Which trophic level is X?

A Primary consumers

B Producers

C Secondary consumers

D Tertiary consumers

Your answer ☐ **[1]**

6. Which of these is an **abiotic** factor that can affect organisms?

A Food availability

B Light intensity

C Pathogens

D Predators

Your answer ☐ **[1]**

7.

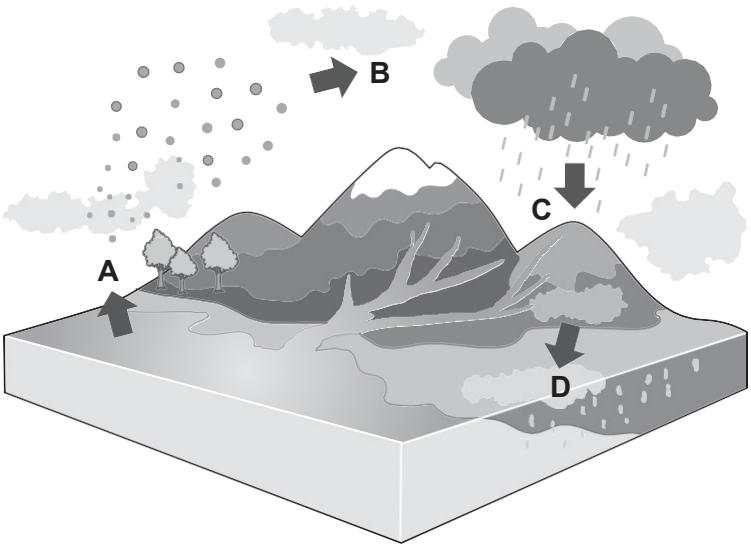

The diagram shows the water cycle.

Which label, **A**, **B**, **C** or **D**, represents evaporation?

Your answer ☐ **[1]**

8. Which relationship describes an organism living on an animal and harming it?

A Decomposition

B Mutualism

C C Parasitism

D D Predation **[1]**

Your answer ☐

9. Most food chains only have a maximum of five trophic levels.

Explain why.

A Organisms always get larger at higher trophic levels.

B Energy is lost at each trophic level.

C It is more energy efficient to eat meat than plant material.

D The number of organisms feeding always increases at higher trophic levels.

Your answer ☐ **[1]**

Total Marks for Question Set 2: 9

OCR
Oxford Cambridge and RSA

Copyright Information

OCR is committed to seeking permission to reproduce all third-party content that it uses in its assessment materials. OCR has attempted to identify and contact all copyright holders whose work is used in this paper. To avoid the issue of disclosure of answer-related information to candidates, all copyright acknowledgements are reproduced in the OCR Copyright Acknowledgements Booklet. This is produced for each series of examinations and is freely available to download from our public website (www.ocr.org.uk) after the live examination series.

If OCR has unwittingly failed to correctly acknowledge or clear any third-party content in this assessment material, OCR will be happy to correct its mistake at the earliest possible opportunity.

For queries or further information please contact The OCR Copyright Team, The Triangle Building, Shaftesbury Road, Cambridge CB2 8EA.

OCR is part of the Cambridge Assessment Group; Cambridge Assessment is the brand name of University of Cambridge Local Examinations Syndicate (UCLES), which is itself a department of the University of Cambridge